WAVES

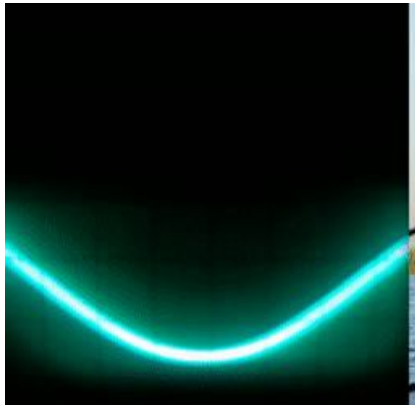

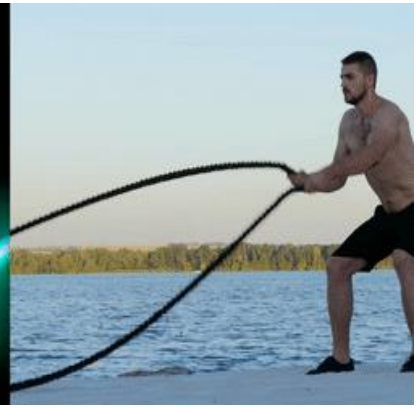

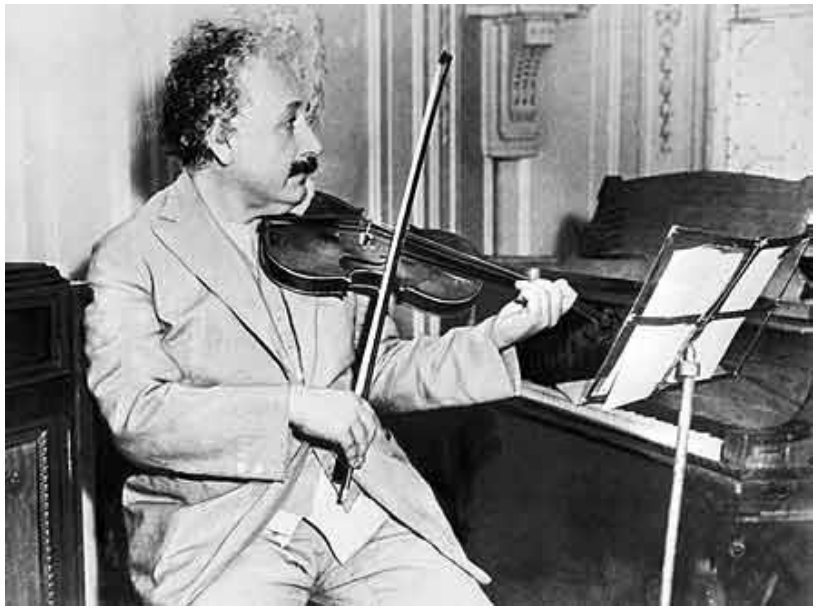

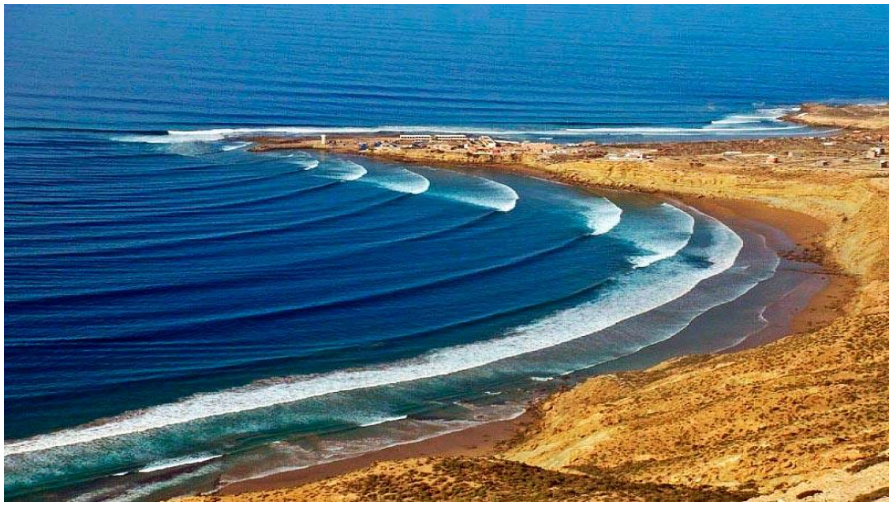

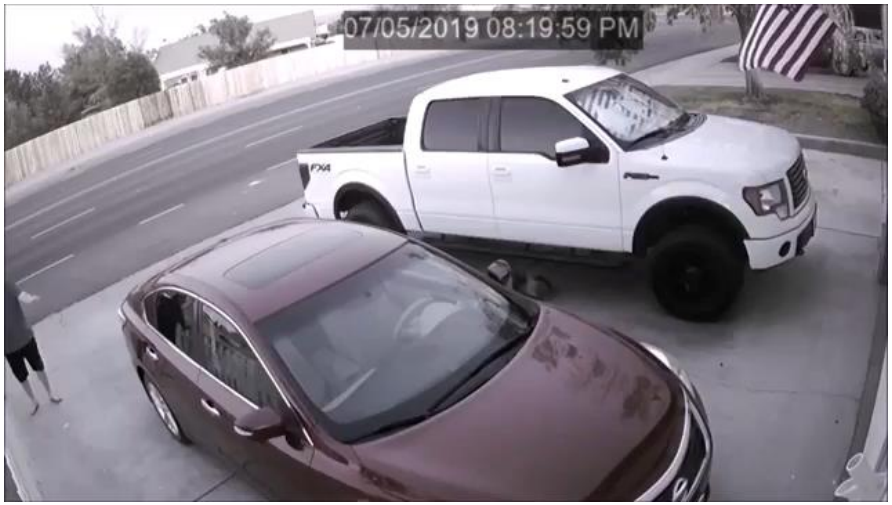

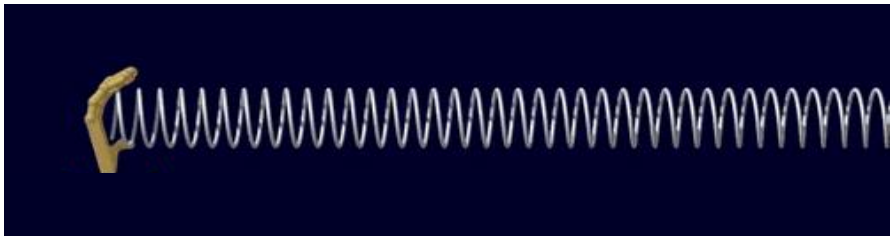

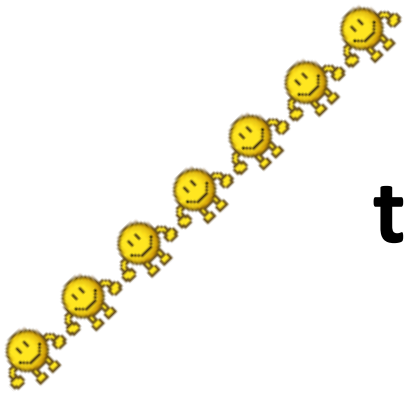

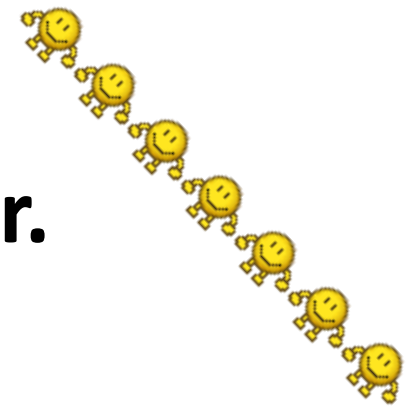

A **wave** is a kind of **oscillation** (disturbance, vibration) that **transports energy** from place to place through space and matter.

WAVES

MECHANICAL:

- oscillations of *matter*
- require a medium

ELECTROMAGNETIC:

- oscillations of *electric and magnetic field*
- require no medium

How to describe a wave?

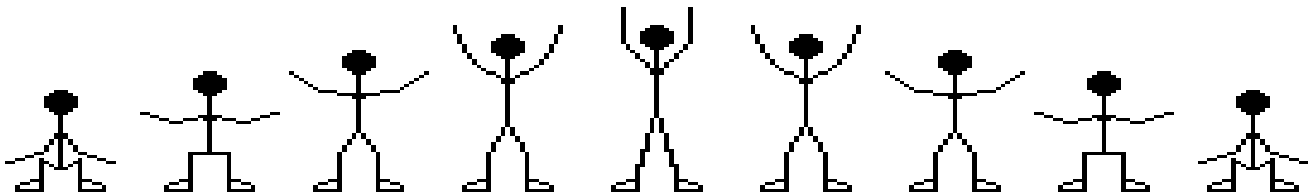

1.

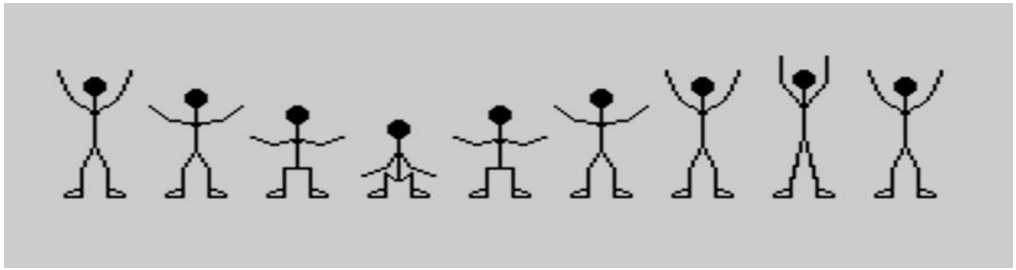

Take a "snapshot" – look at <u>wave shape through space</u> at a particular moment in time.

2.

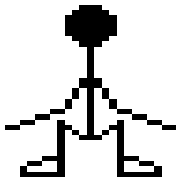

Watch a particular <u>point over time</u>.

How to describe a wave in space?

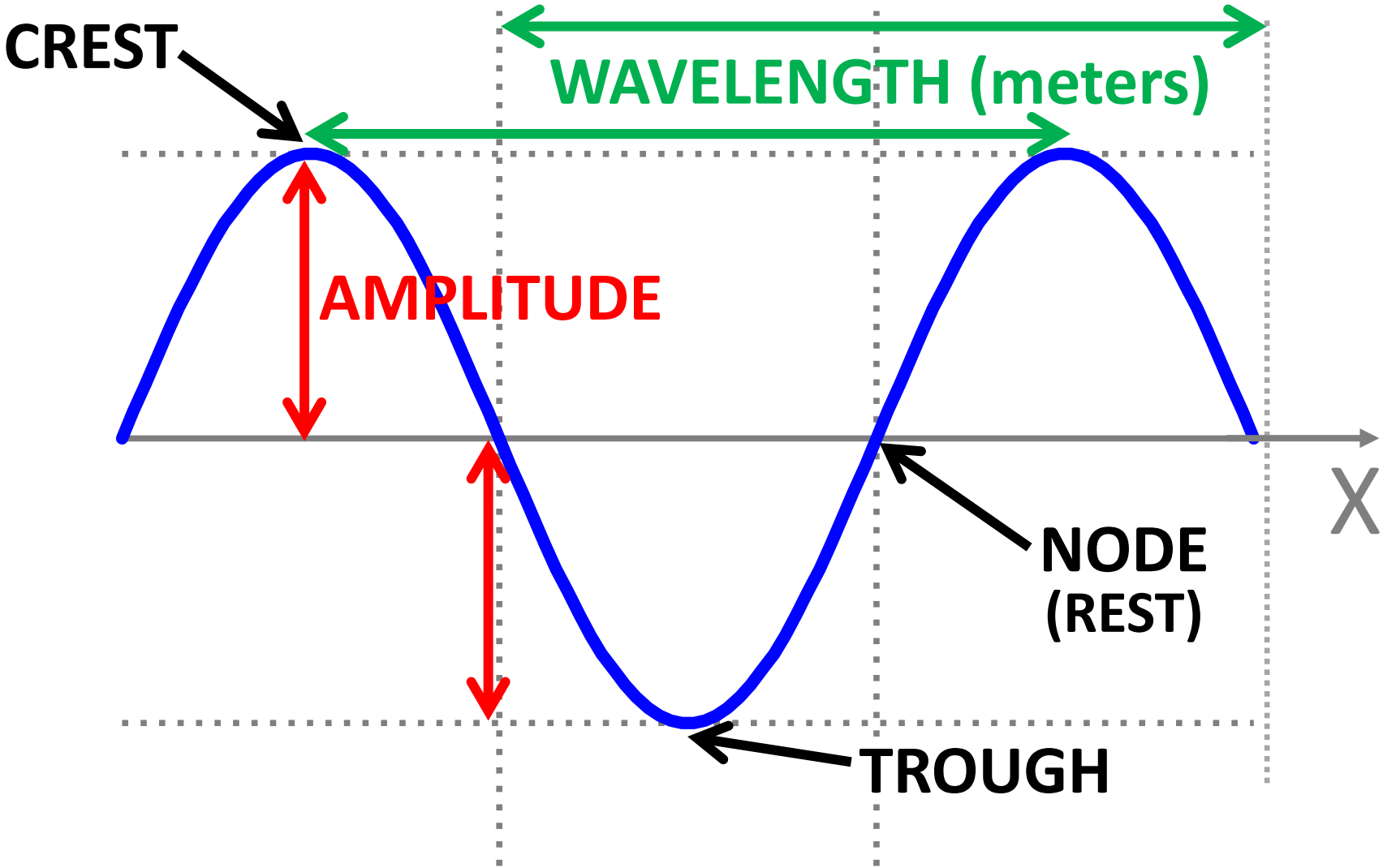

Notations and Units

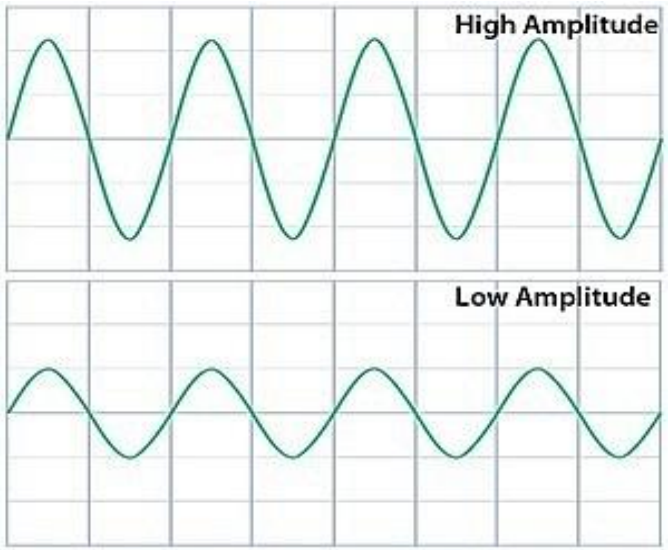

AMPLITUDE (A): maximum amount of vibration measured from the rest position.

- **Unit of measurement: depends on the physical quantity that is oscillating**
- **Examples: distance (meters), pressure (pascals), electric field strength (volts/meter)**

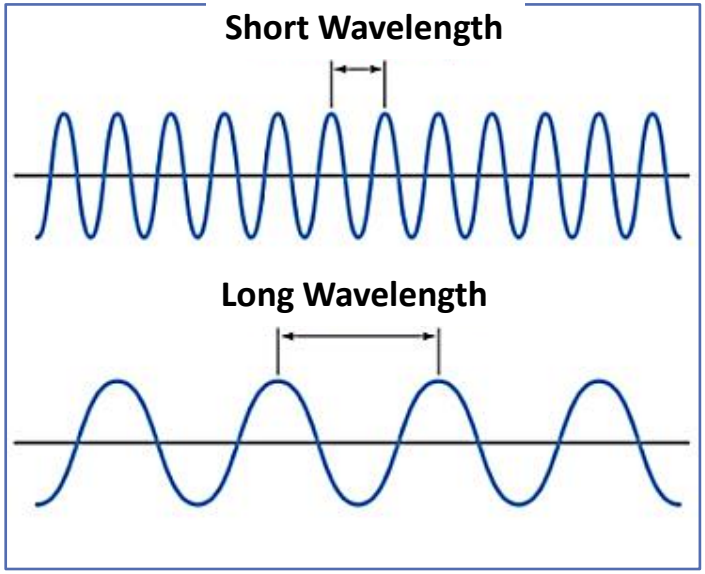

WAVELENGTH (λ): the distance over which the wave's shape repeats itself.

- **Unit of measurement: meters**
- **Examples: the sounds of thunder are waves with wavelengths from few tenths to a few meters; the wavelengths of visible light are in the range of 400 to 750 *nanometers* (billionths of a meter)**

How to describe a wave in time?

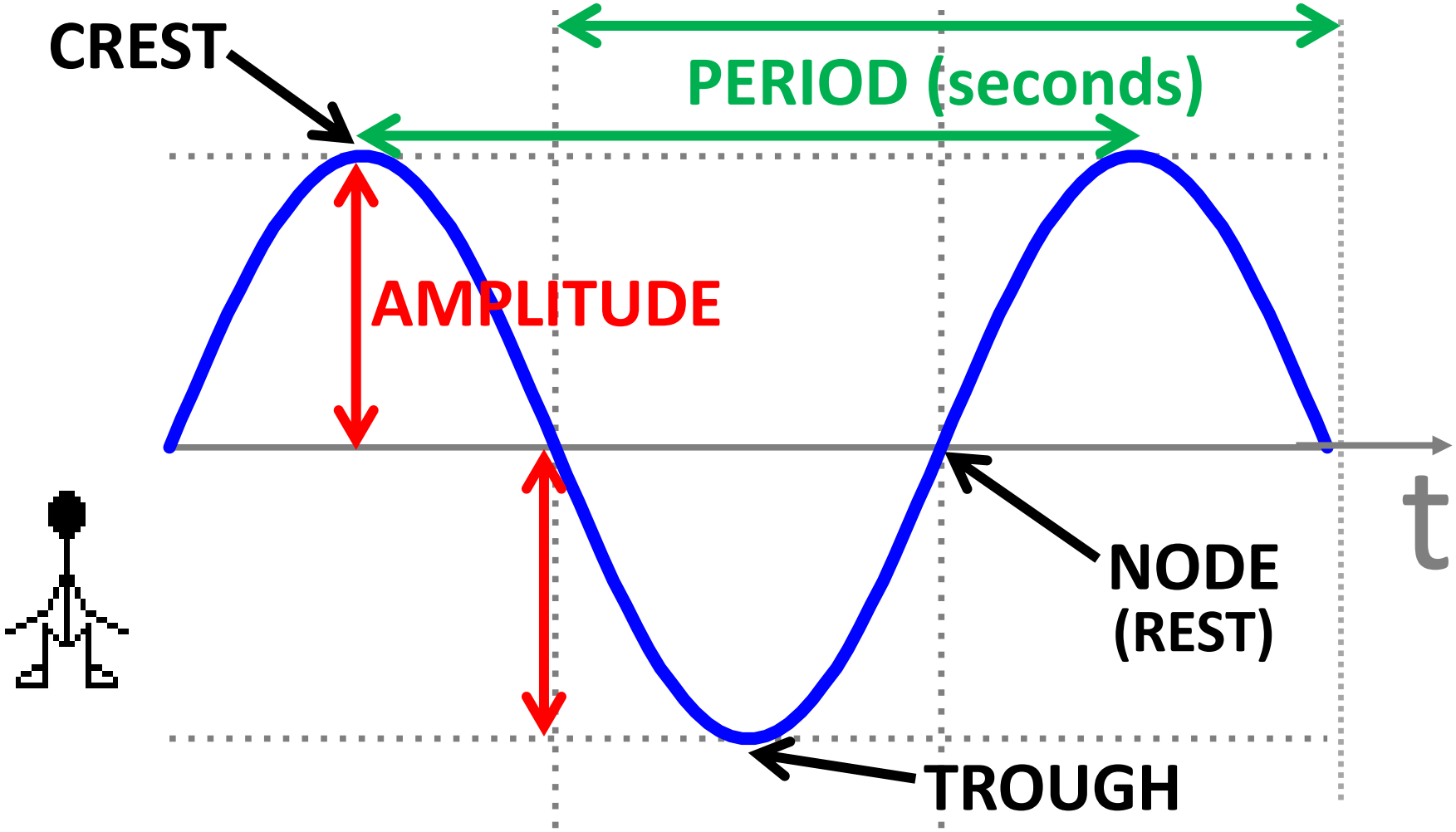

FREQUENCY: number of waves per second

Notations and Units

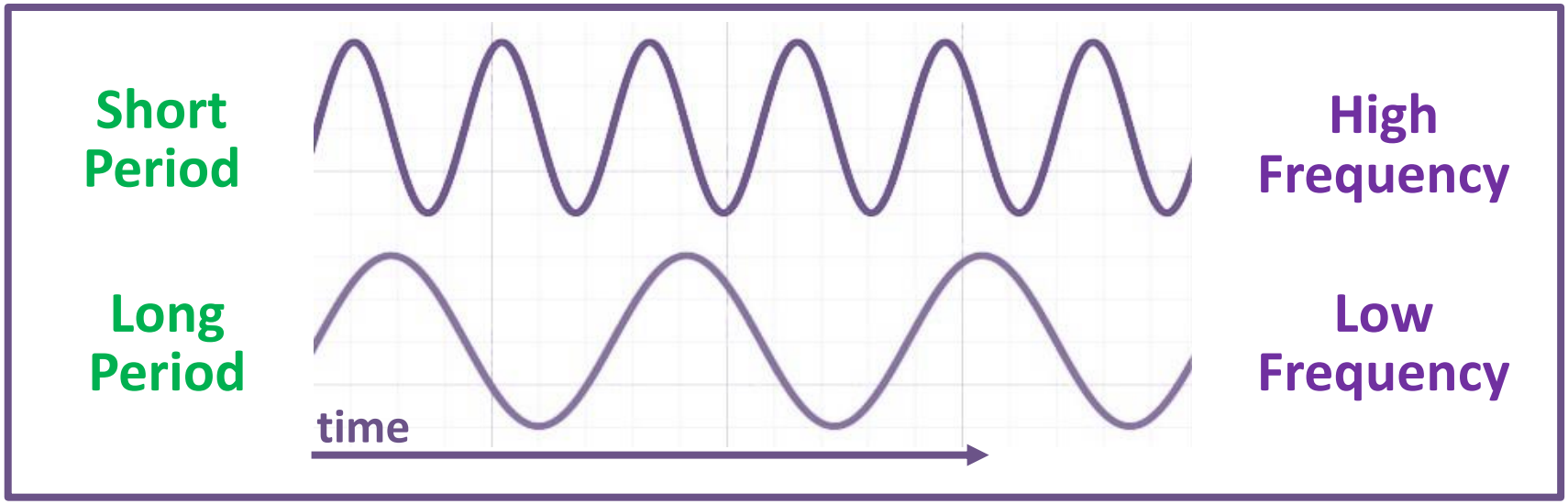

PERIOD (T): The time it takes to make one complete vibrational cycle.

- Unit of measurement: seconds

FREQUENCY (f): number of waves per second.

- Unit of measurement: hertz (Hz)

$$\text{FREQUENCY} = \frac{1}{\text{PERIOD}}$$

$$1\text{Hz} = \frac{1}{1\text{s}}$$

Exercise: match wave parameters with descriptions.

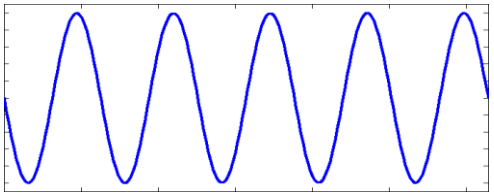

ANSWER	PARAMETER	DESCRIPTION *(in mixed order!)*
C	CREST	A. Maximum amount of vibration from the rest position; can be measured to the crest or to the trough.
G	THROUGH	B. The distance over which the wave's shape repeats itself in space.
F	NODE (REST)	C. The highest (maximum) point of a wave.
A	AMPLITUDE	D. Number of waves per second.
B	WAVELENGTH	E. The time it takes to make one complete vibrational cycle.
E	PERIOD	F. Equilibrium position of a wave.
D	FREQUENCY	G. The lowest (minimum) point of a wave.