Math Enrichment 4-5

Classwork 14

Problem 1.

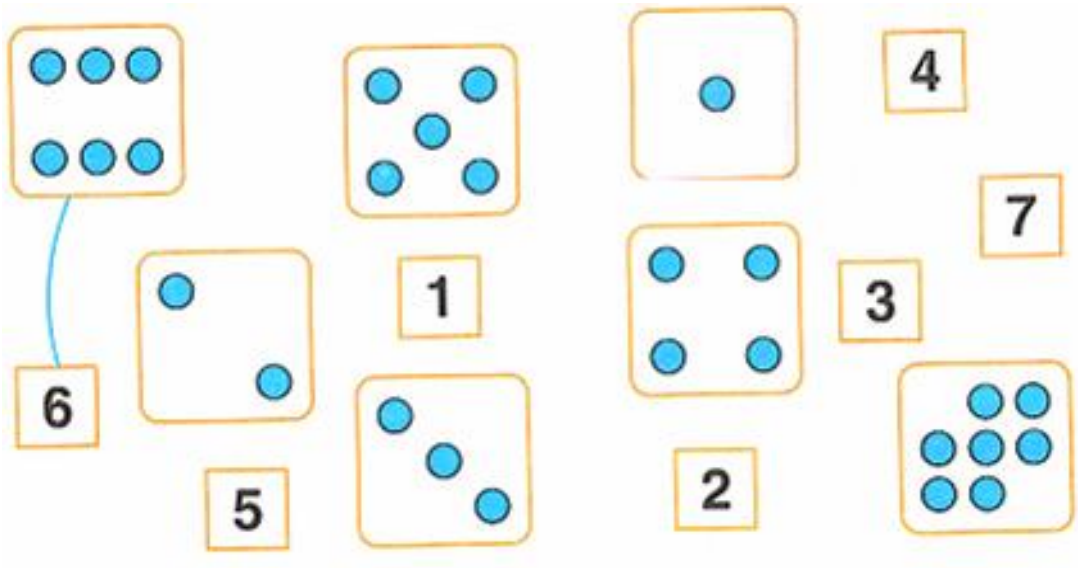

Connect each tile with the correct number.

Problem 2.

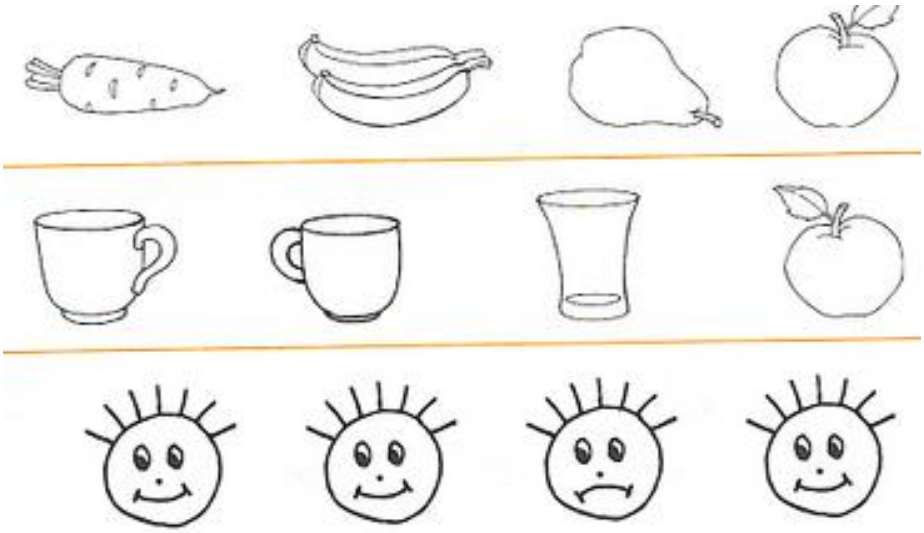

Which image does not belong in each row? Why?

Problem 3.

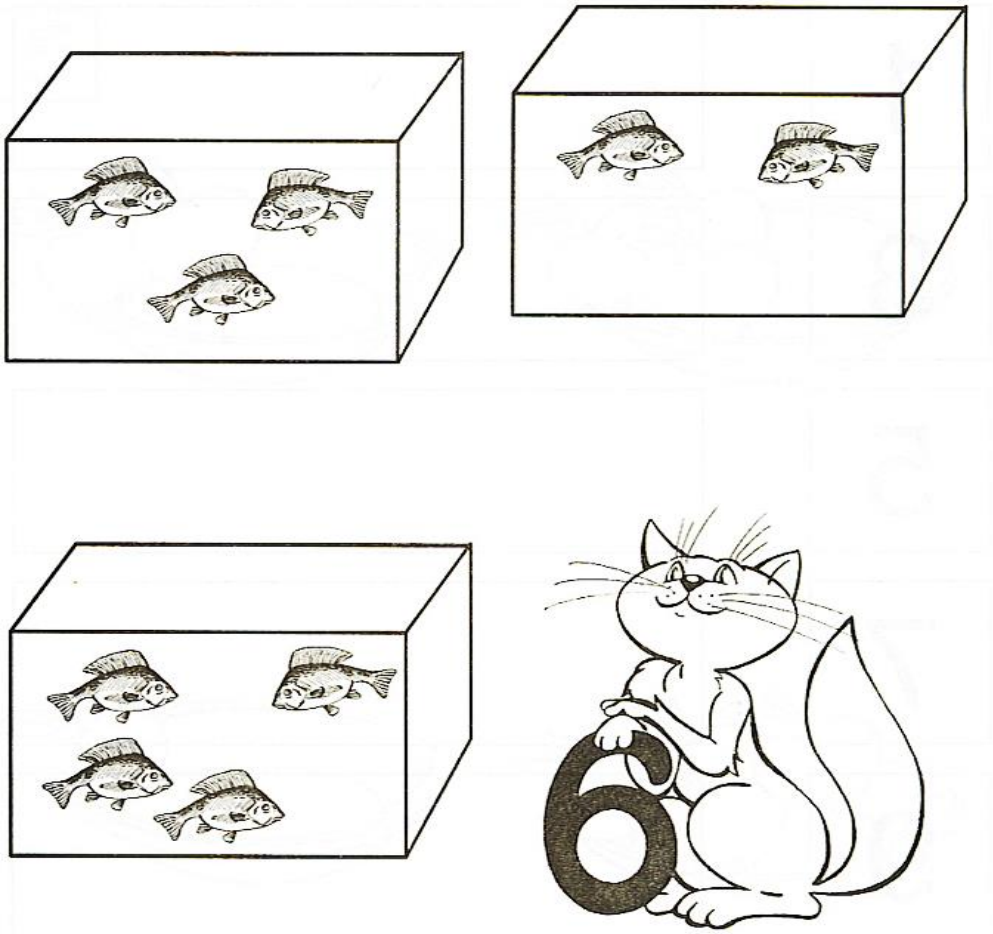

. Each tank has to have the number of fish that the cat is holding. Finish each picture.

***Challenge: review and compare number of fish in tanke before completing the assignment

Problem 4.

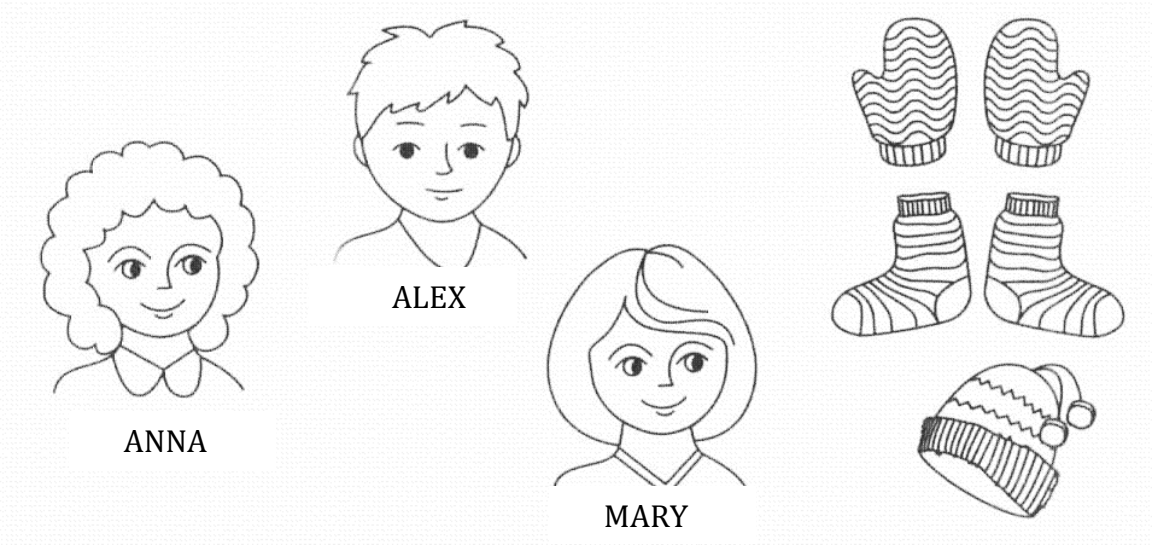

Grandma gave a pair of socks, a hat, and a pair of mittens to her three grandchildren, Anna, Mary, and Alex.
Anna did not get mittens or socks. Mary did not get socks.
What did grandma give to each child? Connect with lines.

Problem 5.

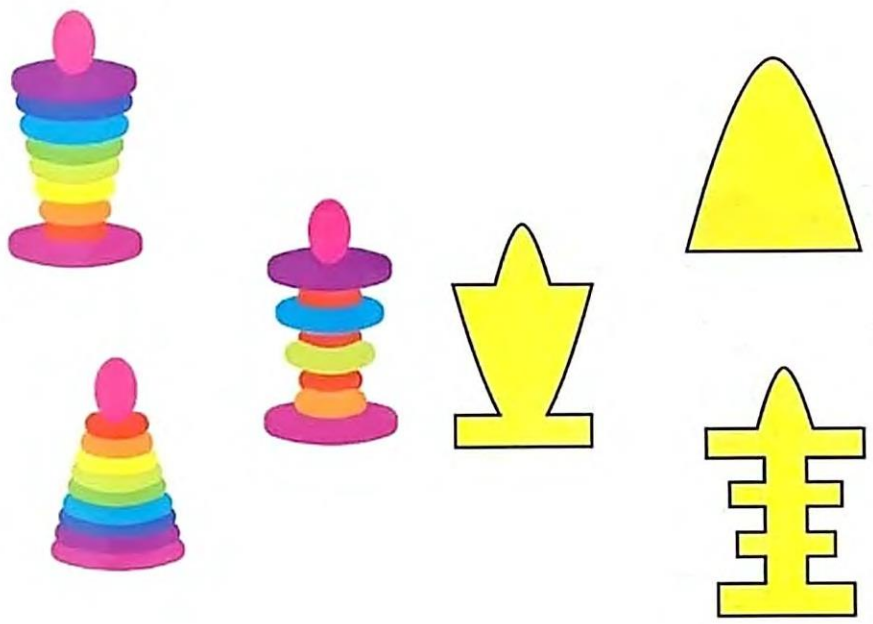

Find the shadow shape for each toy pyramid.

Problem 6.

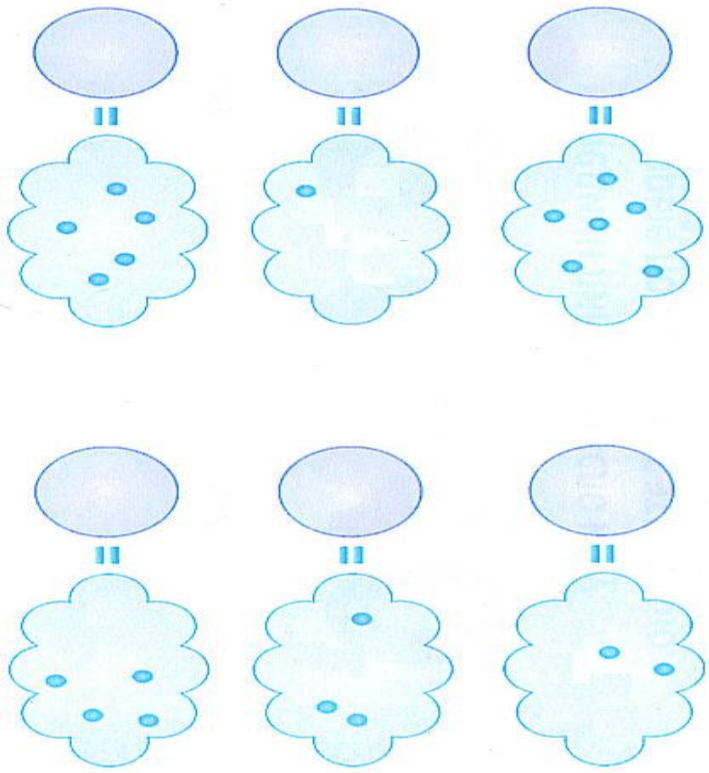

How many drops are hidden in the clouds? Write the answers in circles.

Problem 7.

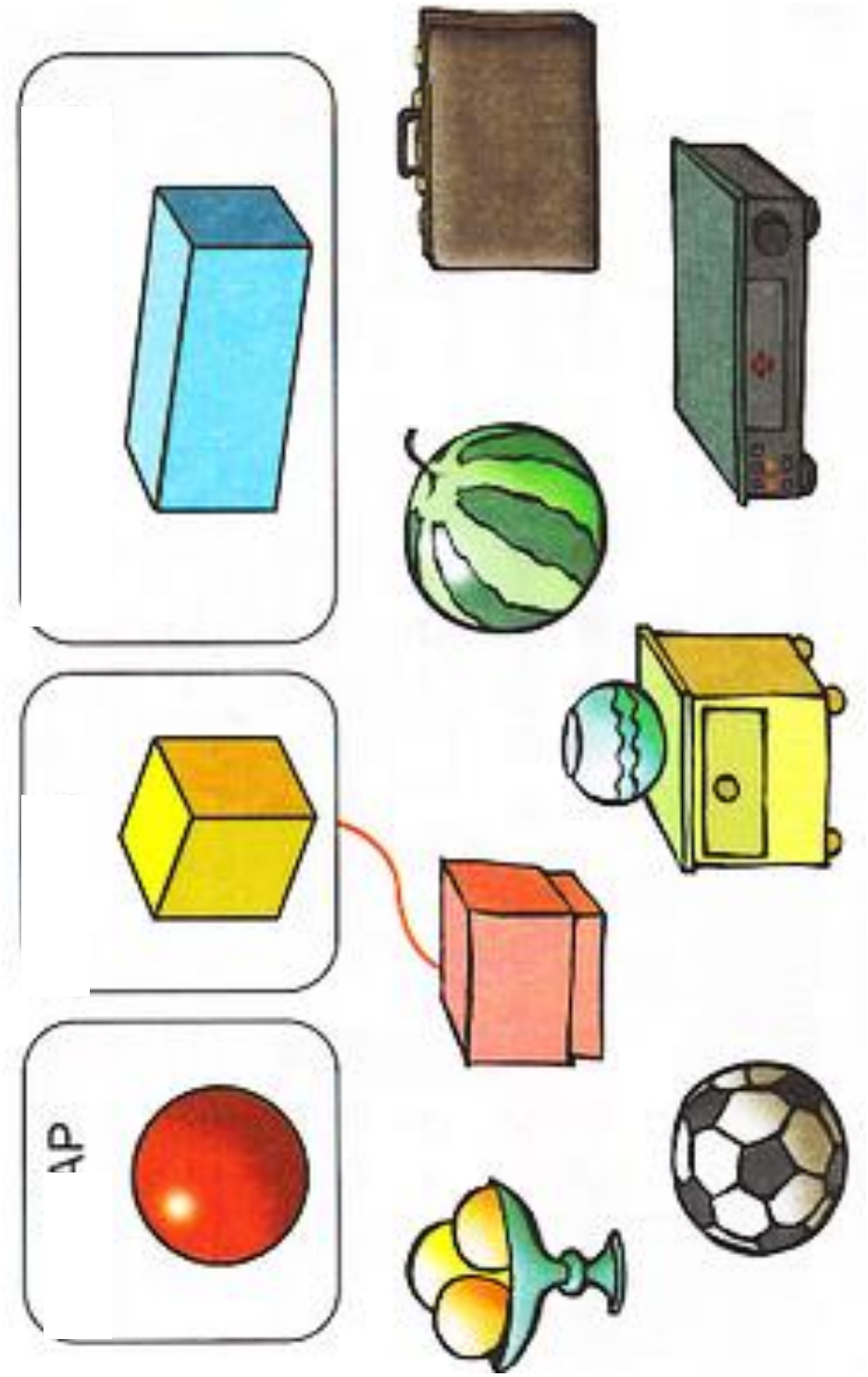

Find the objects that are the shape of a rectangular prism, a cube, and a sphere.