Math Enrichment 4-5

Classwork 12

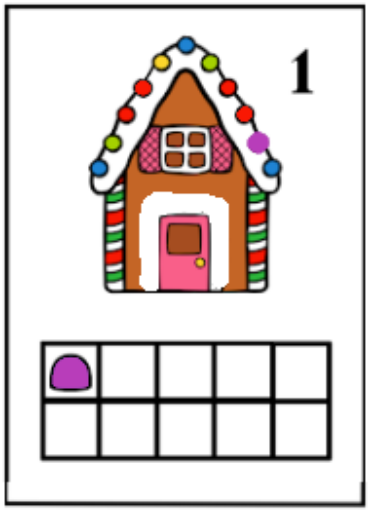

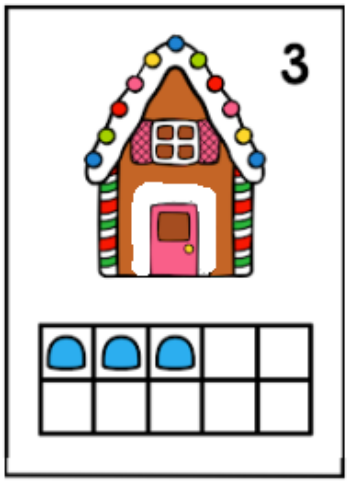

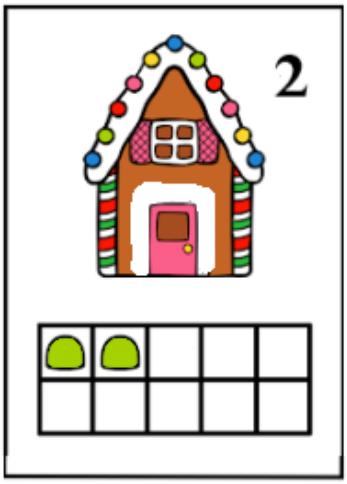

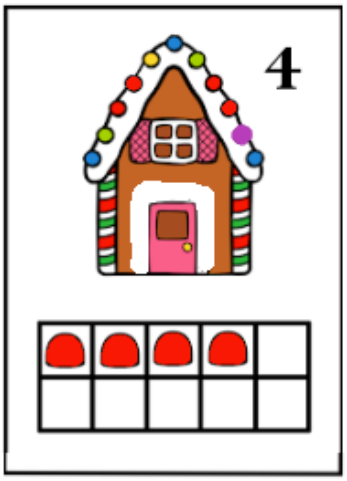

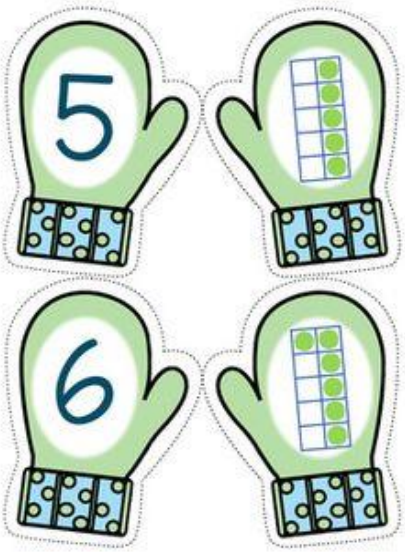

6	2	8	4
5	1	3	7
6	3	4	1
4	5	7	8
2	0	1	3

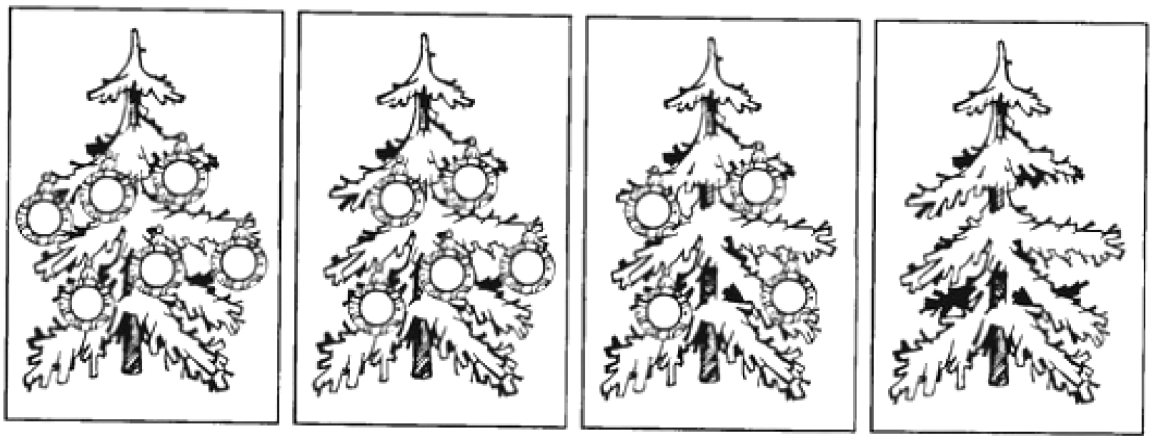

Look at the ornaments on the first 3 pine trees. Do you notice a pattern? Draw the ornaments on the last pine tree using the pattern.

Write the numbers on the ornaments so that the sum of the numbers on the same row of ornaments would equal the number in the star on top.

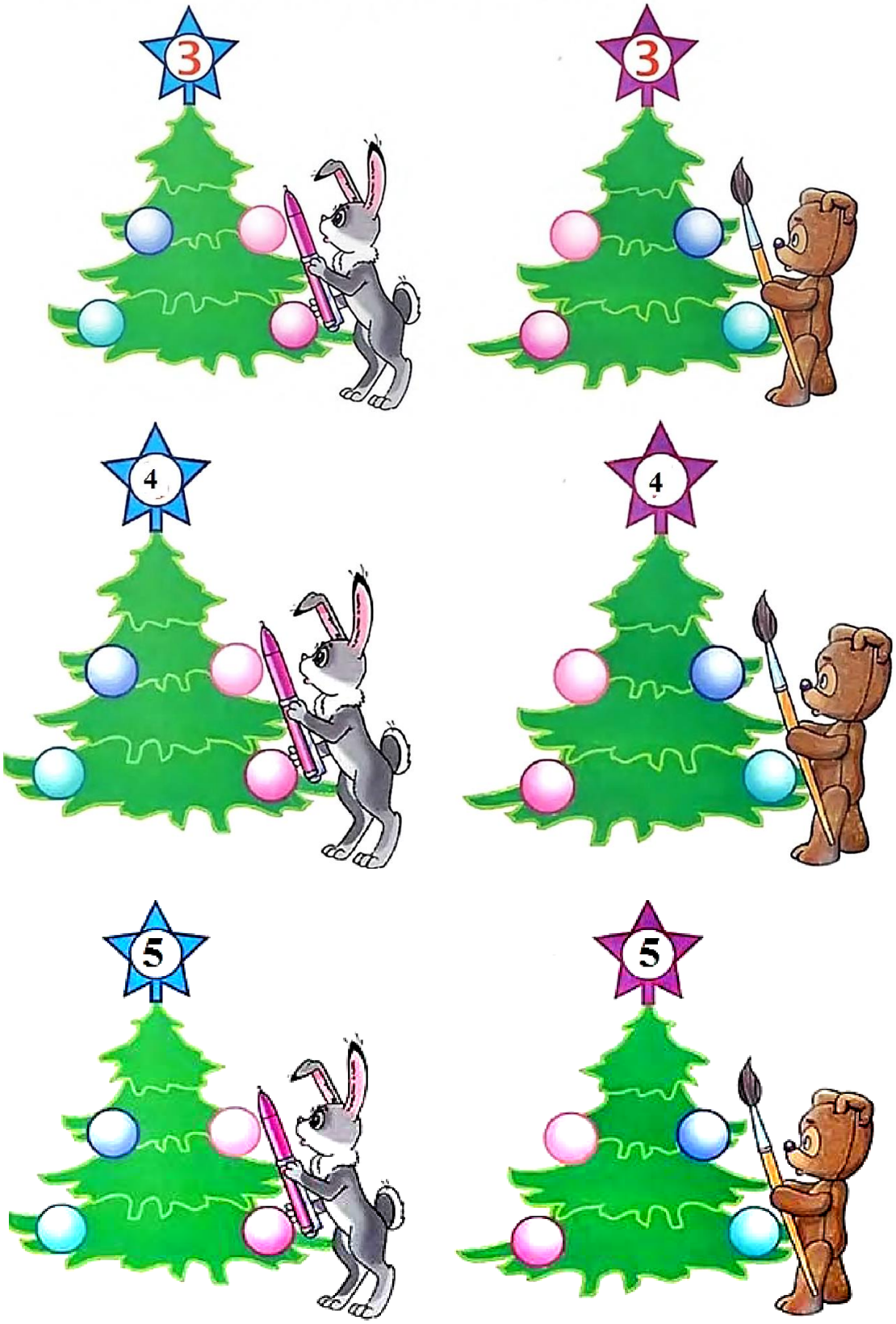

Find the paired objects and circle them.

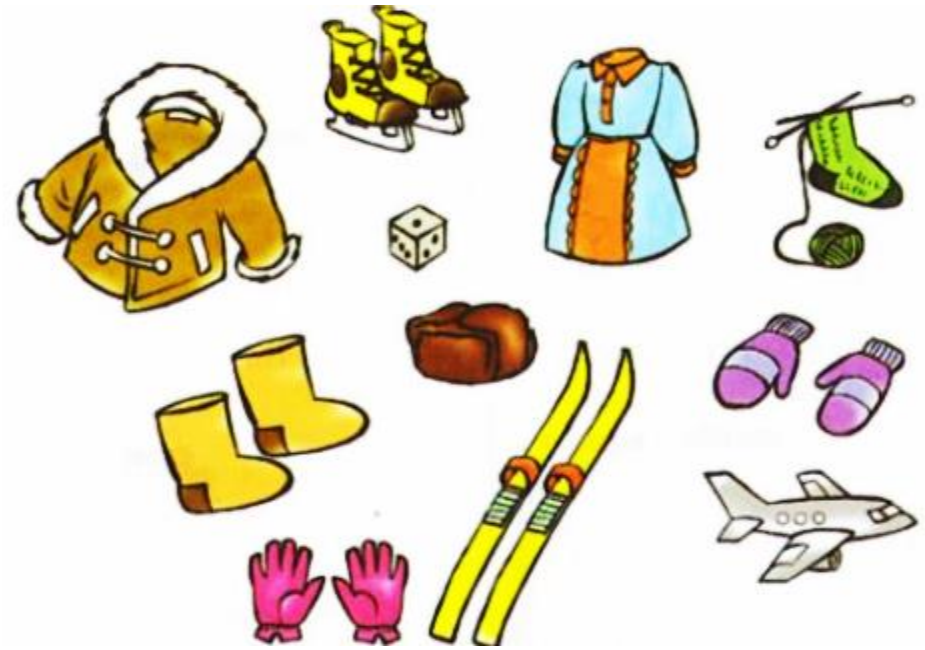

Whose ears and tails are these? Name the animals.

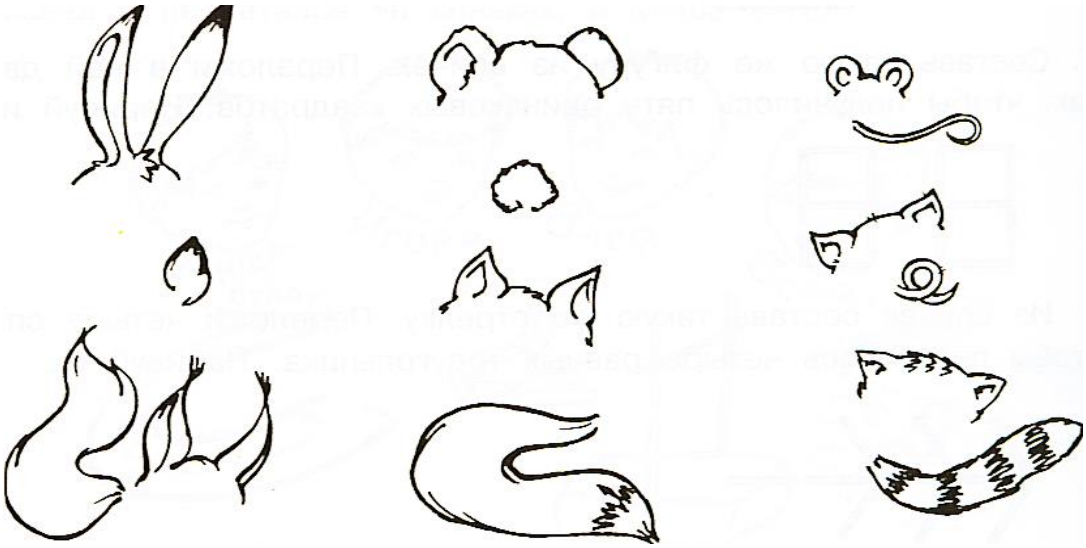

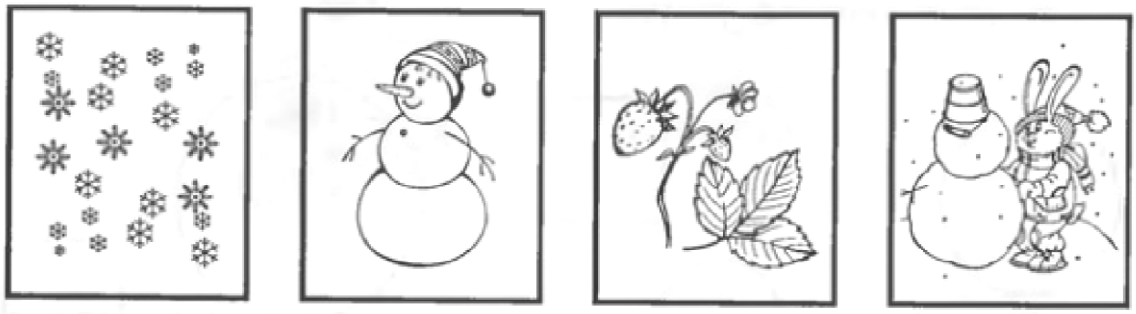

Which picture does not belong in this row?