Lesson 10. Homework

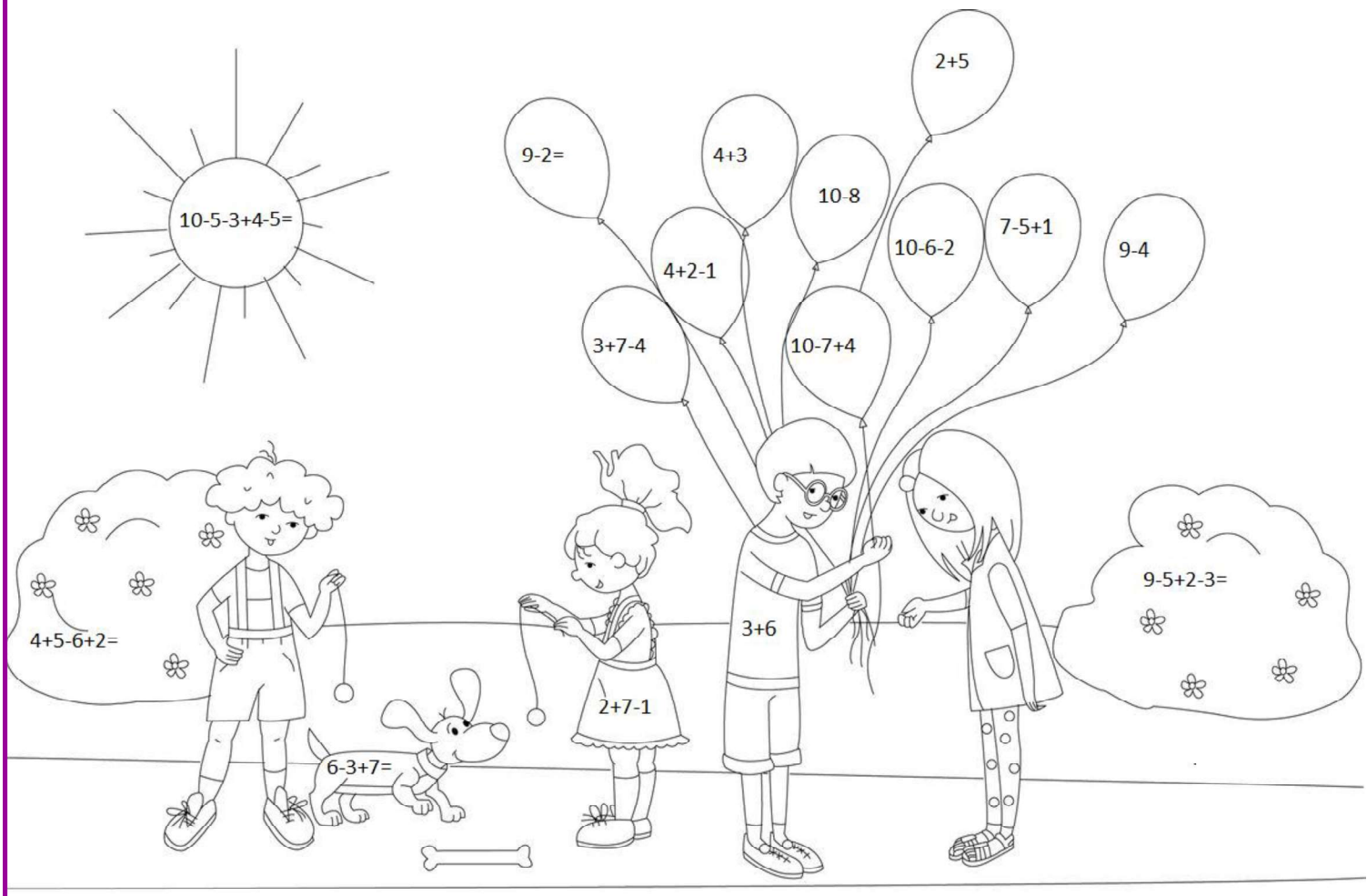

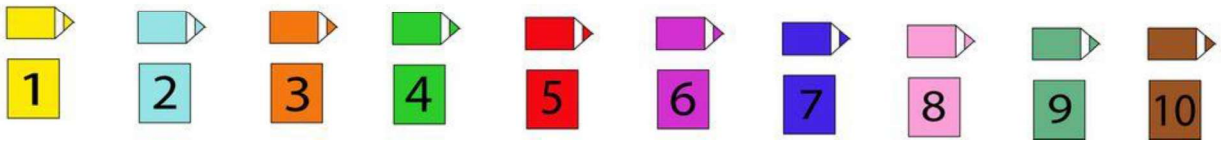

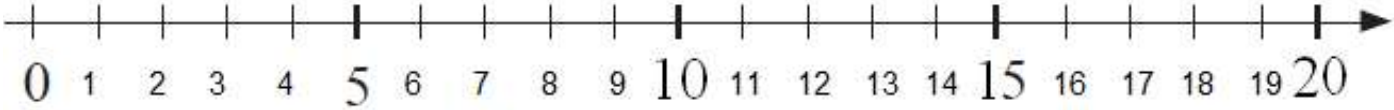

1 Color the picture according to the instruction.

2

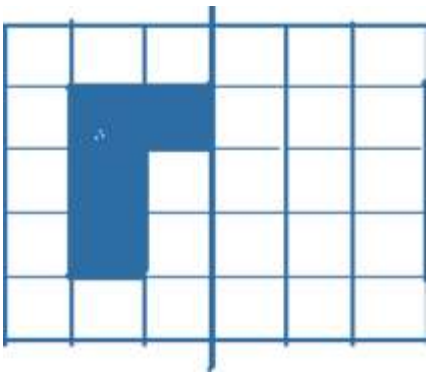

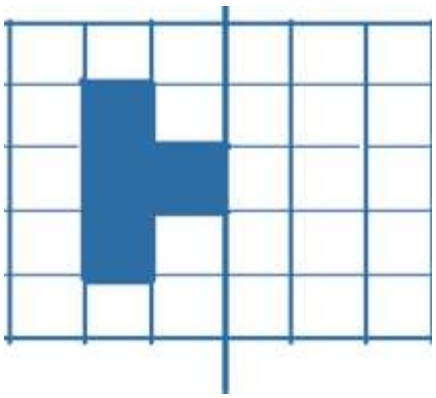

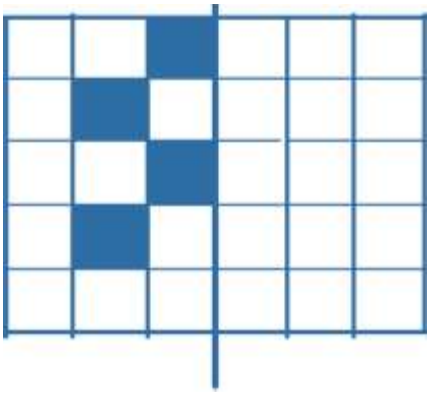

Add the mirror image of each figure.

3

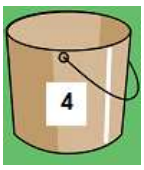

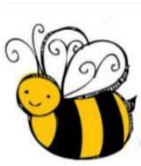

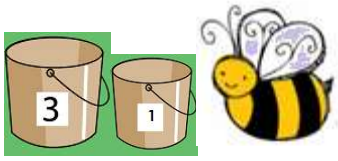

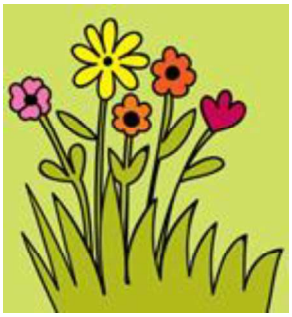

Bee Maya gathered 4 droplets of nectar in her bucket and it became full. Her friend a bee named Taya decided to help Maya to carry nectar to their beehive. Taya had two buckets that can fit 3 droplets and 1 droplet, respectively. How Maya can give her friend exactly half of her load if initially both Taya's buckets were empty?

_____

_____

4 drops	4				
3 drops	0				
1 drops	0				

4 Solve the problems.

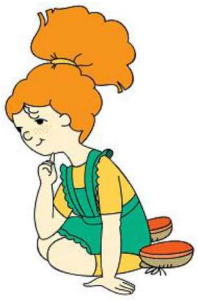

a) A year ago Betty was 4 years old? How old is Betty going to be in 3 years? _____

b) Mrs. Shore is Mary Jane's mother. Mrs. Desmond is Mrs. Shore's mother. How is Mrs. Desmond related to Mary Jane?

_____

c) Tom is Sophie's brother. Betty is Tom's sister. How is Sophie related to Betty?

_____

d) There were 6 birds on a tree branch. 2 birds flew to the opposite branch of the same tree. How many birds are there on the tree?

_____

e) There were 11 passengers on a bus. On a bus stop 3 of them got out of the bus, but 3 more people got in. How many passengers are on the bus now?_____

5 Copy the image in the square next to it.

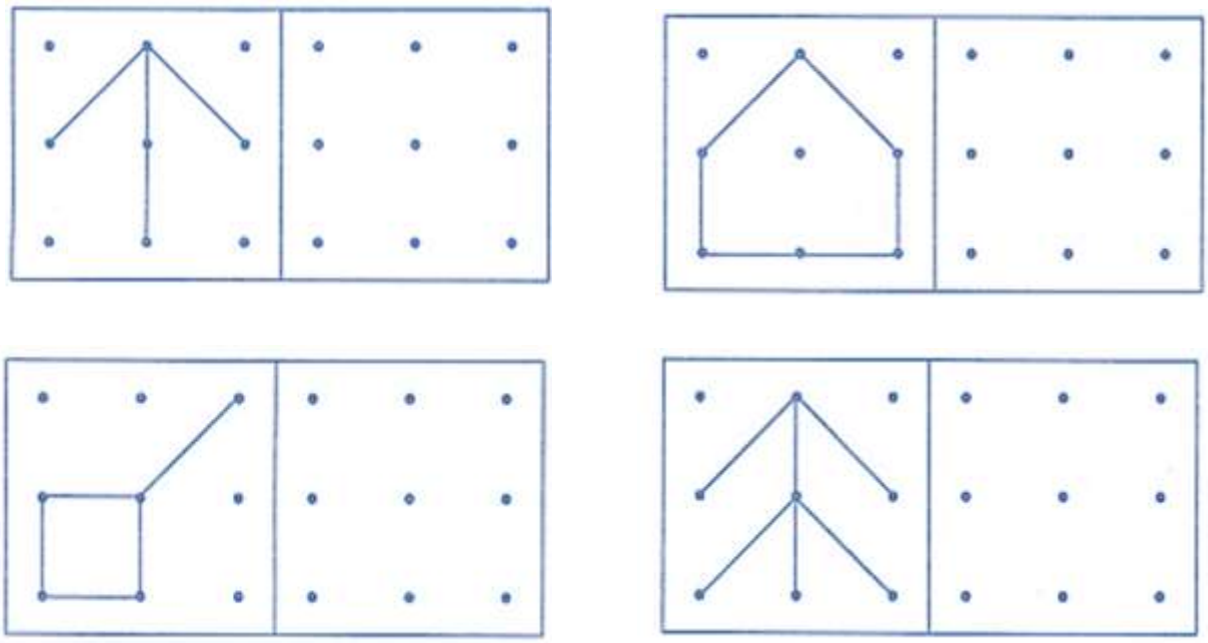

6 Fill the table according to the rule 10 = △ + ■ .

△	9		7		5		3		4		10
■		2		0		7		8		6	

7 What time is it?

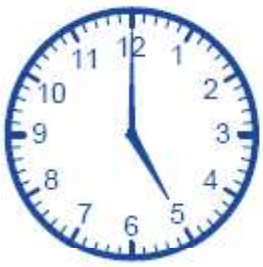

_____

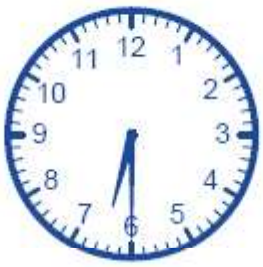

_____

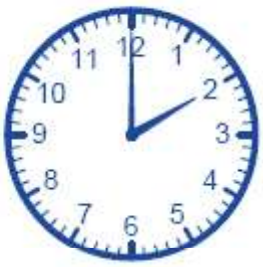

_____

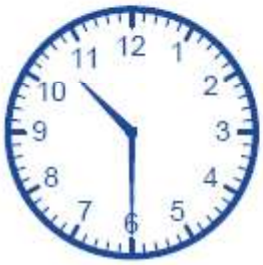

_____

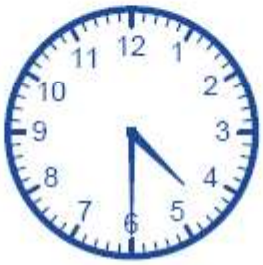

_____

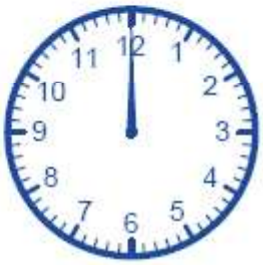

_____

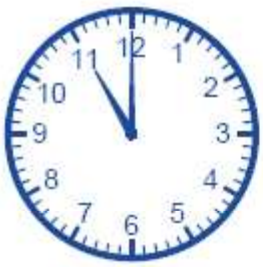

_____

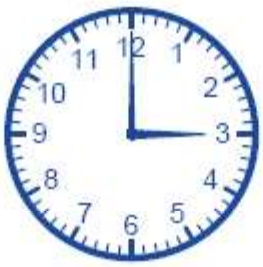

_____

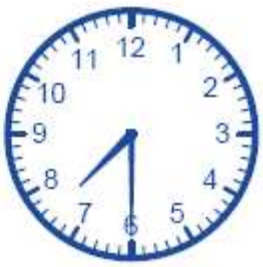

_____

8

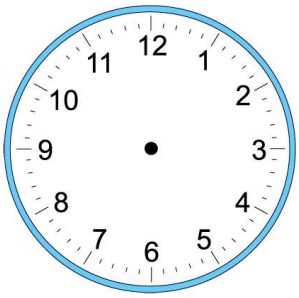

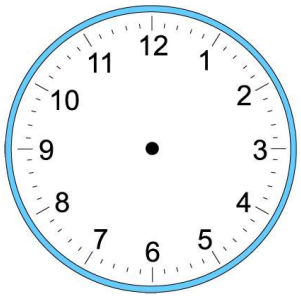

Tom went to bed at 9:00 pm. He woke up at 7:00 am. How long did he sleep?

_____ _____

Went to bed:

Woke up:

9

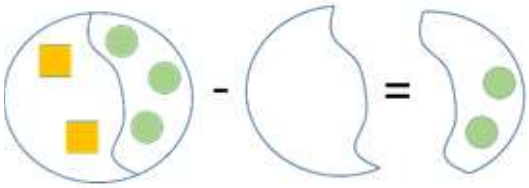

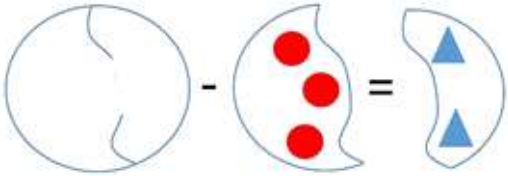

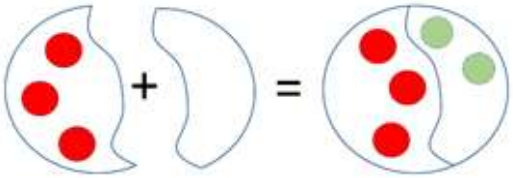

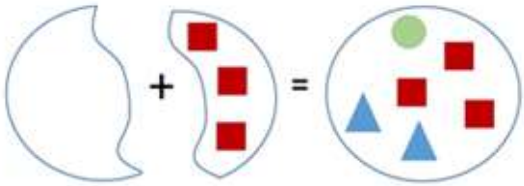

Find the missing part.

10

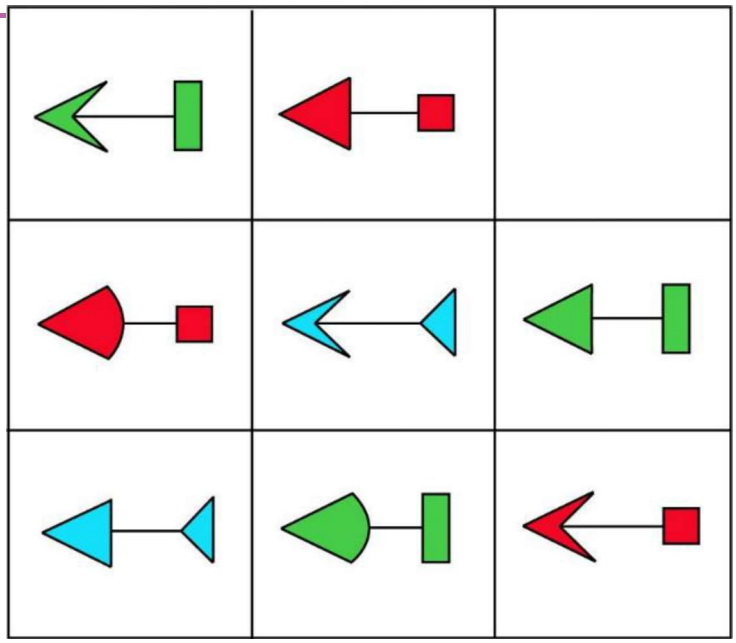

Draw the missing arrow.

11

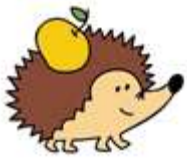

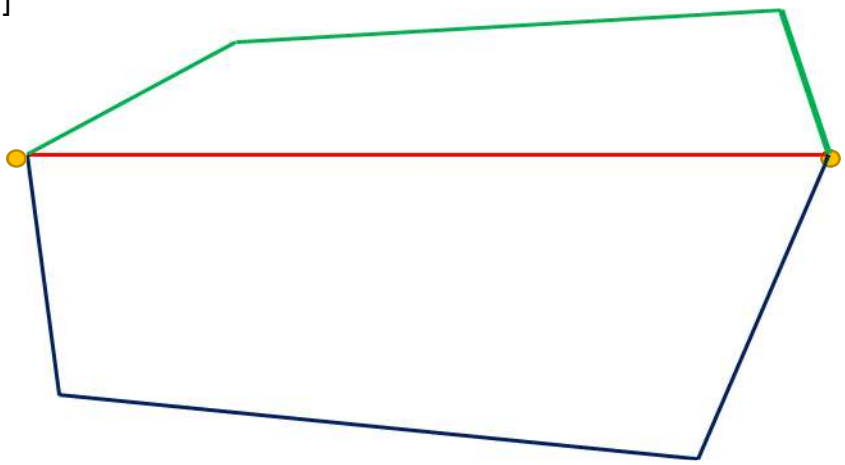

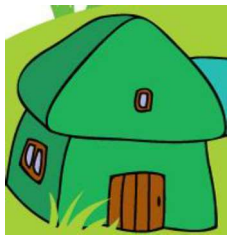

What path will get the hedgehog home the fastest? Find the length of each path in centimeters. [Please write the length of each segment (7 segments).]

Green path _____

Red path _____

Blue path _____

12

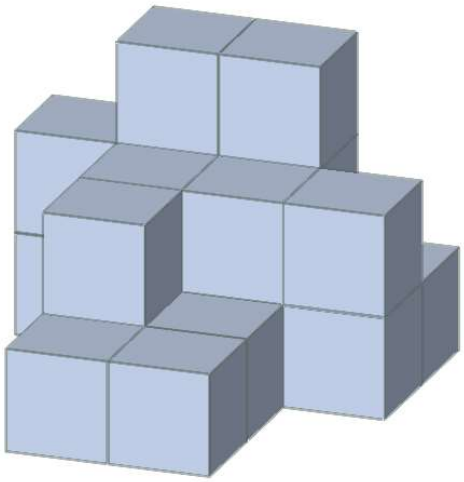

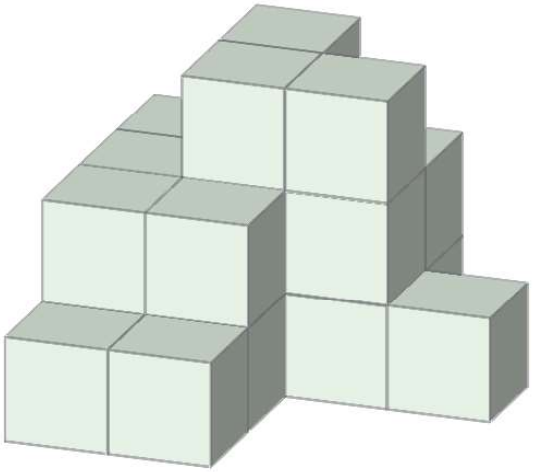

Count the cubes.

_____ _____