Classwork 13.
Algebra.

Rational number is a number which can be represented as a ratio of two integers:

$$a = \frac{p}{q}; \qquad p \in Z, and\ q \in N, \qquad (Z = \{\pm \cdots, \pm 1, 0\}, N = \{1, 2, \dots\})$$

Rational numbers can be represented as infinite periodical decimals (in the case of denominators containing only powers of 2 and 5 the periodical bloc of such decimal is 0).
Numbers, which can't be express as a ratio (fraction) $\frac{p}{q}$ for any integers p and q are irrational numbers. Their decimal expansion is not finite, and not periodical.
Examples:
0.01001000100001000001…
0.12345678910111213141516171819202 1…
What side the square with the area of a m^2 does have? To solve this problem, we have to find the number, which gives us a as its square. In other words, we have to solve the equation

$$x^2 = a$$

This equation can be solved (has a real number solution) only if a is nonnegative ($(a \geq 0)$ number. It can be seen very easily;

If $x = 0, \quad x \cdot x = x^2 = a = 0,$

If $x > 0, \quad x \cdot x = x^2 = a > 0,$

If $x < 0, \quad x \cdot x = x^2 = a > 0,$

We can see that the square of any real number is a nonnegative number, or there is no such real number that has negative square.

Square root of a (real nonnegative) number a is a number, square of which is equal to a.

There are only 2 square roots from any positive number, they are equal by absolute value, but have opposite signs. The square root from 0 is 0, there is no any real square root from negative real number.

Examples:

1. Find square roots of 16: 4 and (-4), $4^2 = (-4)^2 = 16$
2. Numbers $\frac{1}{7}$ and $\left(-\frac{1}{7}\right)$ are square roots of $\frac{1}{49}$, because $\frac{1}{7} \cdot \frac{1}{7} = \left(-\frac{1}{7}\right) \cdot \left(-\frac{1}{7}\right) = \frac{1}{49}$
3. Numbers $\frac{5}{3}$ and $\left(-\frac{5}{3}\right)$ are square roots of $\frac{25}{9}$, because

$$\left(\frac{5}{3}\right)^2 = \frac{5}{3} \cdot \frac{5}{3} = \left(-\frac{5}{3}\right)^2 = \left(-\frac{5}{3}\right) \cdot \left(-\frac{5}{3}\right) = \frac{25}{9}$$

Principal square root of a (real nonnegative) number a is a nonnegative number, square of which is equal to a.

There is a special sign for the principal square root of a number a: $\sqrt{a}$.
Examples;

1. $\sqrt{25} = 5$, it means that pribcipal square root of 25 is 5, as a nonnegative number, square of which is 25. Square roots of 25 are 5 and (-5), or $\pm\sqrt{25} = \pm 5$
2. Square roots of 121 are 11 and (-11), or $\pm\sqrt{121} = \pm 11$
3. Square roots of 2 are $\pm\sqrt{2}$.
4. A few more:

   $\sqrt{0} = 0$; $\sqrt{1} = 1$; $\sqrt{4} = 2$; $\sqrt{9} = 3$; $\sqrt{16} = 4$;

   $\sqrt{25} = 5$; $\sqrt{\frac{1}{64}} = \frac{1}{8}$; $\sqrt{\frac{36}{25}} = \frac{6}{5}$

Base on the definition of arithmetic square root we can right

$$\left(\sqrt{a}\right)^2 = a$$

To keep our system of exponent properties consistent let's try to substitute $\sqrt{a} = a^k$. Therefore,

$$\left(\sqrt{a}\right)^2 = (a^k)^2 = a^1$$

But we know that

$$(a^k)^2 = a^{2k} = a^1 \quad \Rightarrow \quad 2k = 1, \ k = \frac{1}{2}$$

And we can agree to consider arithmetic square root as fractional exponent

$$\sqrt{a} = a^{\frac{1}{2}}$$

$$\left(\sqrt{a}\right)^2 = a, \quad \left(\sqrt{b}\right)^2 = b, \quad \left(\sqrt{a}\right)^2\left(\sqrt{b}\right)^2 = \left(\sqrt{a}\sqrt{b}\right)^2 = ab = \left(\sqrt{ab}\right)^2 \Rightarrow \sqrt{a}\sqrt{b} = \sqrt{ab}$$

To solve equation $x^2 = 23$ we have to find two sq. root of 23. $x = \pm\sqrt{23}$. 23 is not a perfect square as 4, 9, 16, 25, 36 …

Geometry. **Pyphagorian theorem.**

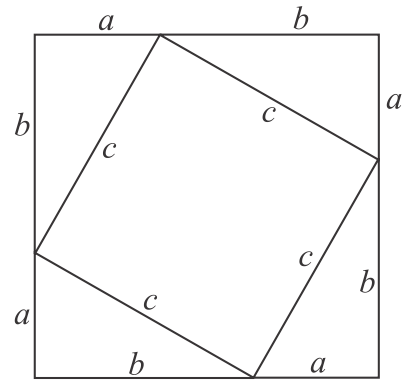

4 identical right triangles are arranged as shown on the picture. He area of the big square is $S = (a+b)\cdot(a+b) = (a+b)^2$, the are of the small square is $s = c^2$. The area of 4 triangles is $4 \cdot \frac{1}{2}ab = 2ab$. But also cab be represented as $S - s = 2ab$

$2ab = (a+b)\cdot(a+b) - c^2 = a^2 + 2ab + b^2 - c^2$

$\Rightarrow \qquad a^2 + b^2 = c^2$

к

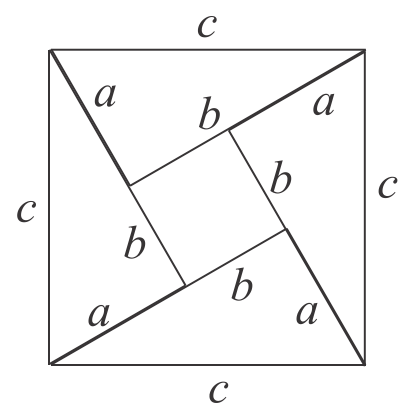

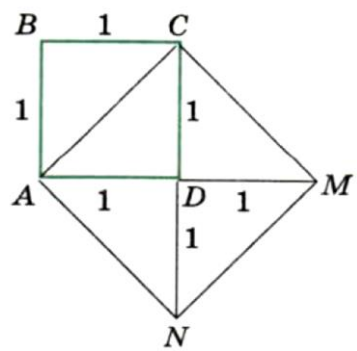

The length of the segment [AC] is $\sqrt{2}$ (from Pythagorean theorem). The area of the square ACMN is twice the area of the square ABCD. Let assume that the $\sqrt{2}$ is a rational number, so it can be represented as a ratio $\frac{p}{q}$, where $\frac{p}{q}$ is nonreducible fraction.

$$\left(\frac{p}{q}\right)^2 = 2 = \frac{p^2}{q^2}$$

Or $p^2 = 2q^2$, therefore p^2 is an even number, and p itself is an even number, and can be represented as $p = 2p_1$., consequently

$p^2 = (2p_1)^2 = 4{p_1}^2 = 2q^2$

$2{p_1}^2 = q^2 \Rightarrow q$ also is an even number and can be written as $q = 2q_1$.

$$\frac{p}{q} = \frac{2p_1}{2q_1}$$

therefore fraction $\frac{p}{q}$ can be reduced, which is contradict the assumption. We proved that the $\sqrt{2}$ isn't a rational number by contradiction.

Exercises:

1. Prove that the value of the following expressions is a rational number.

   a. $(\sqrt{2}-1)(\sqrt{2}+1)$
   b. $(\sqrt{5}-\sqrt{3})(\sqrt{5}+\sqrt{3})$
   c. $(\sqrt{2}+1)^2+(\sqrt{2}-1)^2$
   d. $(\sqrt{7}-1)^2+(\sqrt{7}+1)^2$
   e. $(\sqrt{7}-2)^2+4\sqrt{7}$

2. Simplify the expressions:

   $a.\ \dfrac{a^{-2}-b^{-2}}{a^{-1}+b^{-1}}$; $\quad b.\ \dfrac{a^{-4}-b^{-4}}{a^{-2}+b^{-2}}$ $\quad c.\ \dfrac{\frac{2a}{1-a}}{1-\left(\frac{1-a}{2a}\right)^{-1}}$

3.

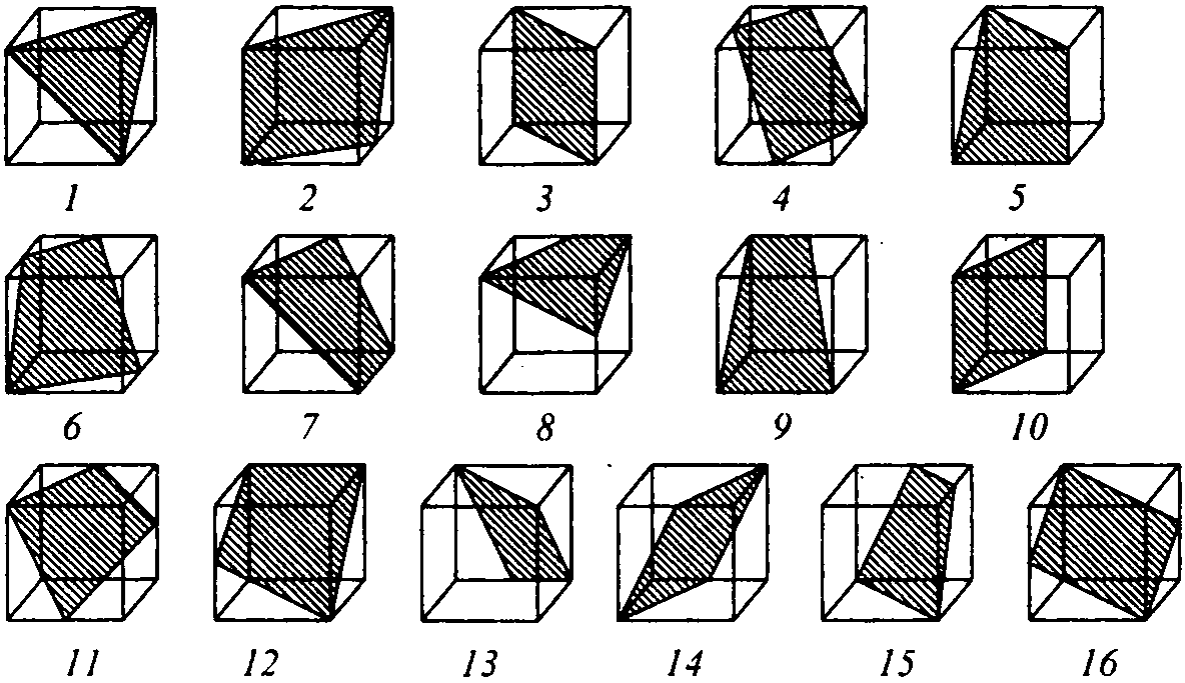
1
2
3
4
5
6
7
8
9
10
11
12
13
14
15
16