Homework 20

Problem 1

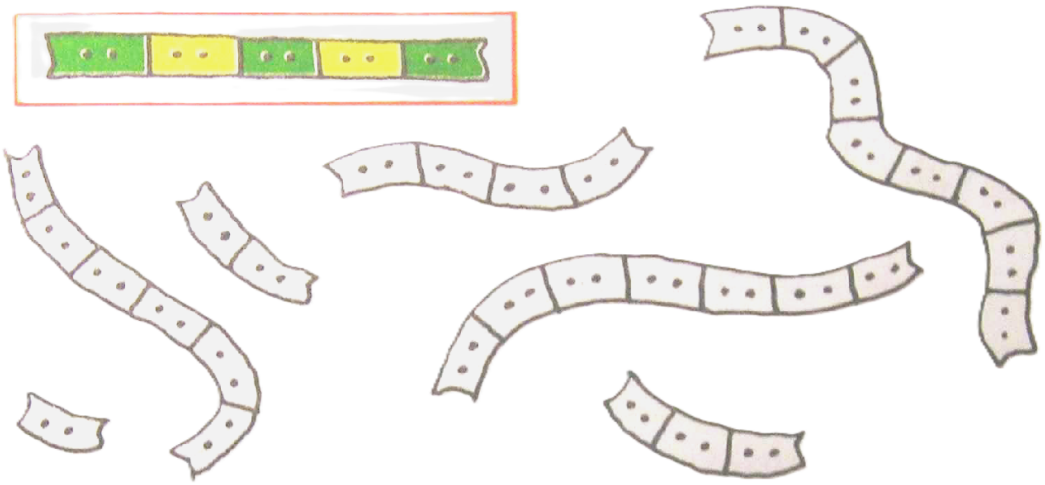

Carefully examine the framed piece of ribbon. Count how many segments it has. Color in the shorter ribbons. Connect each ribbon with the corresponding number.

1 2 3 4 5 6 7 8

Problem 2

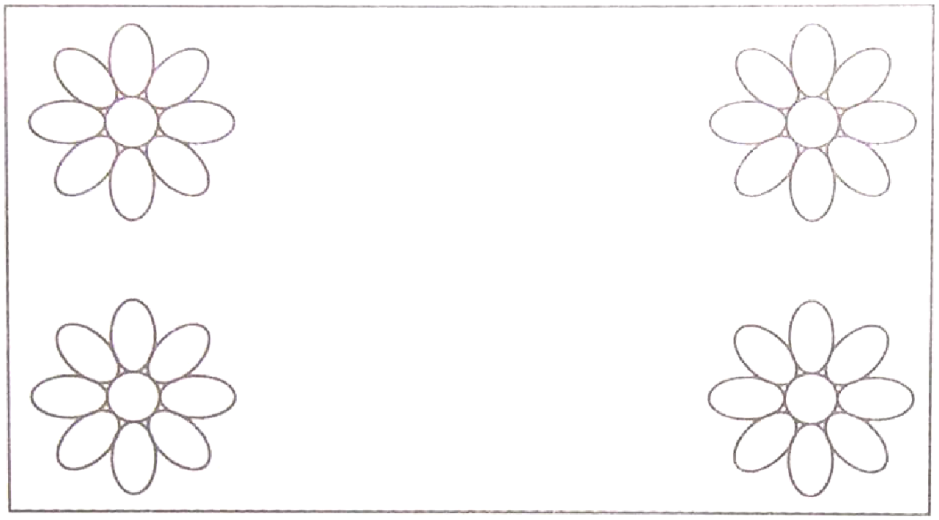

Color the flower in the **top left** corner **red**, in the **lower right** - **yellow**, **lower left** - **blue**, **top right** - **orange**. Draw another flower in the middle.

Problem 3

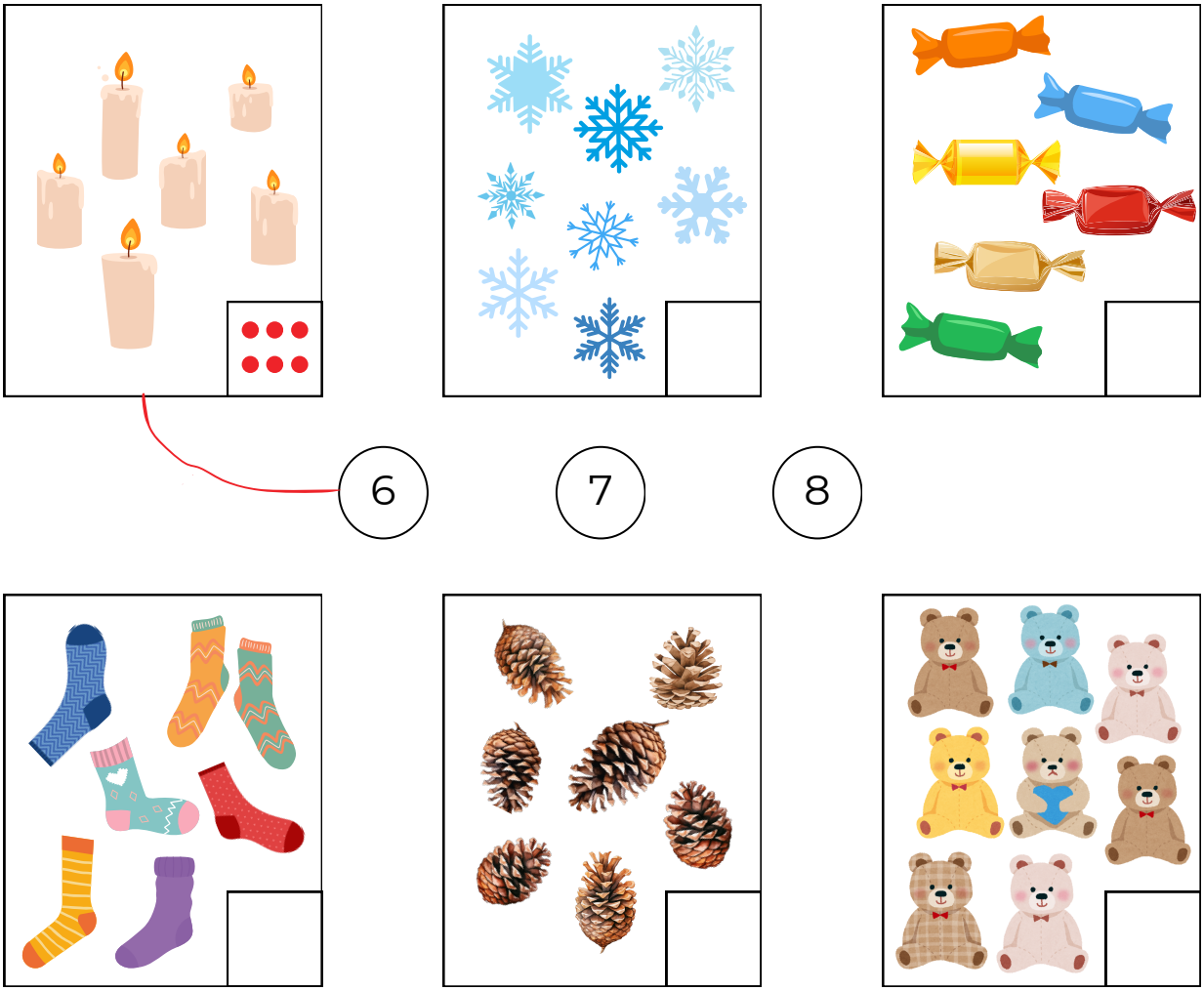

Count the objects and connect the pictures with the matching numbers. In the empty boxes, put the correct number of dots.

Problem 4

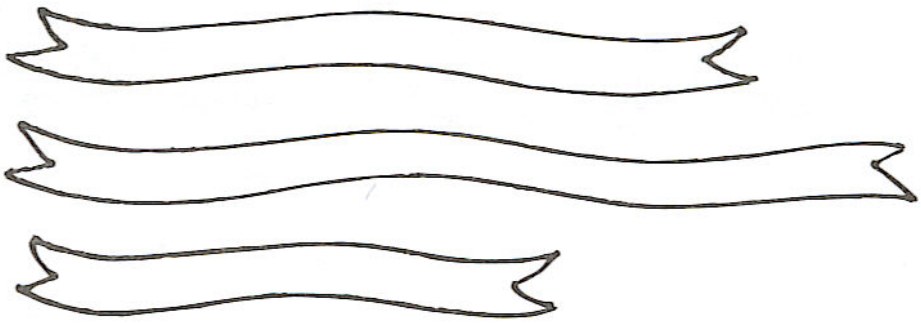

The red ribbon is longer than the blue but shorter than the yellow. Color the ribbons.

Problem 5

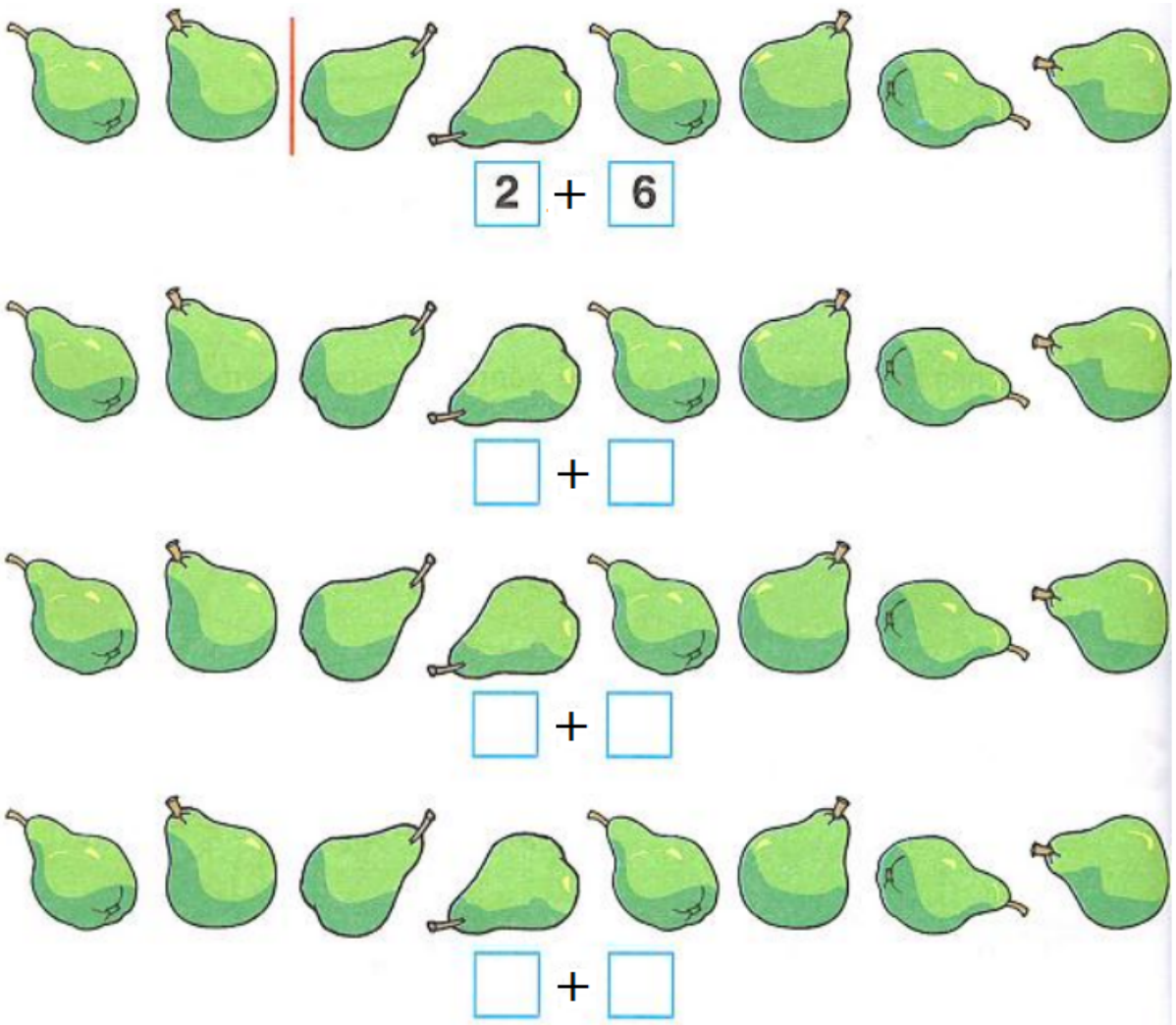

Put 8 pears onto 2 plates in as many ways as possible.

Problem 6

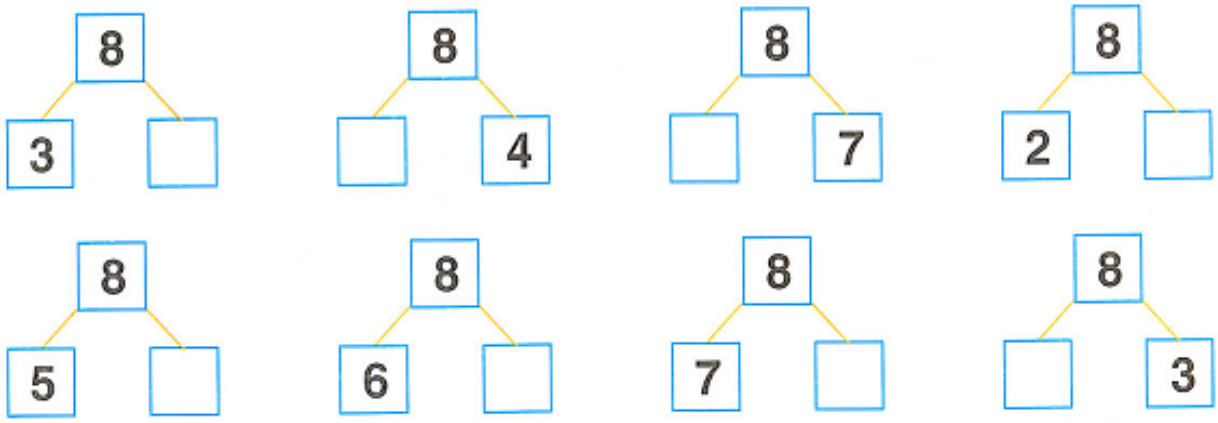

Put the numbers into the «windows».

Problem 7

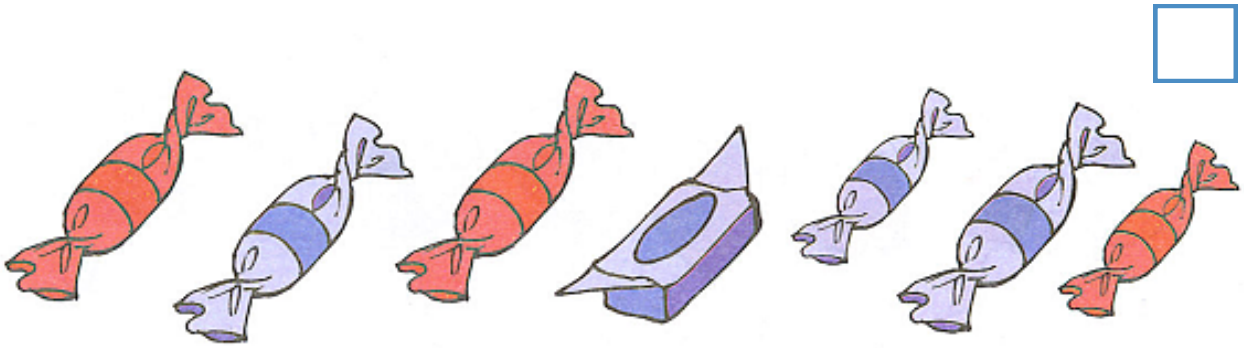

Count how many candies are in the picture. Write the number:

How many candies of the same **size** can you put into each vase?

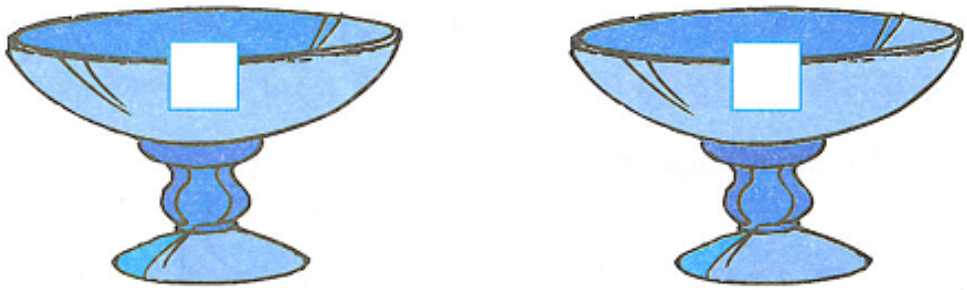

How many candies of the same **color** can you put into each vase?

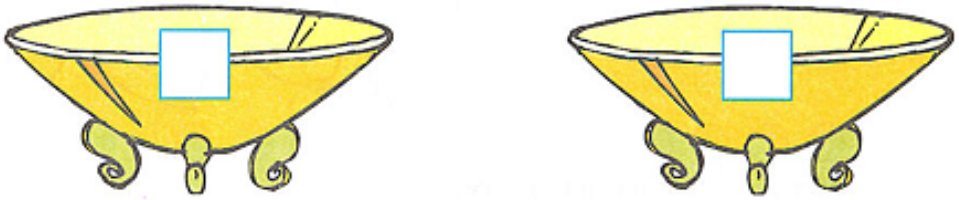

How many candies of the same **shape** can you put into each vase?

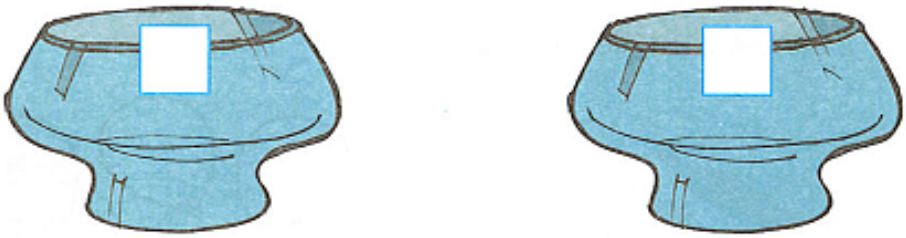

Problem 8

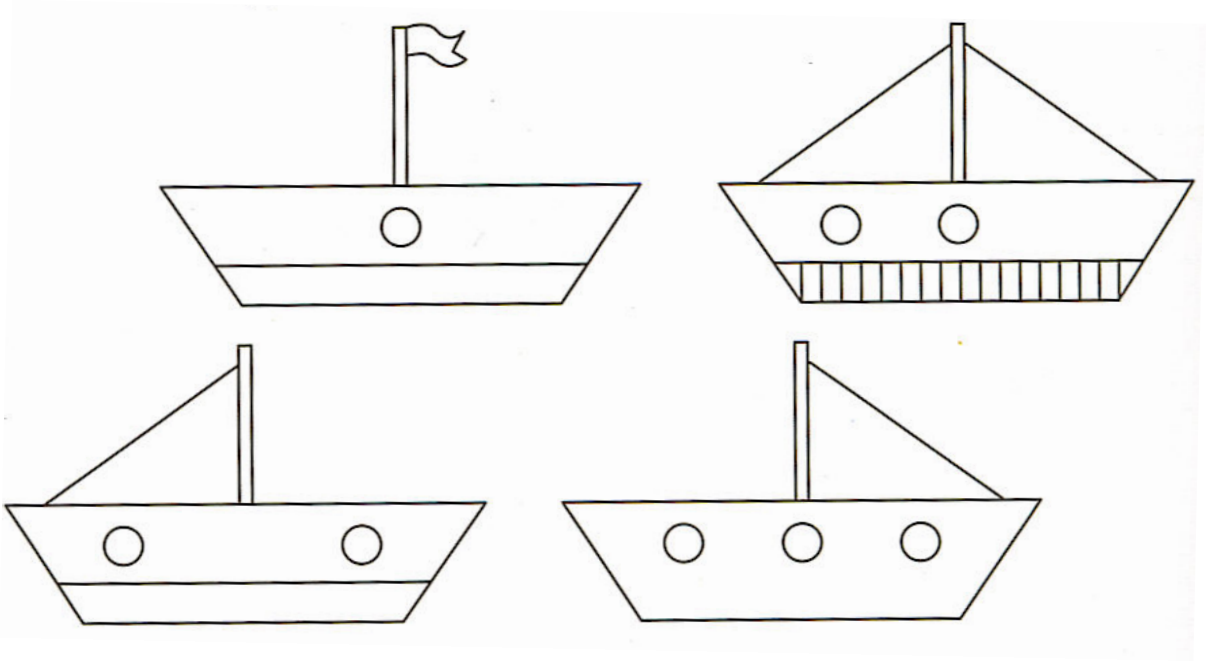

Make all the boats the same.

Problem 9

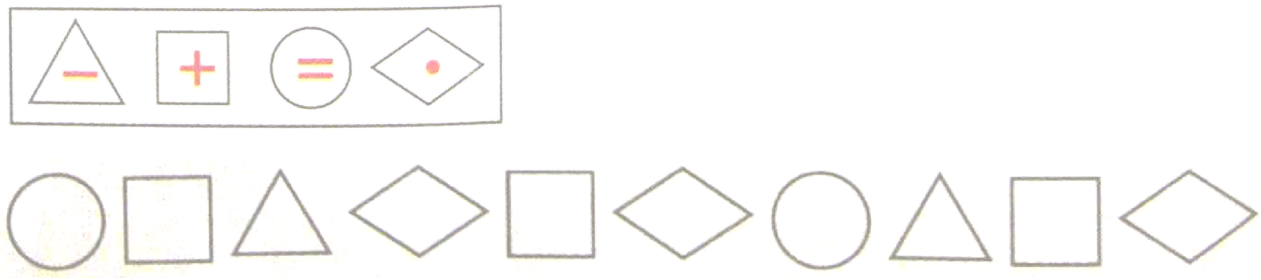

Write the signs in the shapes exactly as it's shown in the diagram.

Problem 10

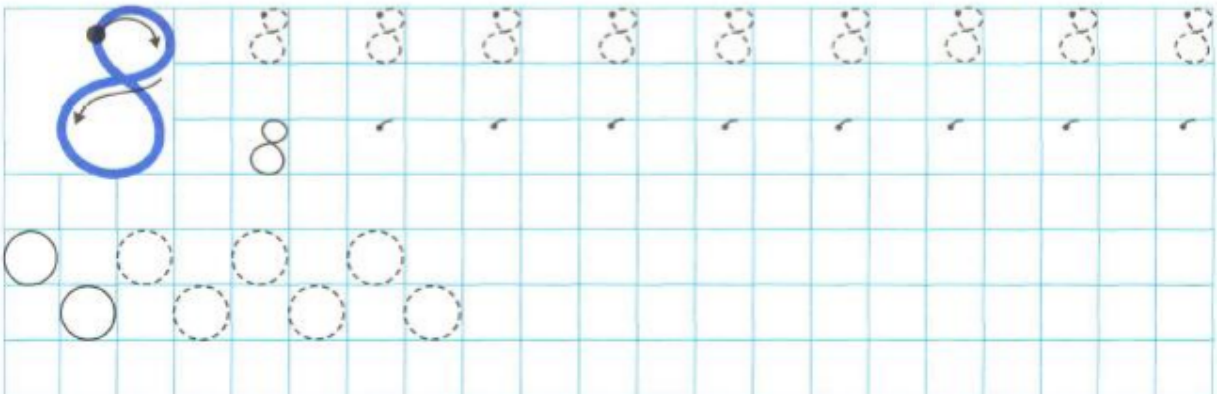

Practice writing number 8. Trace and finish the pattern.