Homework 11

Problem 1

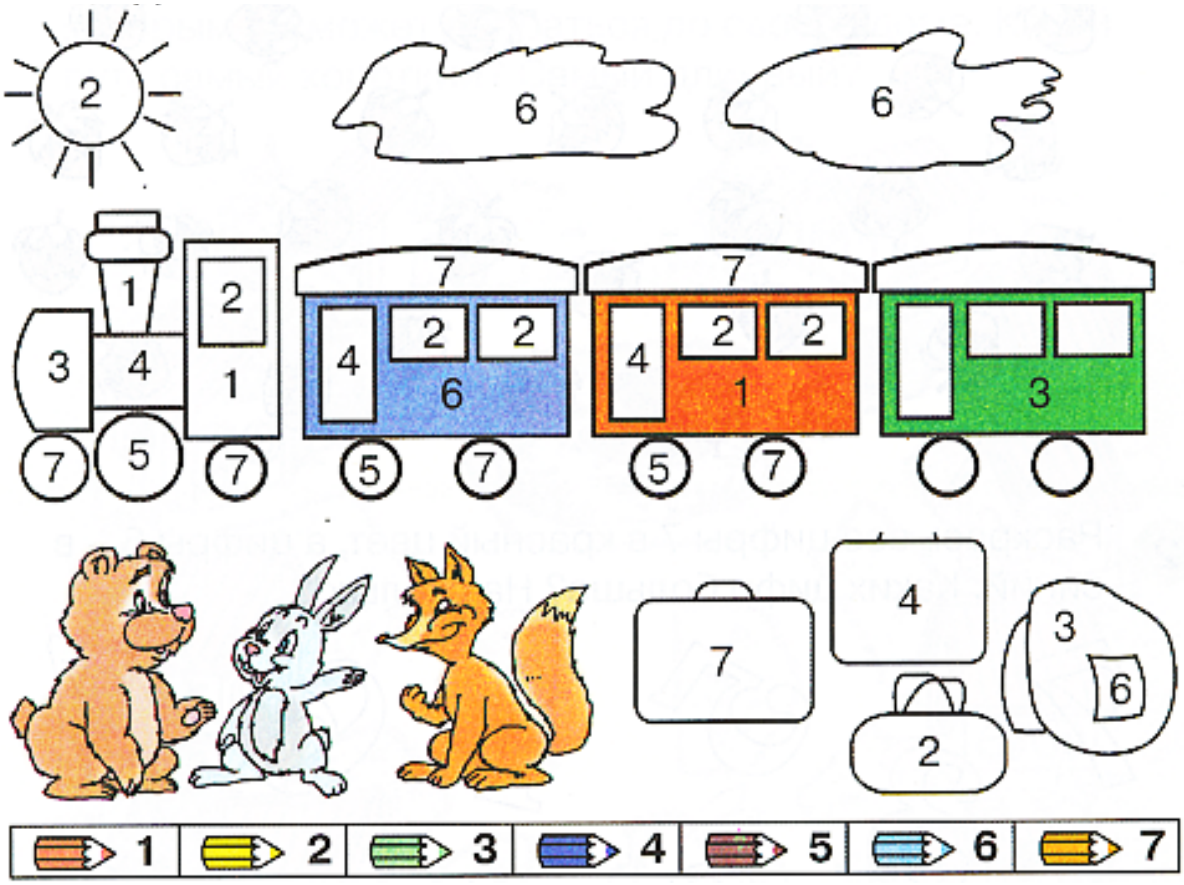

Color the picture according to the color - number rule.

Problem 2

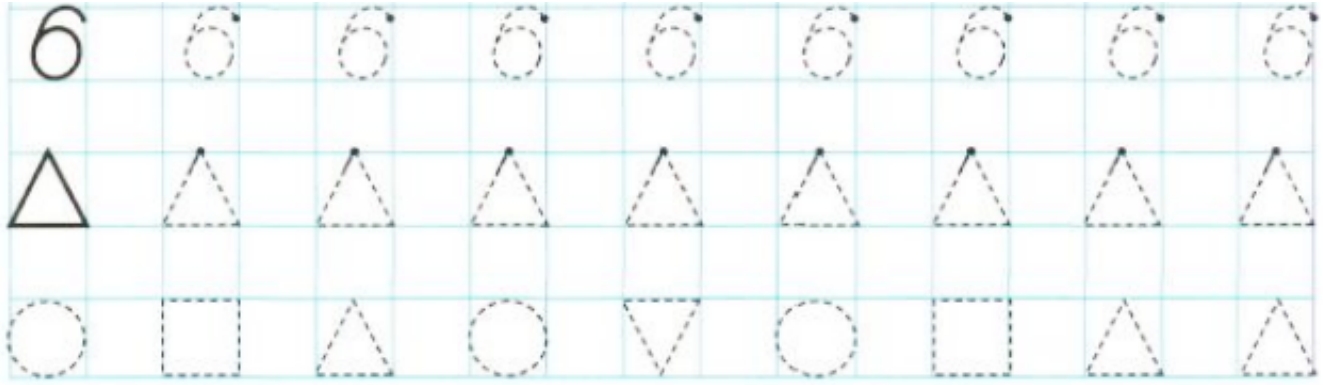

Trace and finish the pattern.

Problem 3

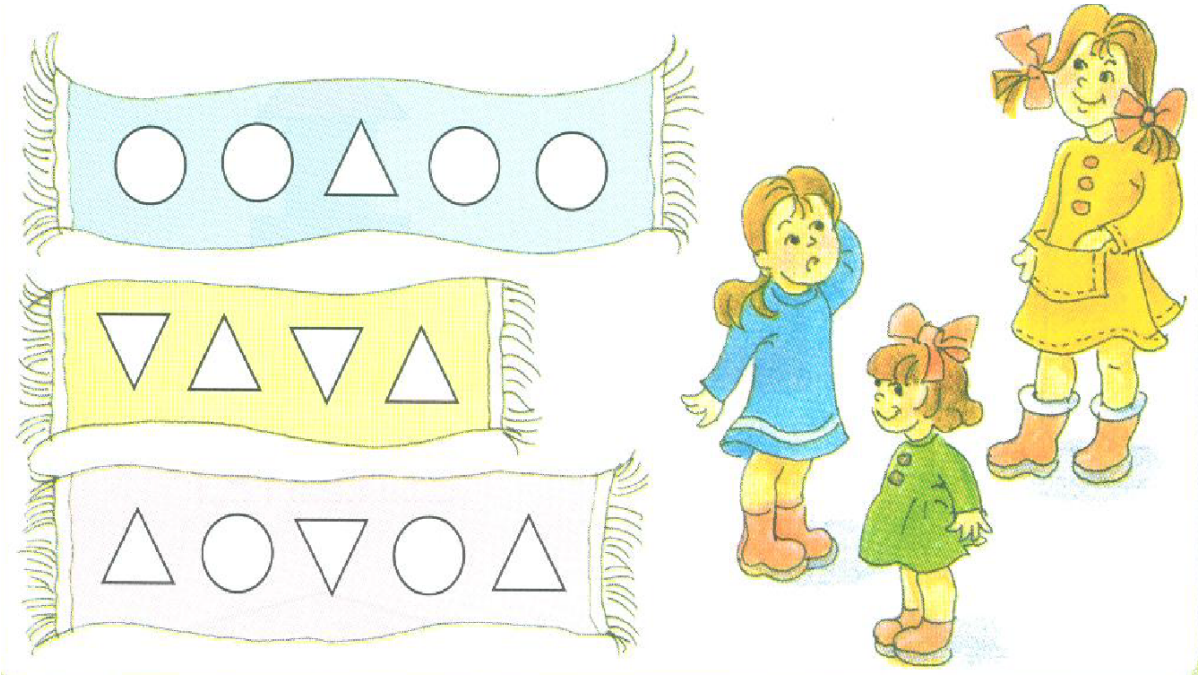

Color the scarves. Connect the longest scarf with the tallest girl, and the shortest scarf with the shortest girl. Name two differences between the tallest and shortest girls.

Problem 4

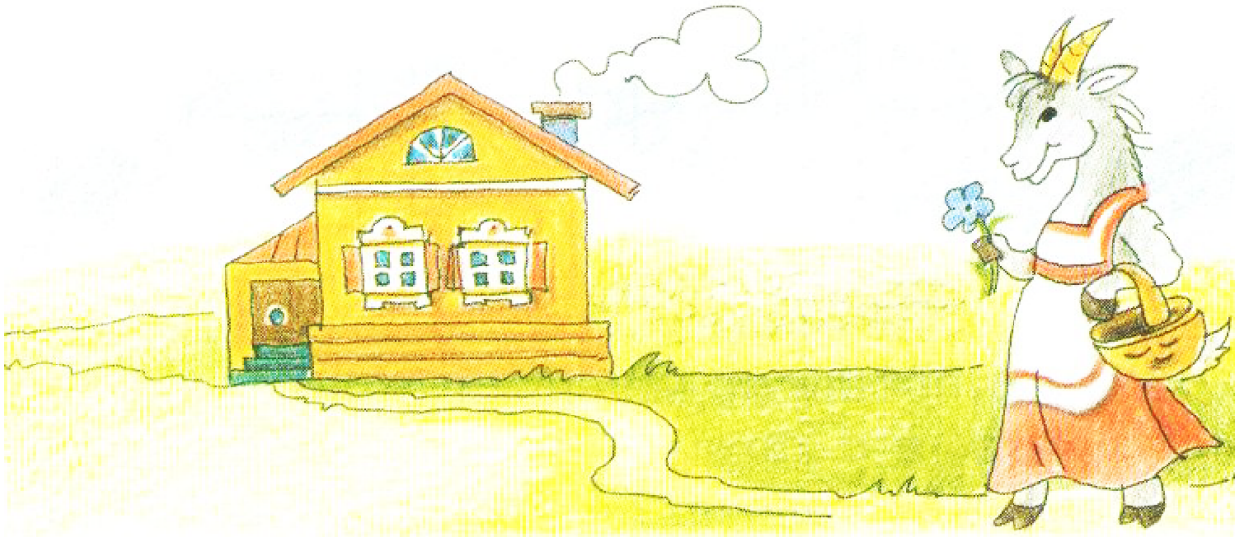

Draw a fence to the right of the house, a pine tree to the left of the house, and 3 flowers in front of the house.

Problem 5

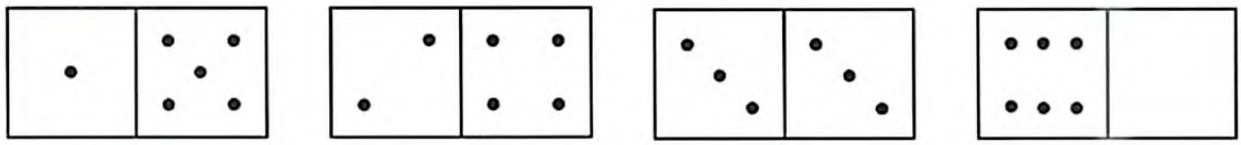

Look at the dominos. Count the dots in each window, then write the correct combinations in each box corresponding to each picture.

$1 + \square = 6$ $\quad$ $2 + \square = 6$ $\quad$ $3 + \square = 6$ $\quad$ $6 + \square = 6$

$\square + 5 = 6$ $\quad$ $\square + 4 = 6$ $\quad$ $\square + 3 = 6$ $\quad$ $\square + 6 = 6$

Problem 6

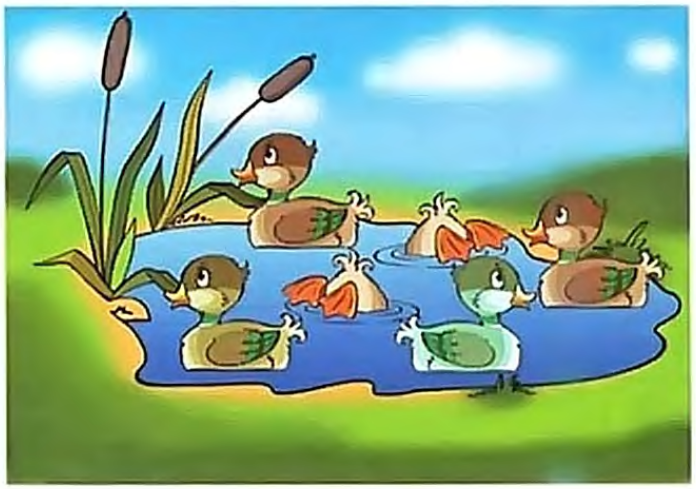

Think of a story with numbers based on what you see in the picture. Record these numbers (and other necessary symbols) in the blue boxes to make a mathematical expression.

$\square \quad \square \quad \square \quad = \quad \square$

Problem 7

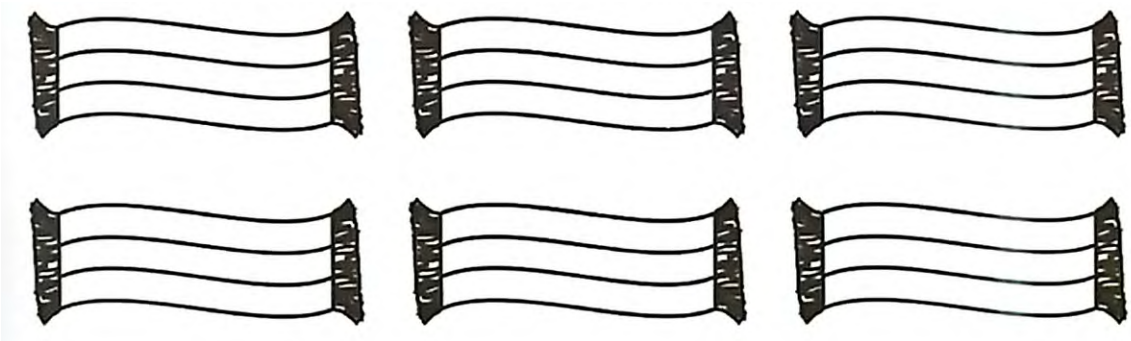

Color in the towels in three different color combinations (using **BLUE**, **YELLOW**, and **RED**) without repeating the pattern.

Problem 8

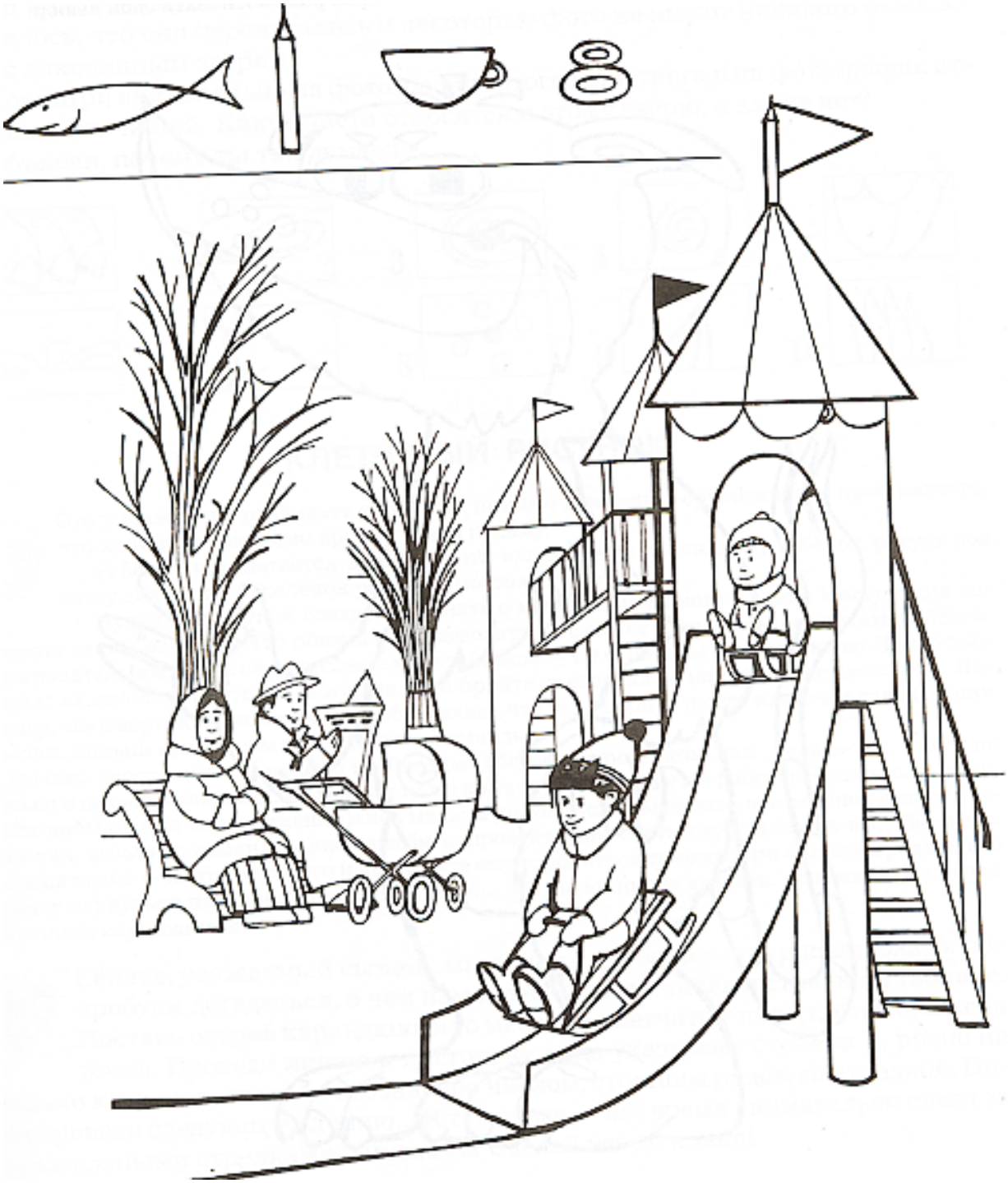

Put the pictures in order. Write 1, 2, 3, and 4 in the boxes to put them in order.