1.

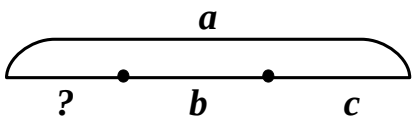

Subtracting a sum: $\boldsymbol{a - (b + c) = a - b - c}$

$55 - (\boldsymbol{a} + 5) =$ _____ $\boldsymbol{x} - (3 + \boldsymbol{y}) =$ _____

$21 - 2 \cdot (\boldsymbol{x} + 1) =$ _____ $21 - 2 \cdot (\boldsymbol{x} - 1) =$ _____

$2\boldsymbol{x} - (\boldsymbol{y} + \boldsymbol{x}) =$ _____ $2\boldsymbol{x} - (\boldsymbol{y} - \boldsymbol{x}) =$ _____

2. Simplify and solve the equation: $2\boldsymbol{x} + 2 \times (3\boldsymbol{x} - 1) = 2$

Review Circle:

*A circle is a set of **all** points located on a given distance (**radius**) from its center!*

3.

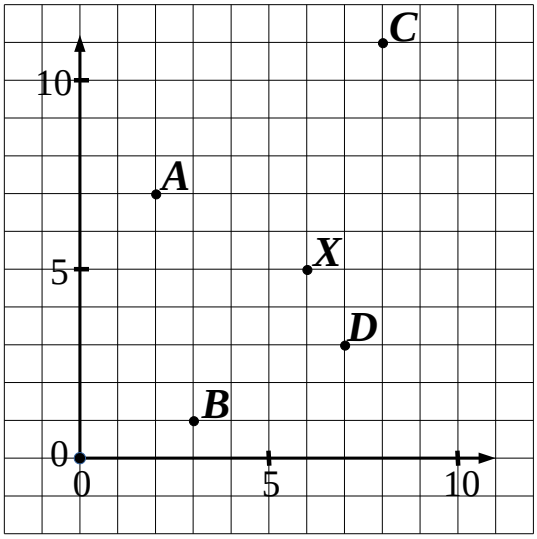

Construct appropriate circles to answer the questions.

Plot $\boldsymbol{q}$ = Circ($\boldsymbol{X}$, 5)

Compare:

$|\boldsymbol{AX}|$ ☐ 5 $|\boldsymbol{BX}|$ ☐ 5

$|\boldsymbol{CX}|$ ☐ 5 $|\boldsymbol{DX}|$ ☐ 5

Find all points of the circle q located on the same distance from point $\boldsymbol{A}$ as point $\boldsymbol{X}$.

Negative coefficients in equations $ax + b = c$**:**

4. Analyze and undo operations in the following equations:

$3 + \mathbf{x} = 12$

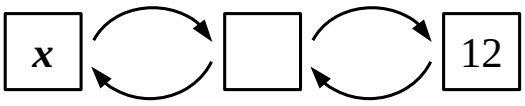

$3\boldsymbol{x} + 6 = 12$

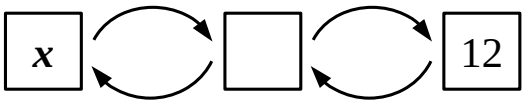

$12 - \boldsymbol{x} = 3$

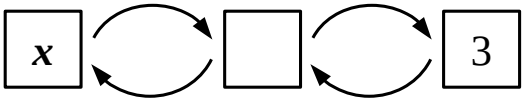

$12 - 6\boldsymbol{x} = 3$

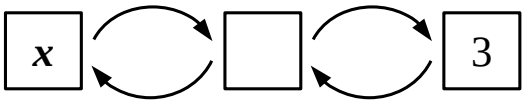

5. *Solve world problems on* ***combined productivity****:*

A. An old robot can pack 20 boxes in an hour. A newer model can pack 30 boxes in the same time.

How long will it take an old robot to pack 180 boxes? _____

How long will it take a new robot to pack 180 boxes? _____

How long will it take the two robots to pack 180 boxes if they work together?

_____

_____

B. An old printer prints 50 pages per minute. A new printer prints 100 pages per minute.

How long will it take an old printer to print 300 pages? _____

How long will it take a new printer to print 300 pages? _____

How long will it take both printers to print 300 pages if they work together?

_____

_____

Intersecting Circles

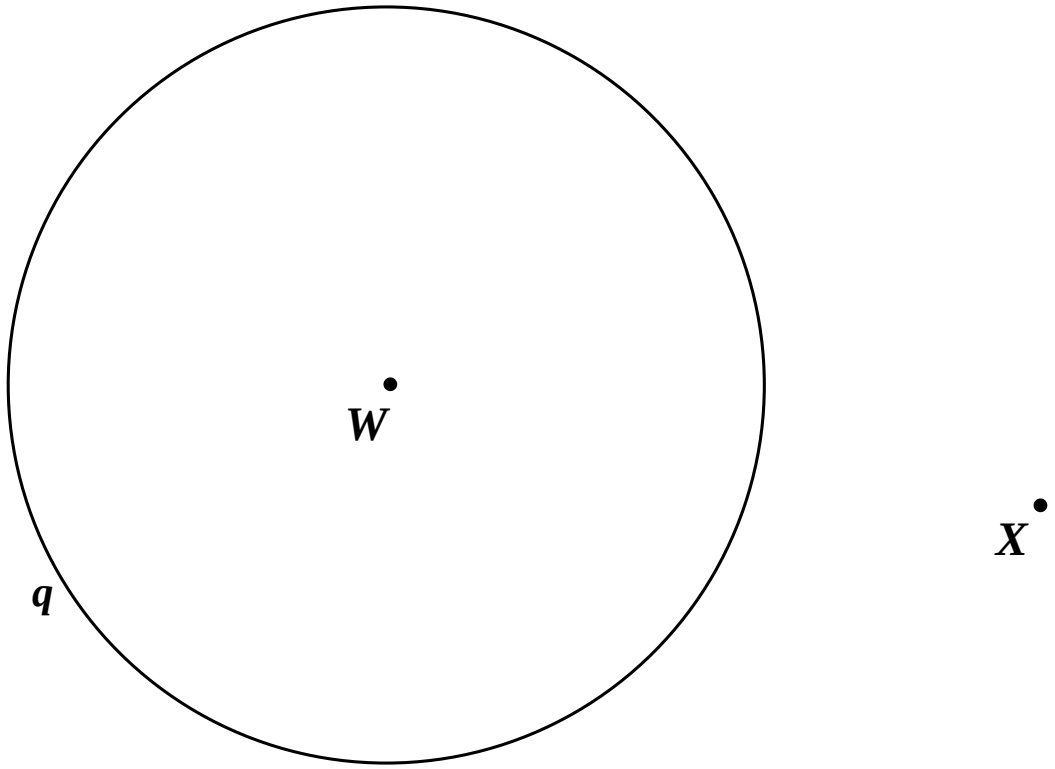

Plot ***WX***

1. Plot ***a*** = Circ(***X***, 8 cm)

2. Plot ***b*** = Circ(***X***, 7 cm)

3. Plot ***c*** = Circ(***X***, 6 cm)

4. Plot ***d*** = Circ(***X***, 5 cm)

5. Plot ***e*** = Circ(***X***, 4 cm)

6. Plot ***f*** = Circ(***X***, 4½ cm)

Consider the family of ***concentric*** circles ***a***, ***b***, … ***f***

What happens to the location of the intersection points of the circle q and the circles from the concentric family?

Is there a circle around point X that has only 1 intersection point with circle ***q***?