Math 2
Classwork 1

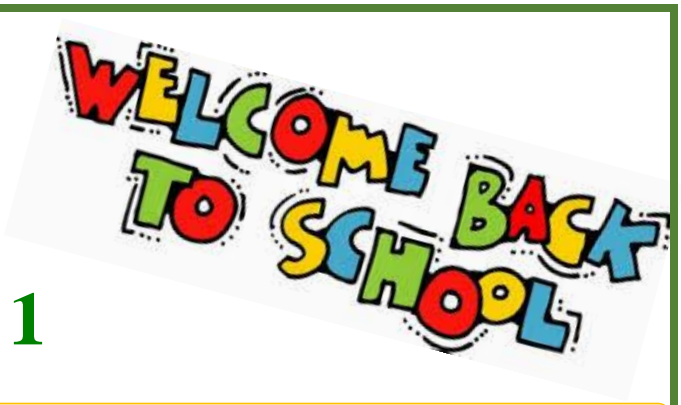

How much did you forget over the summer?

1

JUNE

a) 7 + 4=

b) 16 + 8 =

d) 34 + 11 =

2

a) 14 – 7 =

b) 27 – 17 =

c) 18 – 11=

3

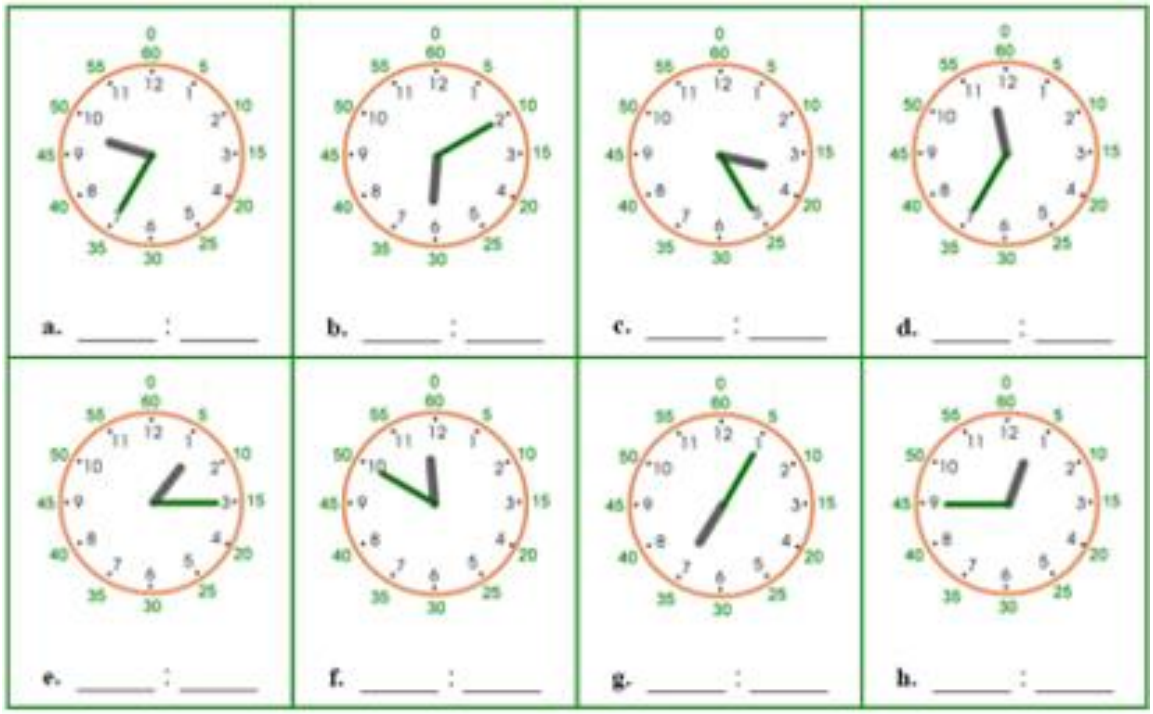

Telling time:

JULY

4 Compare, using <, > or =.

6 + 2 ☐ 6 – 2

7 + 3 ☐ 7 + 1 + 1

24 – 6 ☐ 22 – 4

5 – 2 ☐ 15 – 12

6 + 3 ☐ 6 + 2

14 + 0 ☐ 14 – 0

5 Continue patterns (write next 4 numbers):

11, 13, 15, 17, _____

15, 25, 35, _____

80, 75, 70, _____

6 Use addition and subtraction to find Family Numbers in each case:

a.

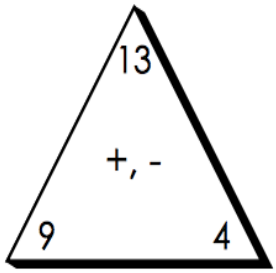

____ + ____ = ____

____ + ____ = ____

____ - ____ = ____

____ - ____ = ____

b.

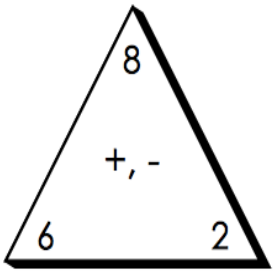

____ + ____ = ____

____ + ____ = ____

____ - ____ = ____

____ - ____ = ____

c.

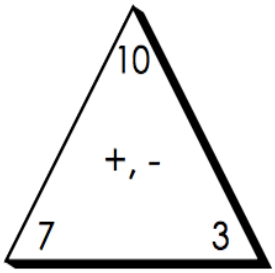

____ + ____ = ____

____ + ____ = ____

____ - ____ = ____

____ - ____ = ____

AUGUST

7. Three pairs of points are given - A and B, C and D, E and F.

1. Using a ruler draw a line segment $\overline{AB}$
2. Using a ruler, draw a ray $\overrightarrow{CD}$
3. Using a ruler, draw a line $\overleftrightarrow{EF}$

A • C • • E

D •

B • • F

8. Solve for x and check your answers. Use a diagram if you need.

a)

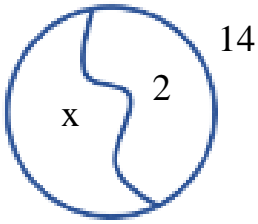

$x + 2 = 14$

b)

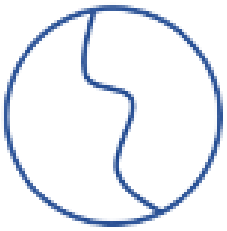

$x - 5 = 14$

c)

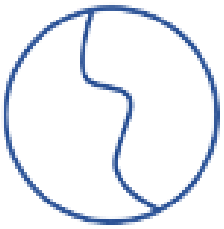

$14 - x = 11$

$x = 14 - 2$

$x = 12$

Check: $12 + 2 = 14$

9.

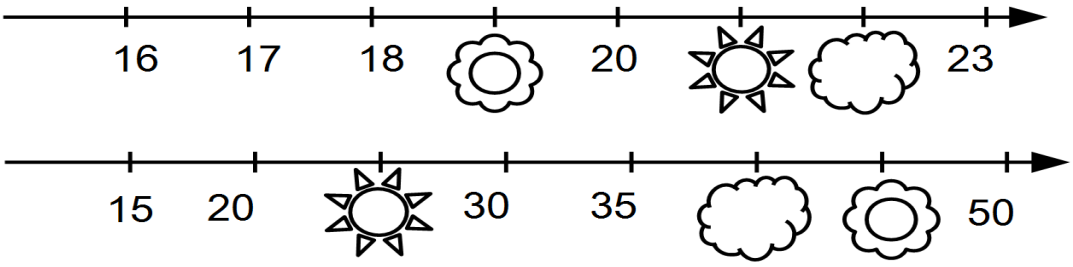

What numbers are hidden under the pictures?

Eggs come in boxes of 12. Tom and Jane family has one box. Tom likes scramble eggs for his breakfast with 3 eggs, Jane likes 2 hard-boiled eggs for her breakfast. How many eggs left in the box after the breakfast?