# Math 3 Homework 9

**1** Compare the expressions without calculating its values. Use <, >, =

$5 \times 6 - 5$ ____ $5 \times 5 + 5$

$48 + 20$ ____ $4 \times 5 + 50$

$7 \times 6 + 7$ ____ $6 \times 7 + 6$

$24 + 32$ ____ $(32 - 24) \times 7$

**2** Calculate:

20 x 30 =

15 x 100 =

200 x 2 =

50 x 100 =

25 x 10 =

40 x 10 =

**3** At the school's art exhibition 40 drawings were presented. Out of them 8 drawings were made in pencil, and the rest were made with paints. How many times more drawings are done with paints than with a pencil?

_____

_____

_____

**4**

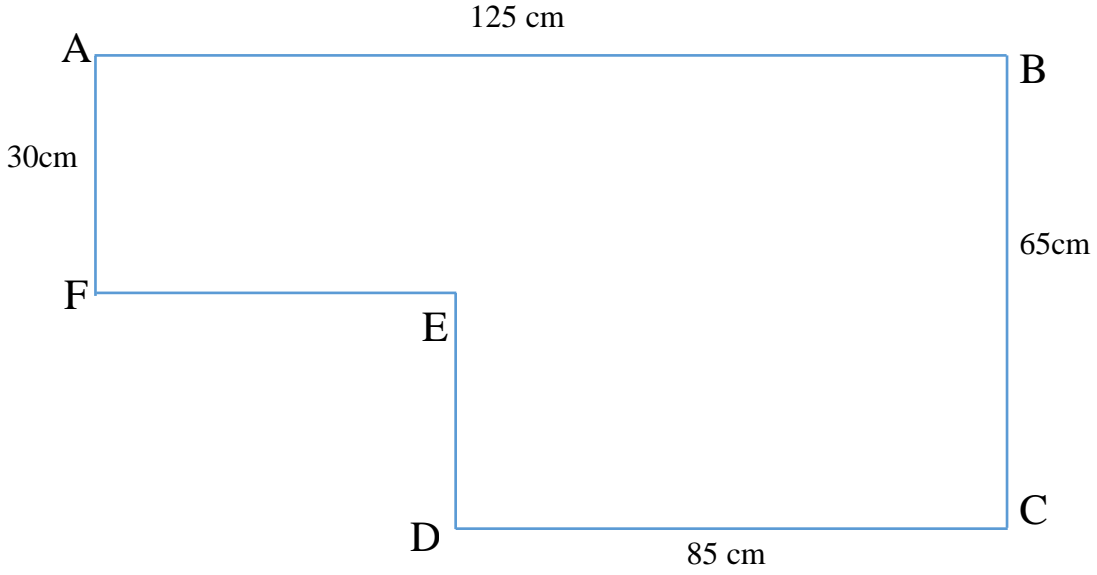

Find the perimeter of the following figure, if you know some of the sides:

_____

_____

_____

**5**

Calculate:

a) 9dm 1cm – 3dm 9cm – 2dm 7cm = _____

b) 4dm 2cm + 5m 8dm – 7m 6dm = _____

**6**

Draw a four-sided polygon that has right angles at the 2 bottom corners, an angle less than $90^0$ at the upper left corner, and an angle greater than $90^0$ in the upper right corner.

**7**

Calculate:

| | | |
|---|---|---|
| 548 + 0 = | 0 + 491 = | 864 – 0 = |
| 346 – 346 = | 0 + 0 = | 0 – 0 = |
| 111 × 0 = | 2 × 0 = | 0 × 39 = |
| 20 x 30 = | 15 x 100 = | 200 x 2 = |
| 50 x 100 = | 25 x 10 = | 40 x 10 = |

**8**

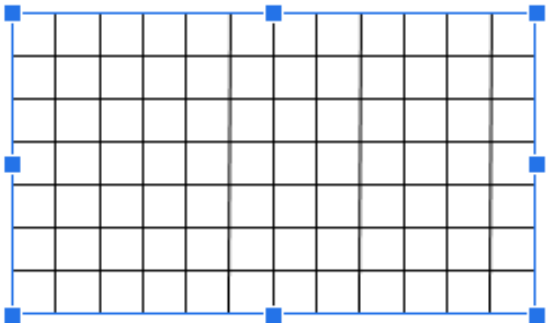

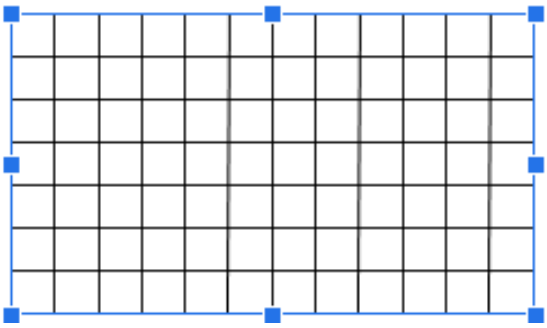

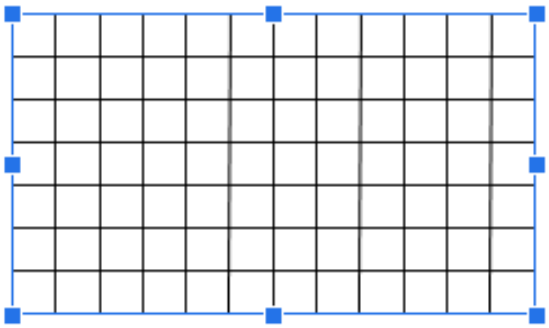

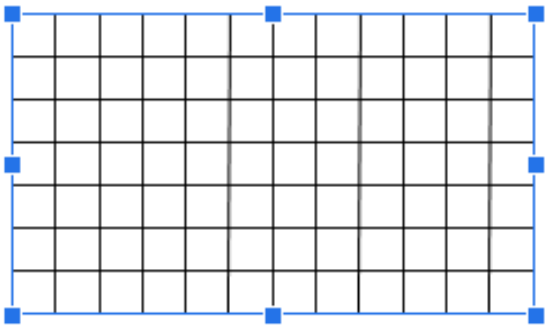

Perimeter of quadrilateral is 16 cm (assume that each cell is 1cm). Draw several different quadrilaterals with the same perimeter – 16 cm.

**Method**: Systematic counting

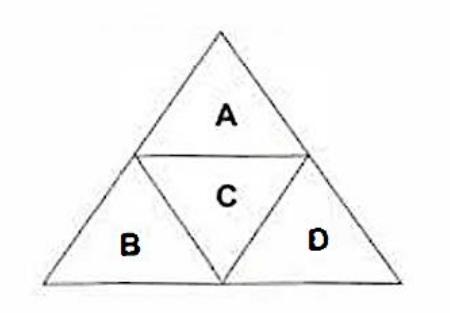

*Example: How many triangles are there in the figure below?*

Step 1. Count only triangles, which are formed by 1-unit triangle: A, B, C and D (total: 4)
Step 2. Count only triangles, which are formed by 2-unit triangles: NONE
Step 3. Count only triangles, which are formed by 3-units triangles: NONE
Step 4. Count only triangles, which are formed by 4-units triangles: A+B+C+D (total: 1)
Total: 4 + 0 + 0 + 1 = 5

**9**

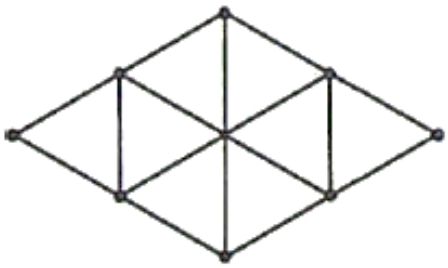

How many triangles are there in the figure below (use a systematic counting method)?

_____

**10** Use a protractor to measure in degrees each of the angles in the shapes below:

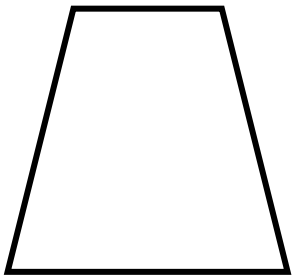

_____

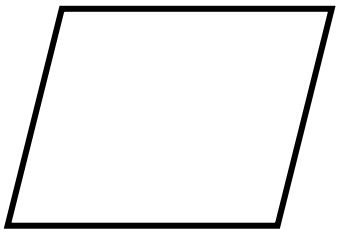

_____

**11** Cora and Cecilia each use chalk to make their own number patterns on the sidewalk. Cora puts 0 in her first box and decides that she will add 3 every time to get the next number. Cecilia puts 0 in her first box and decides that she will add 9 every time to get the next number.

Cora:

| 0 | 3 | | | | | | | | |
|---|---|---|---|---|---|---|---|---|---|

Cecilia:

| 0 | 9 | | | | | | | | |
|---|---|---|---|---|---|---|---|---|---|

a) Complete each girl's sidewalk pattern.

b) How many times greater is Cecilia's number in the 5th box be than Cora's number in the 5th box? _____

c) What about the numbers in the 8th box? _____

d) The 10th box? _____

e) What pattern do you notice in your answers for part b? Why do you think that pattern exists?

_____

f) If Cora and Cecilia kept their sidewalk patterns going, what number will be in Cora's box when Cecilia's corresponding box shows 108? _____

**12**

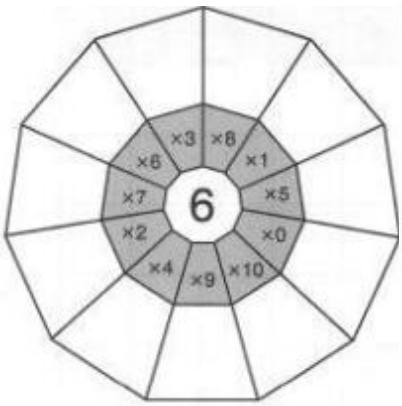

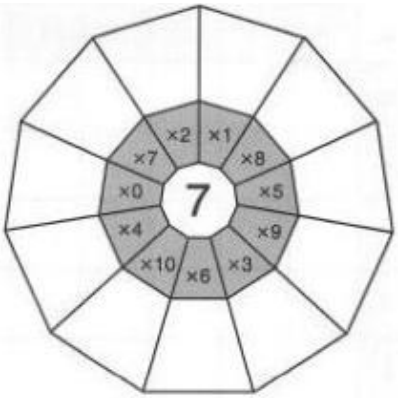

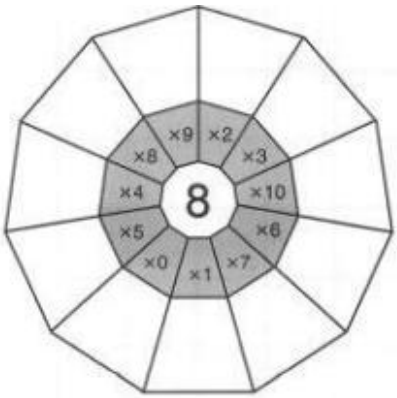

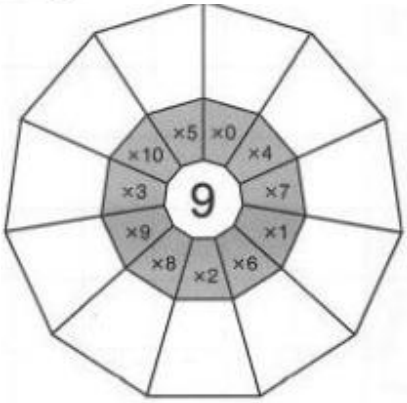

Complete the multiplication facts in the wheels below. Some answers have already been filled in.

**13** The numbers 0 through 10 each appears only once in the shaded row and once in the shaded column. Fill in all missed numbers in the table.

| × | | | | | | | | | | | |
|---|---|---|---|---|---|---|---|---|---|---|---|
| | | | 9 | | | | 0 | | | | |
| | | | | | | | | 16 | | | |
| | | 25 | | | | | | | | 30 | |
| | | | | 4 | | | | | | | 16 |
| | | | | | | | | | 100 | | |
| | 49 | | | | | | | | | | |
| | | | 0 | | | | | | | | |
| | | | | | 1 | | | | | | |
| | | | | | | | | | | | |
| | | | | 16 | | | | | | | 64 |
| | | | | | | 81 | | | | | |

**14** We know, that

$9 + 9 + 9 + 9 = 4 \times 9$ and

$4 + 4 + 4 + 4 + 4 + 4 + 4 + 4 = 8 \times 4$ and

$3 + 3 + 3 + 5 + 5 = 3 \times 3 + 5 \times 2$

Simplify:

a) $n + n + n + n + n =$

b) $a + a + a + a + b + b + b =$

c) $c + c + d + c + d + d =$

**15** We know, that $7 - 7 = 0$, $11 - 11 = 0$.

Simplify:

$n - n =$

$a - a =$

$c - d - c + d =$

**16** We know, that

$6 + 5 - 5 = 6$ and

$9 + 3 - 3 = 9$

Simplify:

$n + 5 - 5 =$

$16 + n - n =$

$a + 10 + a =$