Math 2 Homework 7

1

Find the sum using the commutative property of addition.

5 + 15 + 25 + 35 + 45+ 55 + 65+ 75 + 85 + 95 = _____

2

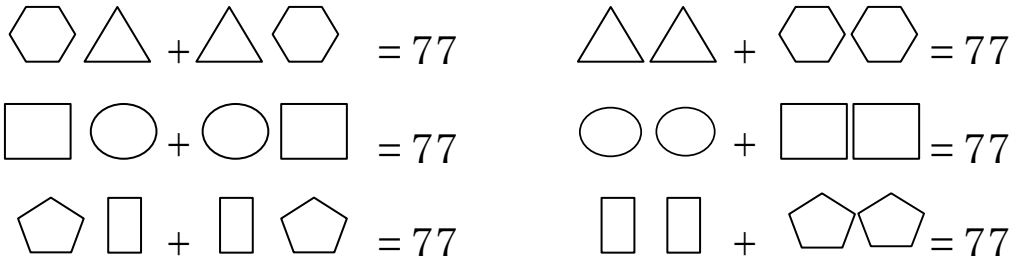

Replace shapes with numbers to get an equality in each case.

1. *Example: 34 +43 = 77*
2. _____
3. _____
4. _____
5. _____
6. _____

3

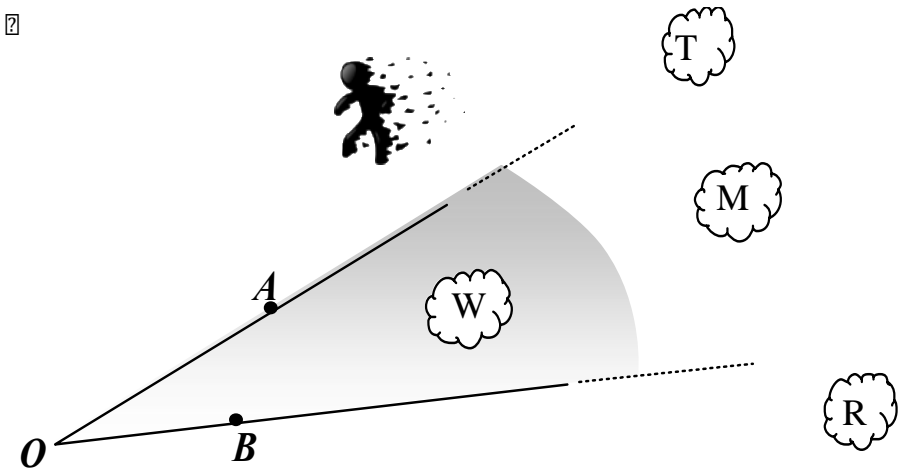

Use a ruler to draw a ray starting from a point O – the vertex of angle AOB. A ray should go through clouds W and M.

4 There are ***3*** books lying on the 1st shelf and ***6*** books lying on the 2nd one. How many books will remain on both shelves after ***4*** books are taken away?

_____ _____

5 Calculate:

34	49	70	65	72	33
+ 17	+ 31	- 17	+ 27	- 28	+ 38

Express in cm:

24dm = ____ cm

66dm = ____ cm

30dm = _____ cm

2dm 7cm = _____ cm

8dm 5cm = _____ cm

80dm 6cm = _____ cm

2m 3dm 4cm = _____ cm

4m 6dm 3cm = _____ cm

2m 7cm = _____ cm

7 Calculate using commutative property of addition:

6 + 15+ 4 = _____=_____

17 + 6 + 3 + 14=_____=_____

2 + 21+19 + 8 = _____=_____

1+ 35 +19 +5 =_____=_____

17 + 41+ 3 + 19 = _____=_____

28 + 13 + 12 + 7=_____=_____

8

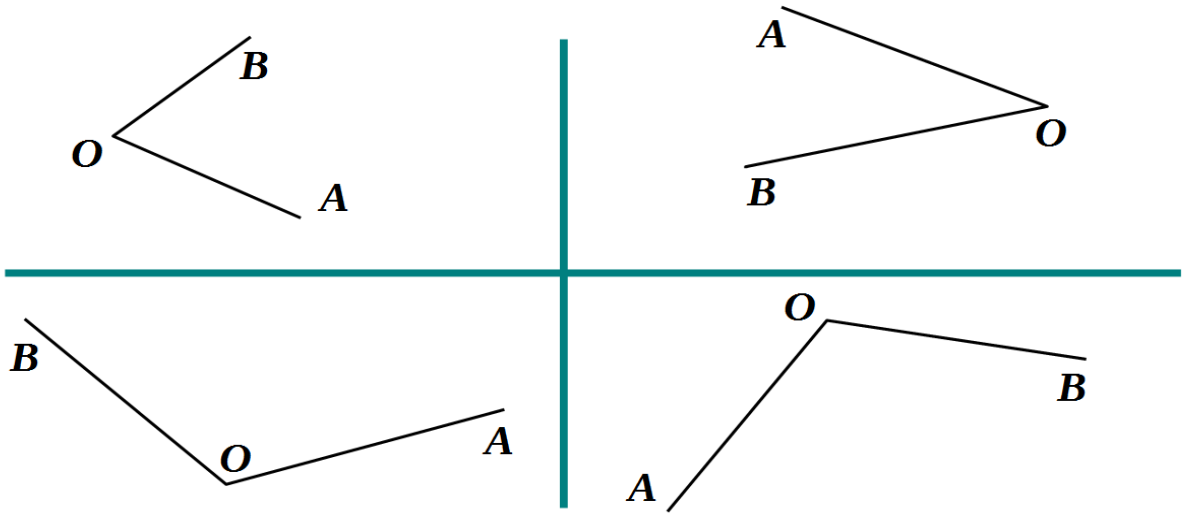

Use a ruler to draw a ray $\overrightarrow{OM}$ so that ray $\overrightarrow{OB}$ would be inside the ∠AOM:

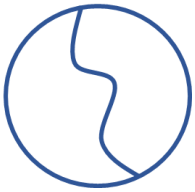

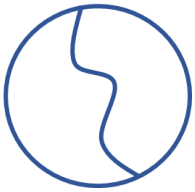

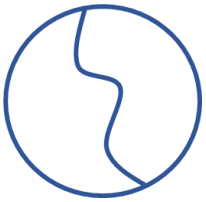

Solve for x (use the space below to add or subtract, copy your answer here). Use diagrams.

19 + x = 41	*68 – x =15*	*x – 51 = 66*
x=_____	x =_____	x =_____
x=_____	x = _____	x =_____
_____ ✔	_____ ✔	_____ ✔

		z	+	1	6	=	9	5					z	-	3	6	=	3	2					4	1	-	z	=	9	7	