Homework for Lesson № 22

1 Solve the word problems:

A. Foxy Tail needs to pack books before moving them. How many boxes are needed to pack 50 books if each box fits 6 books?

_____

B. Little Joe needs to buy concentrated canned milk. How many cans can he buy with 50 coins if one can costs 6 coins?

_____

C. A robot is packing colored pens. Each pack must have one black pen and two blue pens. How many packages will the robot make out of 26 black and 26 blue pens?

_____

D. A robot is packing colored pens. Each pack must have one black pen and two blue pens. How many packages will the robot make out of 26 black and 36 blue pens?

_____

E. A robot is packing colored pens. Each pack must have one black pen and two blue pens. Which pens out of 26 black and 46 blue pens will be left and how many of them?

_____

2 Do in your notebook and copy your answers here:

Calculate:

4401 ÷ 9= _____ 51300 × 540 = _____ 13500 ÷ 30 = _____

Solve the equations:

$8\boldsymbol{x} + 43 = 307$ $3290 - 4800 : \boldsymbol{x} = 2890$ $(2\boldsymbol{x} + 4) + 74 = 254$

$\boldsymbol{x}$ = _____ $\boldsymbol{x}$ = _____ $\boldsymbol{x}$ = _____

3 Calculate:

4 cm + 1 cm = 1 m + 12 m = $\frac{2}{11} + \frac{1}{11} =$ $\frac{3}{p} + \frac{2}{p} =$

3 cm × 5 = 2 m × 7 = $\frac{1}{11} \times 4 =$ $\frac{1}{n} \times 9 =$

$\frac{1}{7} + \frac{2}{7} =$ 2 kg + 3 kg = $\frac{1}{q} \times 12 =$ $\frac{1}{7} \times 5 =$

4 Compare:

$\frac{1}{5}$ ☐ $\frac{1}{3}$ $\frac{1}{4}$ ☐ $\frac{1}{3}$ $\frac{1}{6}$ ☐ $\frac{1}{11}$ $\frac{1}{9}$ ☐ $\frac{1}{7}$ $\frac{1}{x}$ ☐ $\frac{1}{x+1}$

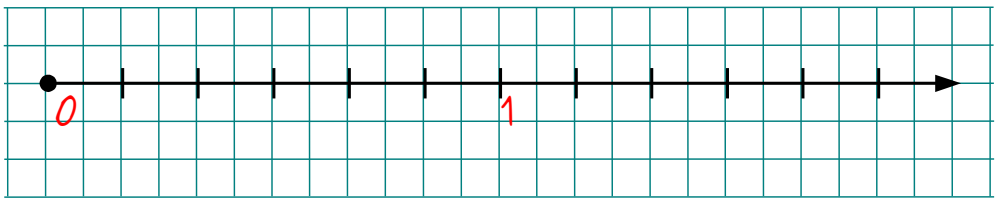

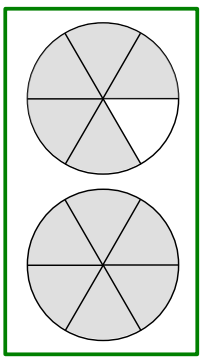

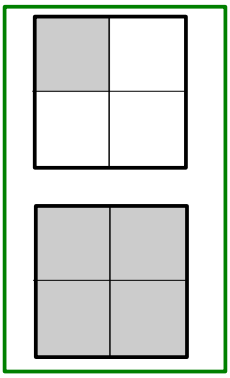

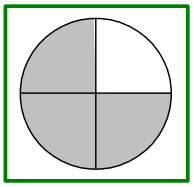

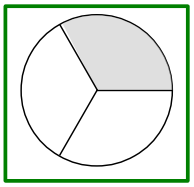

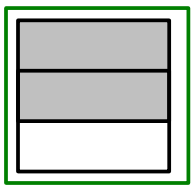

Mark on the number line the fractions from the drawings.

5

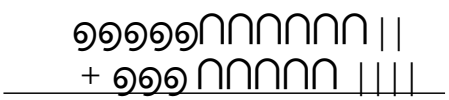

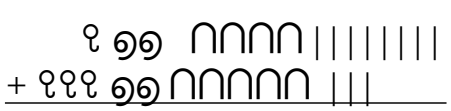

Calculate with regrouping using Egyptian symbols:

Number	Symbol	Description
1		Vertical stroke
10		Heel bone
100		Scroll
1000		Lotus flower
10,000		Pointing finger
100,000		Fish
1,000,000		Kneeling person

6

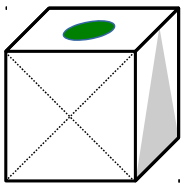

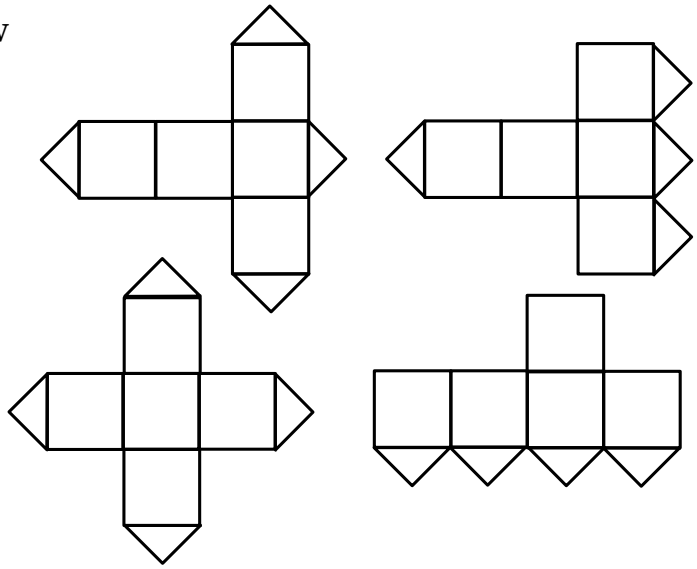

One of the faces of the cube shown below was cut along the dashed lines.

A. Cross out the impossible net.

B. On the rest draw possible locations of the drawings on the other two faces.

7

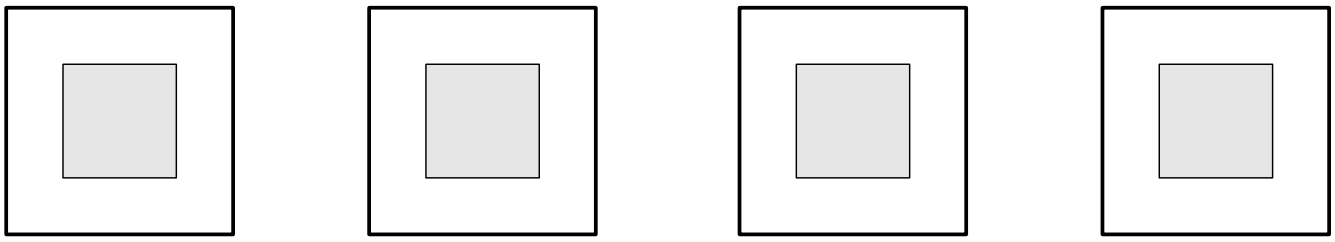

Divide each square into 4 identical parts in four different ways.

8 Write the programs to calculate the expressions; write down the transformed expression resulting after each step:

$12\boldsymbol{x} - 15\boldsymbol{y}$

1. 12 × x ① – 15y
2. _____ _____
3. _____ _____

$\boldsymbol{y} : (3\boldsymbol{x} + 6)$

1. _____ _____
2. _____ _____
3. _____ _____

9

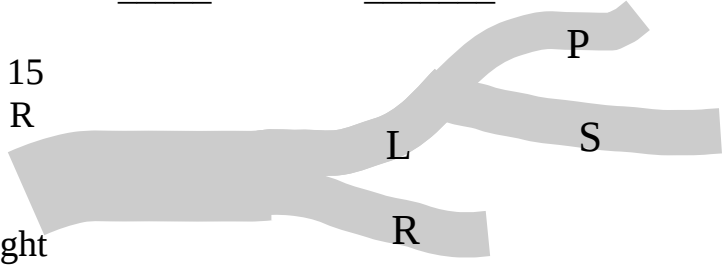

40 men and 20 women entered road A. 15 men and 10 women turned right into the road R and the rest turned into the road L. Out of the people who turned left 5 men and 5 women turned right into the road P. The rest turned right into the road S. How many people in total turned into the road S?

10

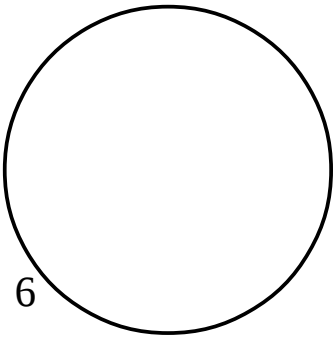

A group of children is standing in a circle playing a game. Each child has a number round the circle. A child with number 6 stands right across a child with number 13. Which number has a child right across the child with number one?

11 During a crazy weekend of paint ball, four our friends were having great fun. The paint came in blue, green, yellow and red. Coincidentally, the four friends had T-shirts in those same colors. Jake the Mouse used blue paint balls. The person in the green T-shirt used yellow paint balls. Little Joe was not wearing a red T-shirt. Pop Eye used green paint balls and wore a blue T-shirt. Foxy Tail was the only person who used paint which was the same color as his T-shirt. Can you tell which color paint they each used and the color of their respective T-shirts?

T \ P	B	G	Y	R
B		PY		
G				

12 Use a compass and a straight edge to plot straight line $\boldsymbol{k} \perp \boldsymbol{AB}$. Record your algorithm:

1. _____
2. _____
3. _____
4. _____
5. _____
6. _____

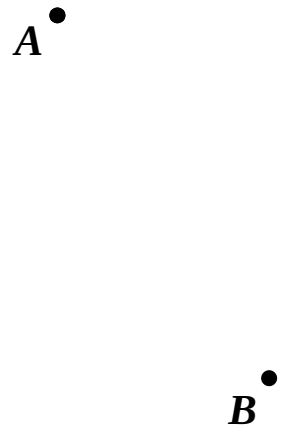

13

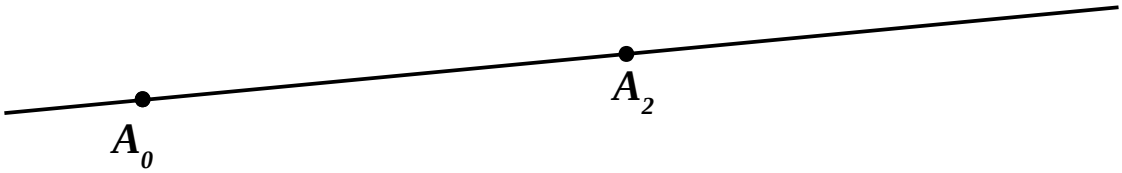

A bug is moving along a straight line. It started moving from the position $\boldsymbol{A_0}$ and in 2 minutes went into position $\boldsymbol{A_2}$. Using a compass and a straight edge find …

A. … the position of the bug after the first minute (point $\boldsymbol{A_1}$).

B. … the position of the bug after 3 minutes (point $\boldsymbol{A_3}$).

14

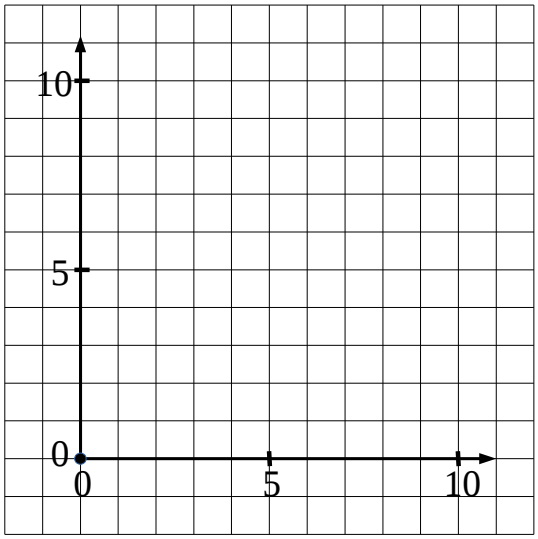

There are four points on a plain: $\boldsymbol{A}(2, 0)$, $\boldsymbol{B}(4, 9)$, $\boldsymbol{C}(10, 10)$, $\boldsymbol{D}(8, 1)$. Use a straight edge to plot straight lines $\boldsymbol{AC}$ and $\boldsymbol{BD}$ and to find the coordinates of point $\boldsymbol{E} = \boldsymbol{AC} \cap \boldsymbol{BD}$. Label point $\boldsymbol{E}$ and its coordinates on the plot.