First Name: _____ Last Name: _____

Problem 1.

2 + 0 + 0 + 8 = ?

Answer:

Problem 2.

In which picture are there 2 more cats than dogs?

A)

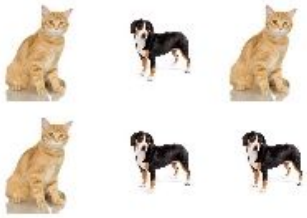

B)

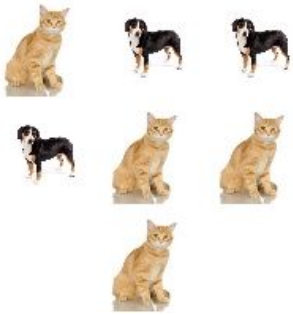

C)

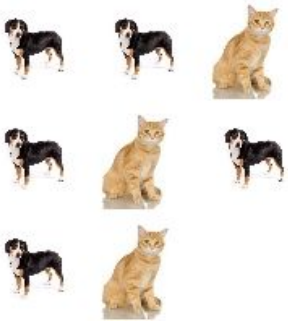

D)

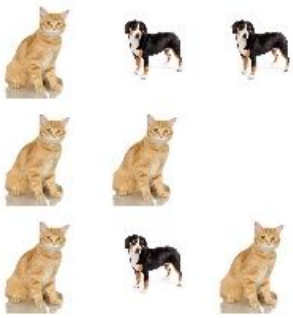

Problem 3.

Ann's birthday was on a Thursday, and her friend Eva's birthday was 8 days later. What day of the week was Eva's birthday on?

Answer:

Problem 4.

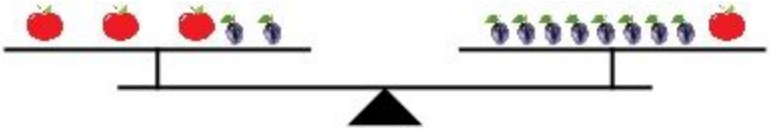

How many plums weigh as much as one apple (see the picture below)?

Answer:

Problem 5.

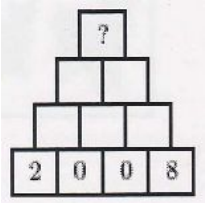

In each square, we will write the sum of the numbers of the two squares under it which touch it. What number needs to be written in the square with the question mark?

Answer:

Problem 6.

Which of the figures below cannot be cut out from this 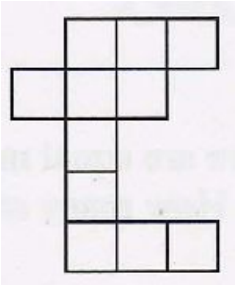 figure: ?

A) 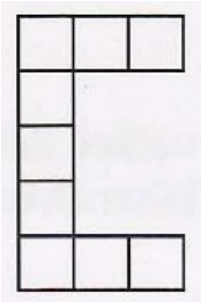

B) 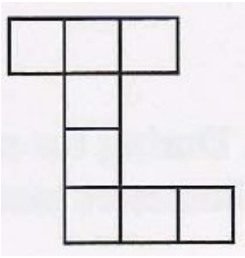

C) 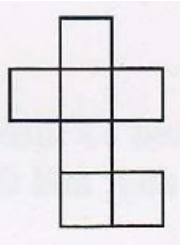

D) 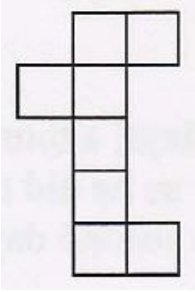

Source: 2008_Kangaroo_Level_1_2.pdf

1 - 1: 3 points

2 - 2: 3 points

3 - 4: 4 points

4 - 10 : 5 points

Max: 15 points

5 - 8

6 - 12