Homework 27

1. ***Solve equations:***

$x + 209 = 507$

x = _____

x = _____

Check: _____

$905 - x = 459$

x = _____

x = _____

_____

$x - 307 = 428$

x = _____

x = _____

_____

2. ***Write an expression for each problem.***

There are ***m*** fish in an aquarium, and then ***k*** more fish were added. How many fish are in the aquarium? _____

There are ***d*** fish in the aquarium and we remove ***p*** fish from the aquarium. How many fish are in the aquarium? _____

There are ***f*** fish in the first aquarium and ***j*** fish in the second aquarium. How many more fish are in the first aquarium than in the second one? _____

There are ***n*** fish in the first aquarium and ***t*** fish in the second aquarium. We remove ***b*** fish from the first aquarium. How many fish are in both aquariums? _____

3. ***Mark the order of operations and find the result:***

$23 + (9 - 7) =$ _____

$13 - 3 + 9 =$ _____

$20 - (3 + 2 - 1) =$ _____

$27 - (4 + 3) - 1 - (10 + 5) =$ _____

$60 - (4 + 7) + 4 - (10 - 8) =$

4. ***Open up the parentheses:***

59 + (k + 21) =

100 – (p + 14) =

a + (6 + b) =

52 – (s + 50) =

56 + (g - 10) =

52 – (h - 7) =

5. ***Convert the following measurements.***

1 m 2 dm 7 cm = _____ cm

270 dm = ____ m

3 m 7 cm = _____ cm

507 cm = ____ m ____ cm

40 m = _____ dm

29 cm = ___ dm ___ cm

314 cm = ____ dm ____ cm

30 dm = _____ m

5 m 4 dm = _____ cm

6.

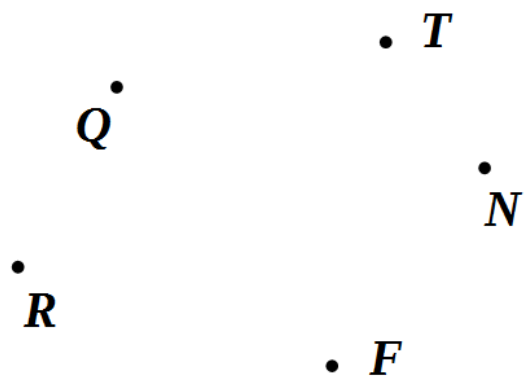

Use a ruler.

- Plot straight line (***NQ***).
- Plot ray [***RT***).
- Label the intersection **M**.
- Plot segment [**MF**].

Make a right-angle template.
Using the template compare the following angles. Mark with YES the ones that are larger than the right angle.

_____∠**RMF**

_____∠**QMF**

_____∠**FMT**

_____∠**TMN**

7. ***Compare:***

28 – 5 ☐ 28 – (5 + 1)

28 + 5 ☐ 28 + (5 + 1)

28 – 5 ☐ 28 – (5 – 2)

28 + 5 ☐ 28 + (5 – 1)

28 – 5 ☐ 28 – (5 + a)

28 + 5 ☐ 28 + (5 + a)

28 – 5 ☐ 28 – (5 – b)

28 + 5 ☐ 28 + (5 – b)

8. ***Perform the actions according to the algorithms in the drawing below. Which of these algorithms is linear and which is branching***

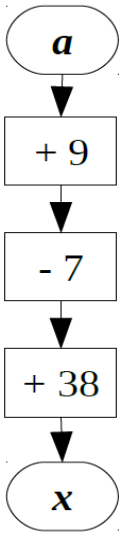

a	5	14	20
x			

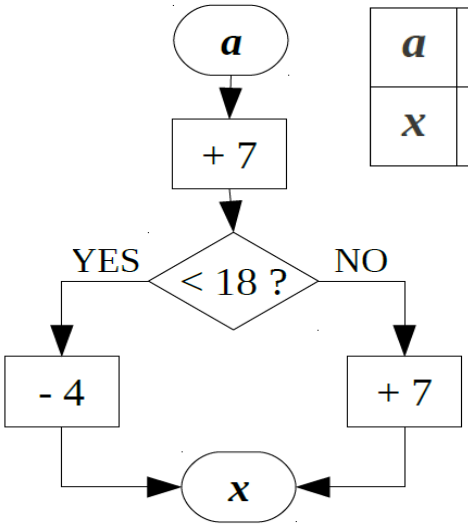

a	5	14	20
x			

9.

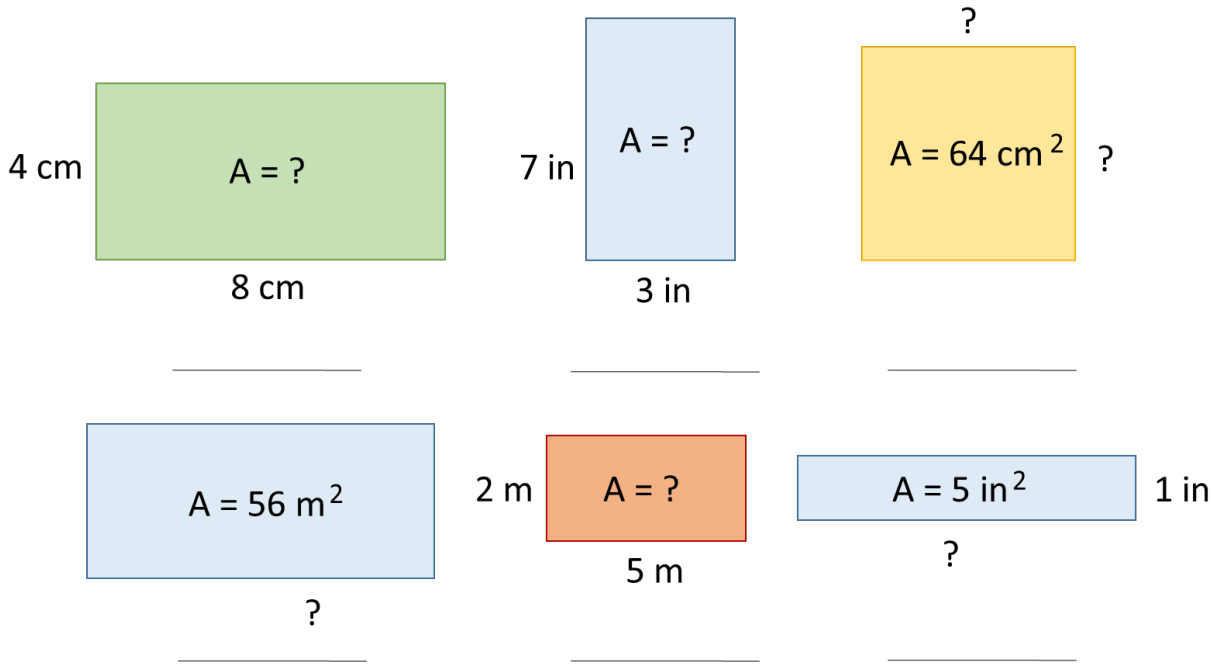

Find 1) perimeter and 2) area or side of the rectangle.

10. ***Compare:***

6×2 ☐ $6 : 2$	$c \times 2 + c$ ☐ $c \times 3$	5×2 ☐ $5 + 2$
7×3 ☐ $6 + 6 + 6$	$y \times 4 + y \times 2$ ☐ $y \times 5$	$q \times 2$ ☐ $q : 2$
$6 : 3$ ☐ $6 : 2$	$24 : 6$ ☐ $24 : 4$	$t : 2$ ☐ $t : 3$

11. ***For each multiplication fact, write also a division fact.***

a. 7 × 2 = _____ _____ ÷ 2 = _____	**b.** 12 × 2 = _____ _____ ÷ 2 = _____	**c.** 8 × 5 = _____ _____ ÷ 5 = _____
d. 6 × 7 = _____ _____ ÷ ____ = _____	**e.** 7 × 7 = _____ _____ ÷ ____ = _____	**f.** 11 × 3 = _____ _____ ÷ ____ = _____
g. 9 × 8 = _____ _____ ÷ ____ = _____	**h.** 1 × 5 = _____ _____ ÷ ____ = _____	**i.** 7 × 9 = _____ _____ ÷ ____ = _____

12. ***Color the circles that represent different groups***

A.

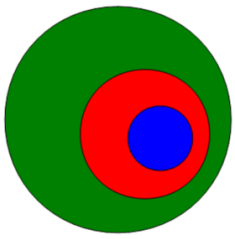

○ – Buses

○ – Cars

○ – School Buses

B.

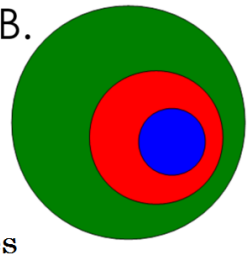

○ – Children

○ – People

○ – Girls

12.

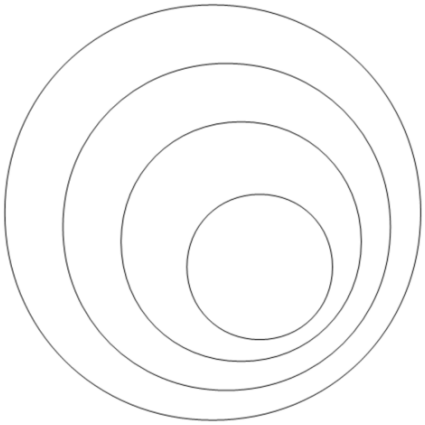

Color the circles using the table:

Sets of	
	- Predators
	- Tigers
	- Bengal tigers
	- Animals

13.

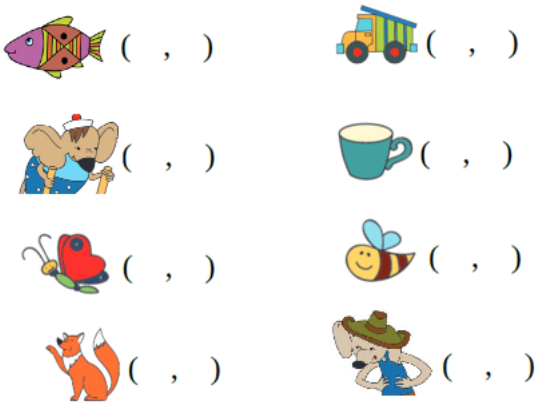

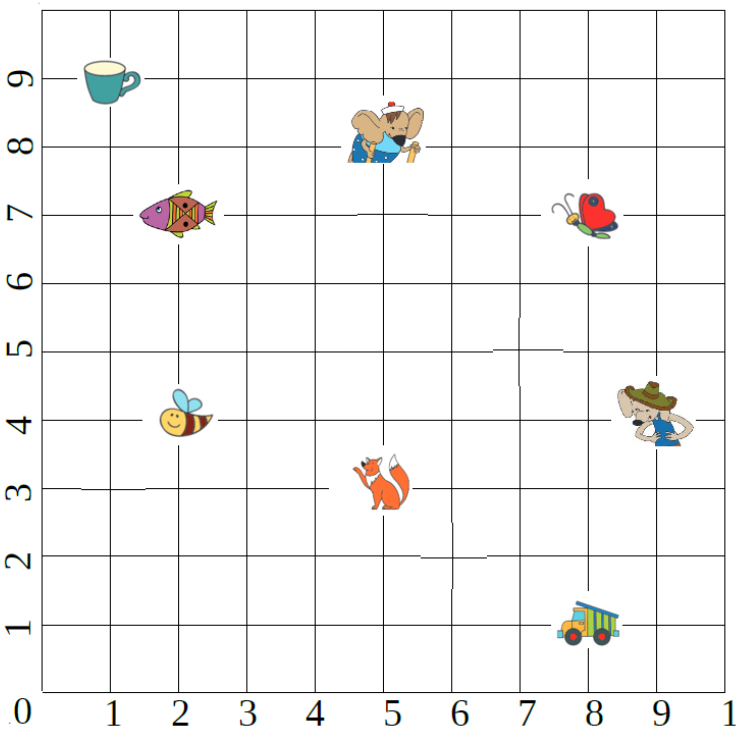

Find coordinates of the objects.

(,)

(,)

(,)

(,)

(,)

(,)

(,)

(,)

14.

Look at the front and top view drawings. Match it with a 3D object.

Front View	Top View
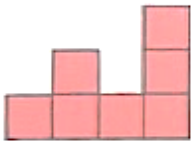	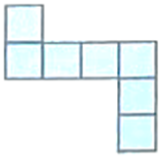

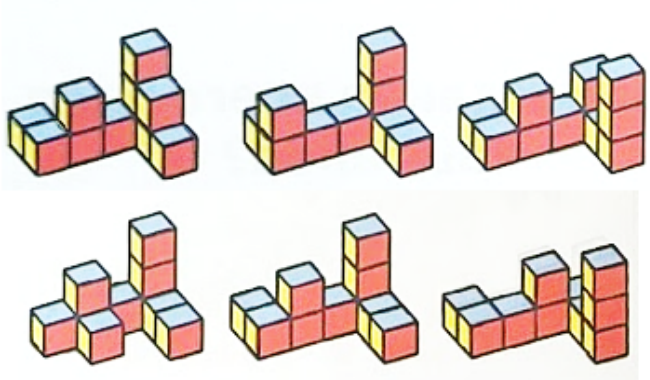