Lesson 21. Classwork

NEW MATERIAL

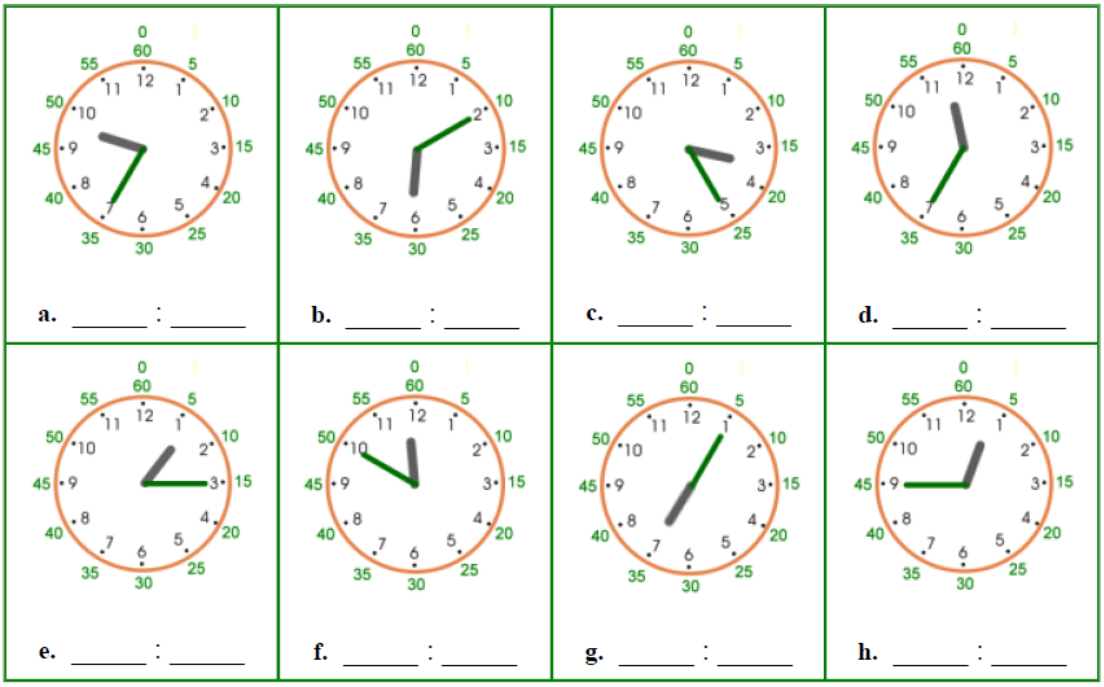

Tell the time on each clock:

1. Solve problems. Use a number line to illustrate it.

a)

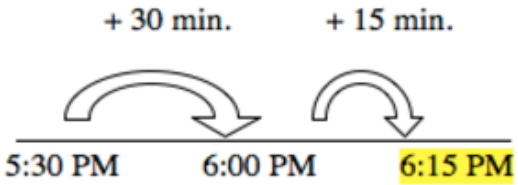

It usually takes Kristina 45 minutes to do her homework. If she starts her homework at 5:30 PM, what time will she finish?

b) One day Kristina started her homework at 6:45 PM and finished her homework at 7:20 PM. How long did Kristina spend on her homework?

c) Another day, Kristina finished her homework at 5:05 PM after spending 40 minutes on her homework. What time did Kristina start her homework?

Dividing a number by one and by itself.

When any number is divided by 1, the quotient is the number itself.

(a) $7 \div 1 = 7$

(b) $53 \div 1 = 53$

$$\mathbf{a \div 1 = a}$$

When a number (except 0) is divided by itself, the quotient is 1.

(a) $7 \div 7 = 1$

(b) $53 \div 53 = 1$

$$\mathbf{a \div a = 1}$$

2. Calculate:

$7 \times 1 =$ ___	$7 \div 7 =$ ___	$5 \times 1 =$ ___	$5 \div 5 =$ ___
$9 \times 1 =$ ___	$9 \div 9 =$ ___	$a \times 1 =$ ___	$a : a =$ ___

$7 \times 1 =$ ___	$7 \div 1 =$ ___	$5 \times 1 =$ ___	$5 \div 1 =$ ___
$9 \times 1 =$ ___	$9 \div 1 =$ ___	$a \times 1 =$ ___	$a : 1 =$ ___

3. Solve the equations:

$x \div 9 = 1$	$5 \div y = 5$	$q \times 1 = 9$	$p \div 7 = 1$
$x =$ ____	$y =$ ____	$q =$ ____	$p =$ ____

4. a) Without calculations, write all expressions in the descending order (from the largest to smallest):

2×17, 17×4, 17×7, 8×17, 17×5, 3×17, 17×1

_____

b) Without calculations, write all expressions in ascending order (from the smallest to largest):

$30 \div 1$, $30 \div 5$, $30 \div 3$, $30 \div 10$, $30 \div 6$, $30 \div 2$, $30 \div 30$

_____

5.

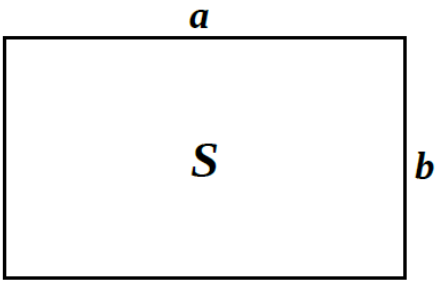

Write all possible equalities below

☐ × ☐ = ☐ ☐ × ☐ = ☐

☐ : ☐ = ☐ ☐ : ☐ = ☐

☐ : ☐ = ☐ ☐ : ☐ = ☐

$a \times b = S$

☐ × ☐ = ☐

S : ☐ = ☐

☐ : ☐ = ☐

Area of compound shapes.

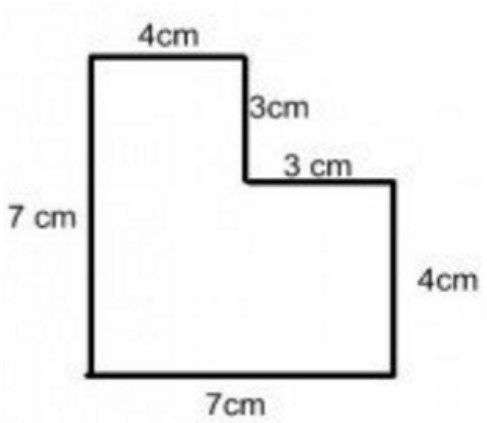

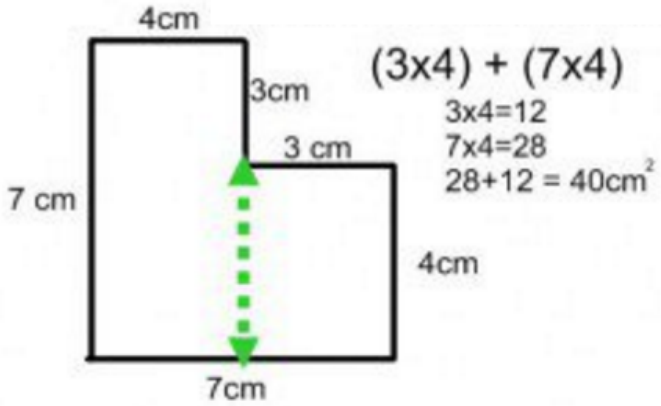

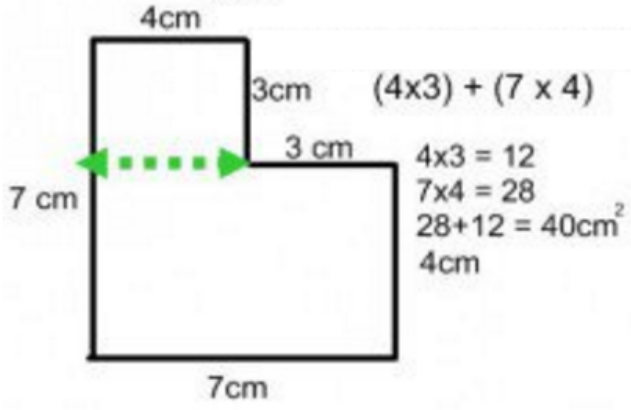

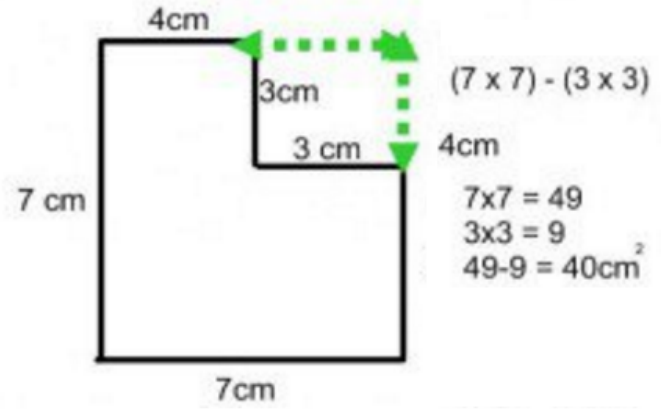

REVIEW

6.

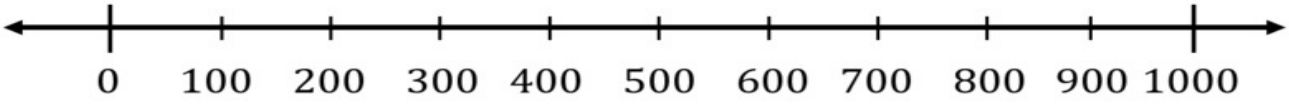

a) Plot the following numbers on the number line: 450, 980, 630, 125, 220, 360, 800

Choose different pairs of numbers from those you plotted on the number line to a

comparison correct. make

_____ > _____

_____ > _____

_____ > _____

_____ < _____

_____ < _____

_____ < _____

b)

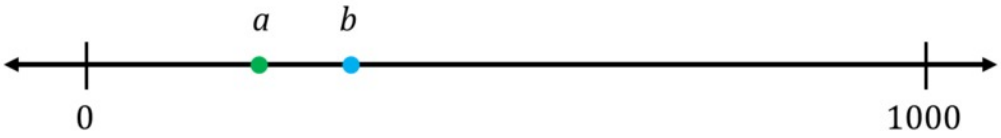

Is the number *a* greater or less than the number *b* ?

How do you know?

7. Compare if possible using >, <, or =.

6×2 ☐ $6 \div 2$	$c \times 2 + c$ ☐ $c \times 3$	5×2 ☐ $5 + 2$
7×3 ☐ $6 + 6 + 6$	$y \times 4 + y \times 2$ ☐ $y \times 5$	$q \times 2$ ☐ $q \div 2$
$6 \div 3$ ☐ $6 \div 2$	$24 \div 6$ ☐ $24 \div 4$	$t \div 2$ ☐ $t \div 3$

8.

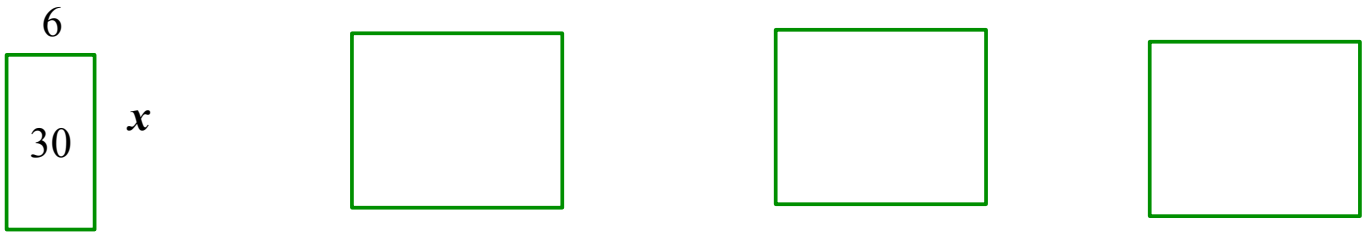

Use the rectangles to visualize each problem, construct equations and to solve them:

$x \times 6 = 30$	$42 \div y = 7$	$9 \times z = 72$	$t \div 6 = 8$
_____	_____	_____	_____
_____	_____	_____	_____
_____	_____	_____	_____

Did you know …

Ever since man first noticed the regular movement of the Sun and the stars, we have wondered about the passage of time. Prehistoric people first recorded the phases of the Moon some 30,000 years ago, and recording time has been a way by which humanity has observed the heavens and represented the progress of civilization.

First Clocks

Candle Clocks

Marked candles were used for telling the time in China from the sixth century CE.

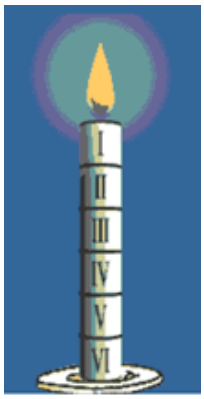

A candle marked for use as a timer

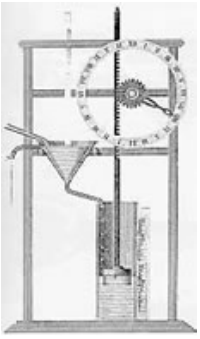

Water Clocks

The water clock, or clepsydra, appears to have been invented about 1,500 BCE and was a device, which relied on the steady flow of water from or into a container.