Math 0

Homework 16

Problem 1

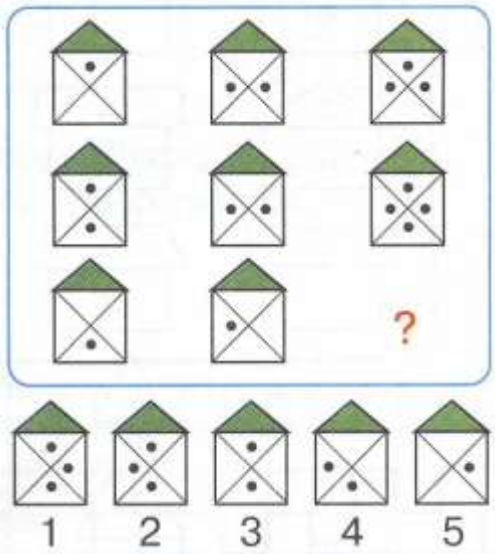

What is missing in the empty box? Connect.

Problem 2

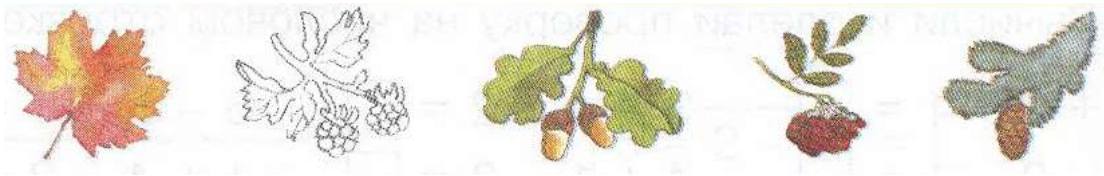

Cross out what does not belong. Explain why.

Problem 3

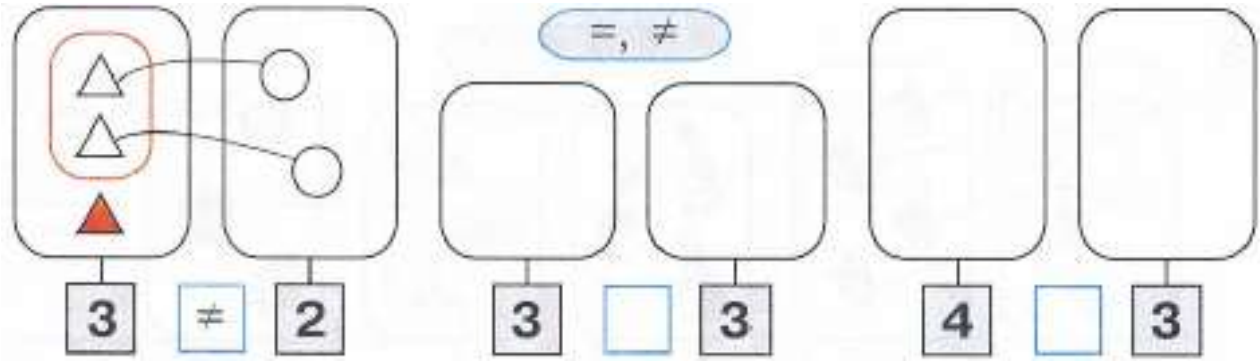

Look at the example. Create and draw new groups according to the giving setting. Compare.

Problem 4

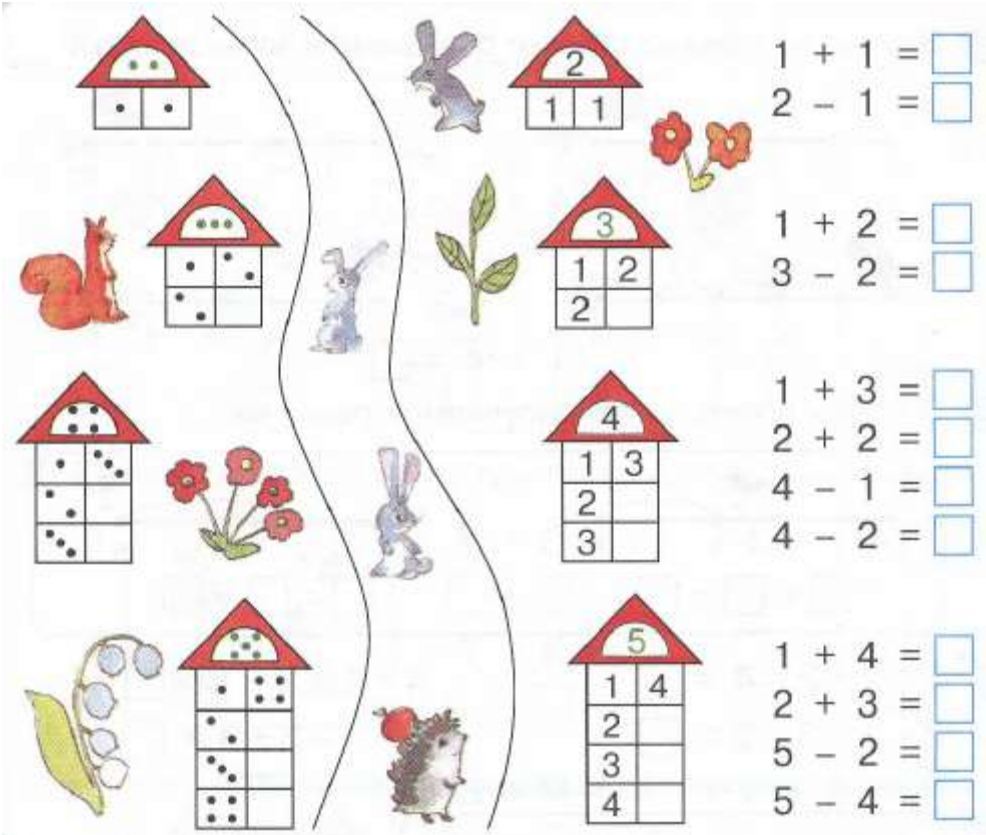

Draw the missing dots and write the missing digits inside the houses in such a way that the sum of the numbers in each row would be the same as the number on the roof. Solve the problems.

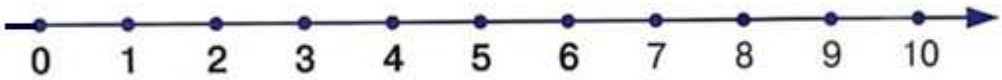

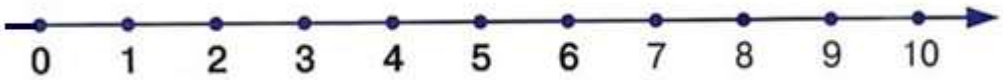

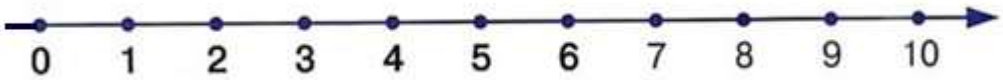

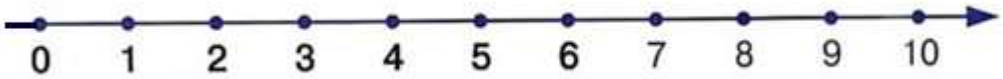

Add or subtract using the number line.

2 + 2 + 1 = ☐	3 – 1 + 2 = ☐	5 – 3 + 1 = ☐
5 – 2 – 1 = ☐	4 + 1 – 3 = ☐	1 + 4 – 2 = ☐
3 + 2 – 4 = ☐	2 – 1 + 4 = ☐	1 + 3 + 1 = ☐

Problem 5

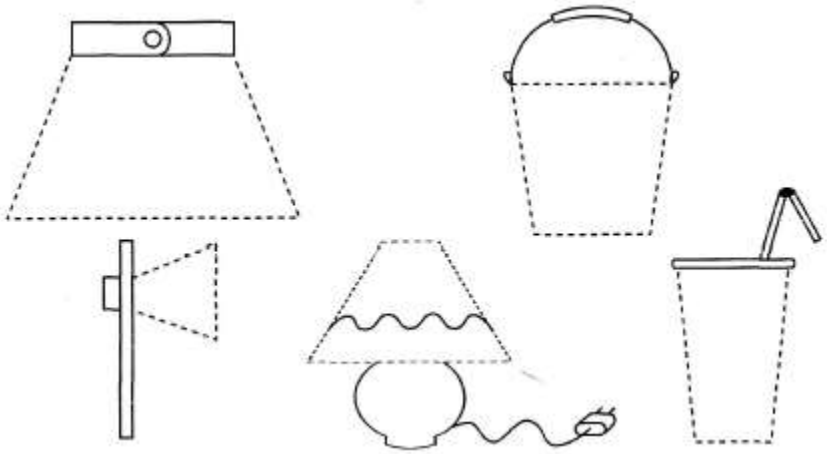

A trapezoid is a 4-sided flat shape (quadrilateral) with one pair of sides that are parallel and the other pair of sides are not parallel**.** Trace the trapezoids.

What shape does not belong in each row and why?

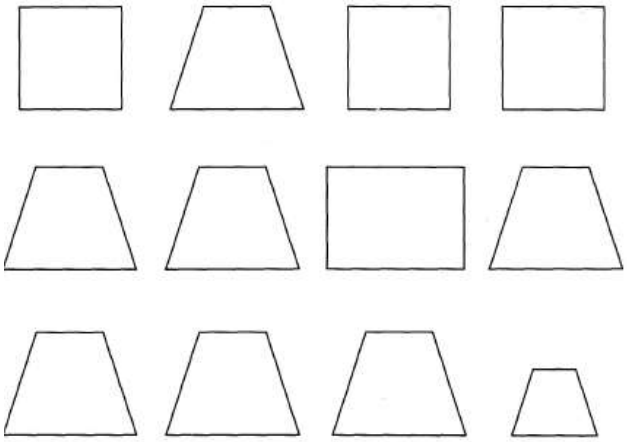

Trace and count the number of trapezoids.

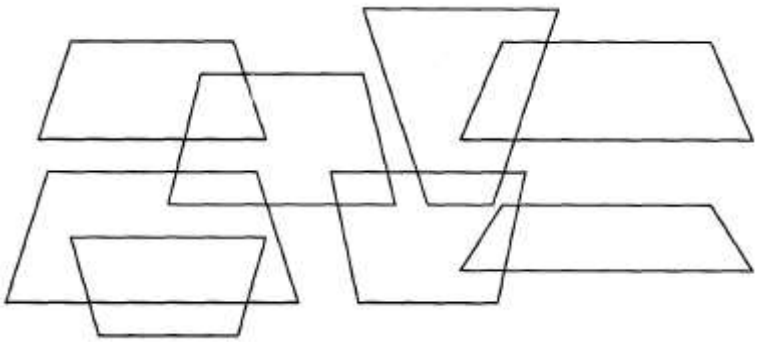

Problem 6

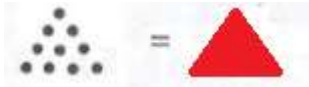

Complete the table below according to the rule.

15		11		14		17		16	

Add or subtract.

12 + 7 = ☐	10 + 8 = ☐	11 + 0 = ☐
3 + 13 = ☐	2 + 10 = ☐	0 + 19 = ☐
16 − 4 = ☐	19 − 10 = ☐	16 − 0 = ☐
17 − 15 = ☐	14 − 4 = ☐	12 − 12 = ☐

Problem 7

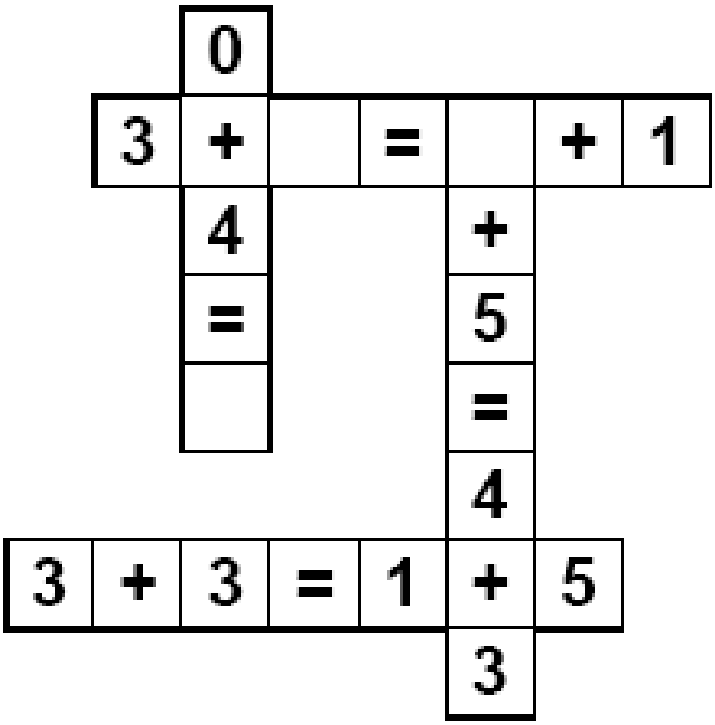

Solve the puzzle.

Problem 8

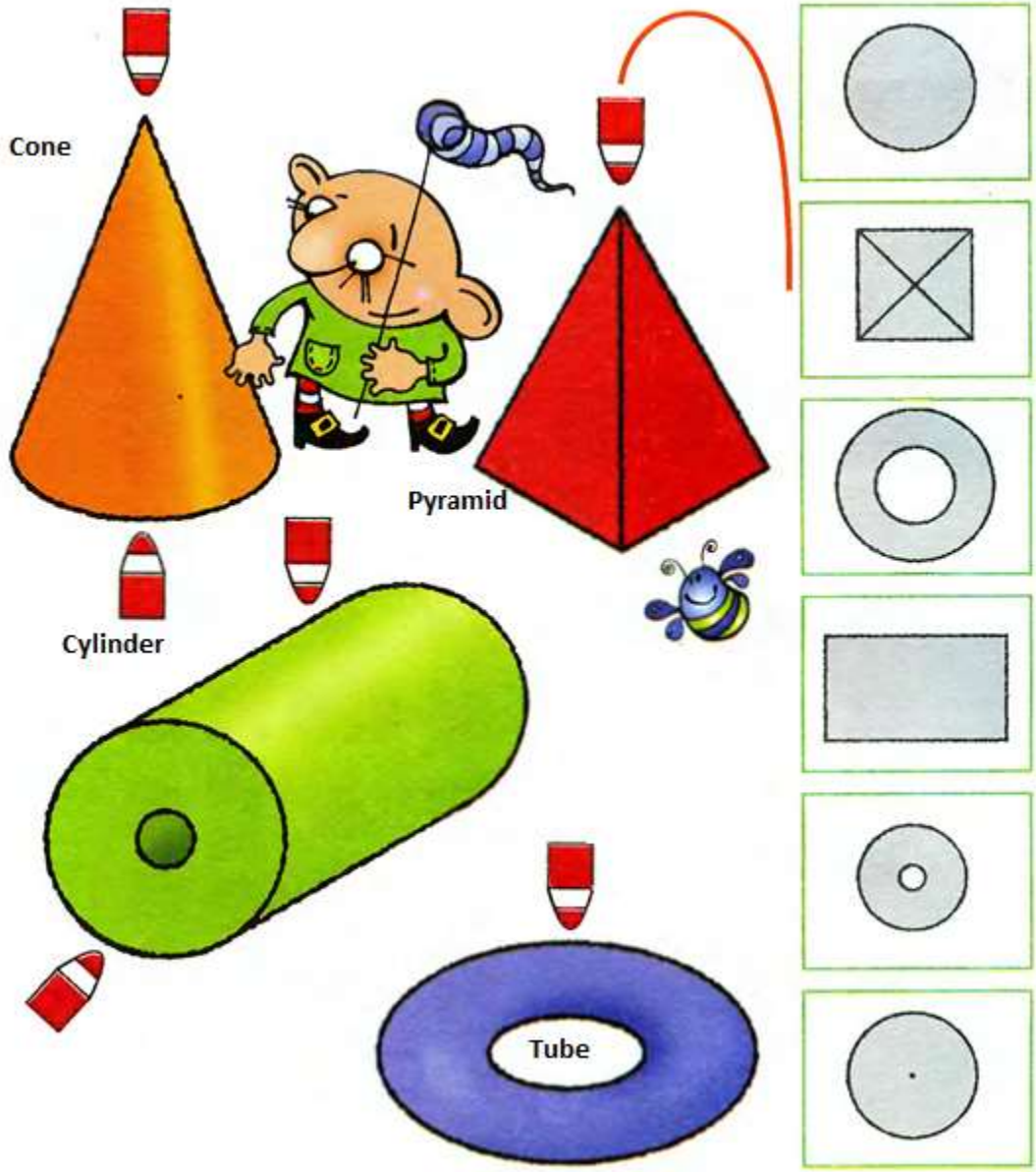

How do these shapes look like from the red pencil point of view? What are their projections (photo)?
Connect each shape with the correct projection.

Torus - a round 3-D shape with a hole in the middle, like a tube or a doughnut.