Math Enrichment 4-5

Homework 26

Problem 1

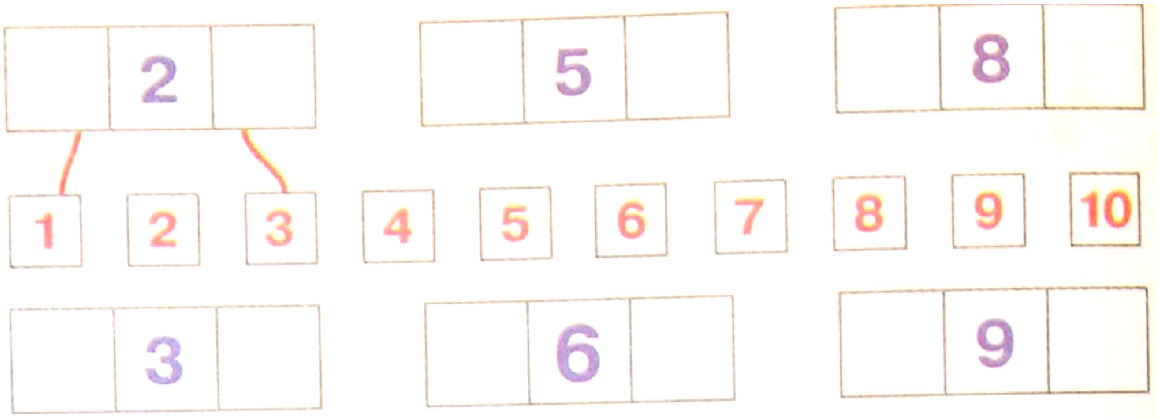

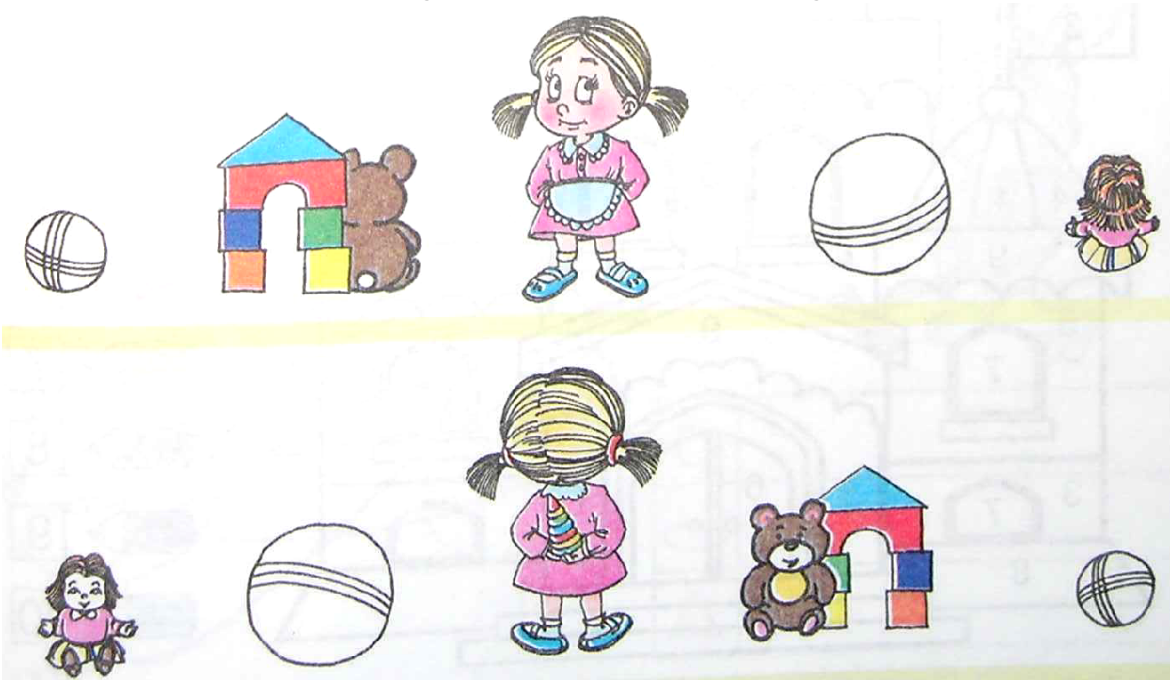

What needs to be put in the empty boxes? Draw lines.

Compare the pictures. What do you notice? What is to the left of the bear and what is to the right? What is to the left of the girl and what is to the right? Color the ball that is to the left of the bear green and the one to the right red.

Problem 2

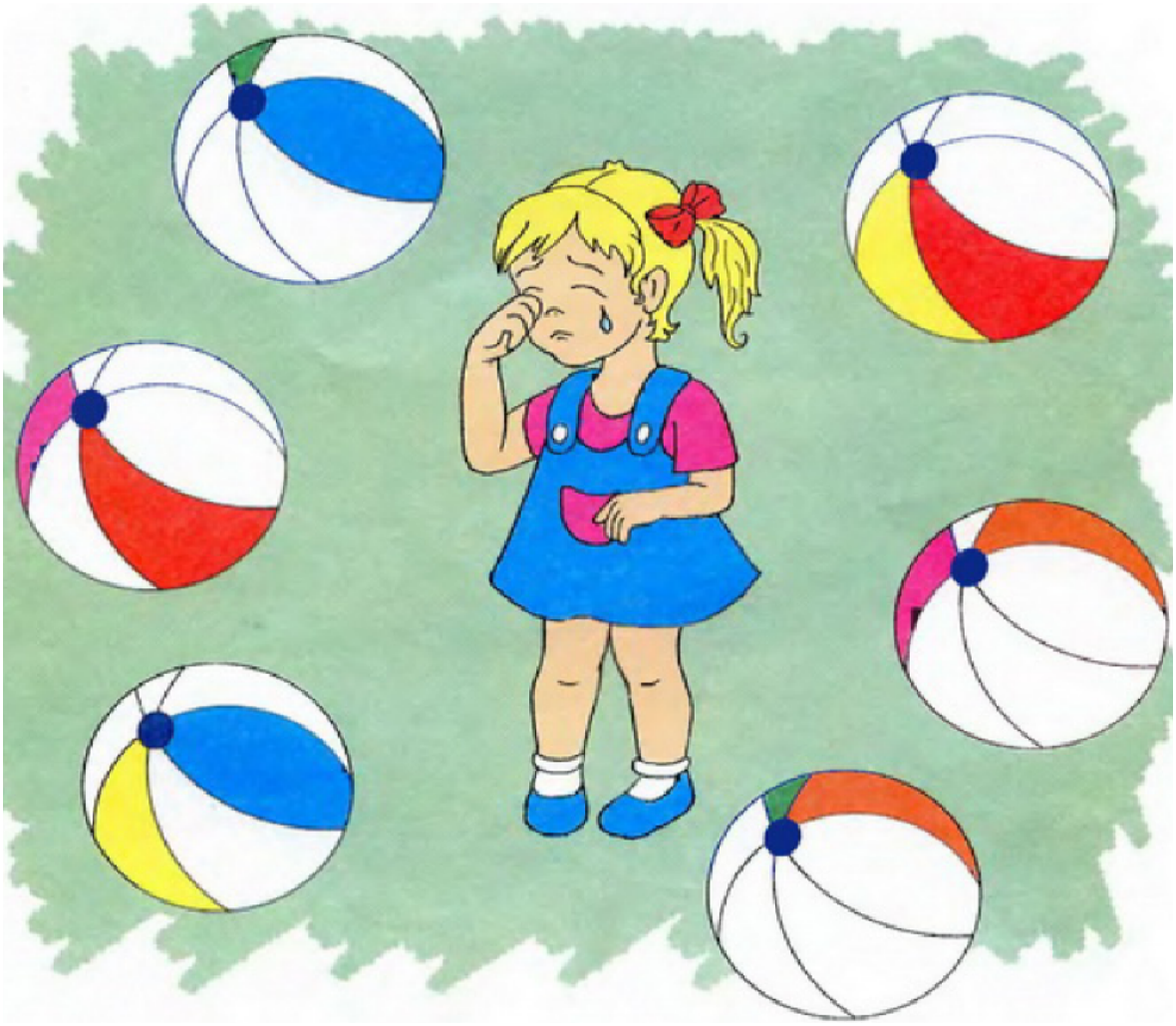

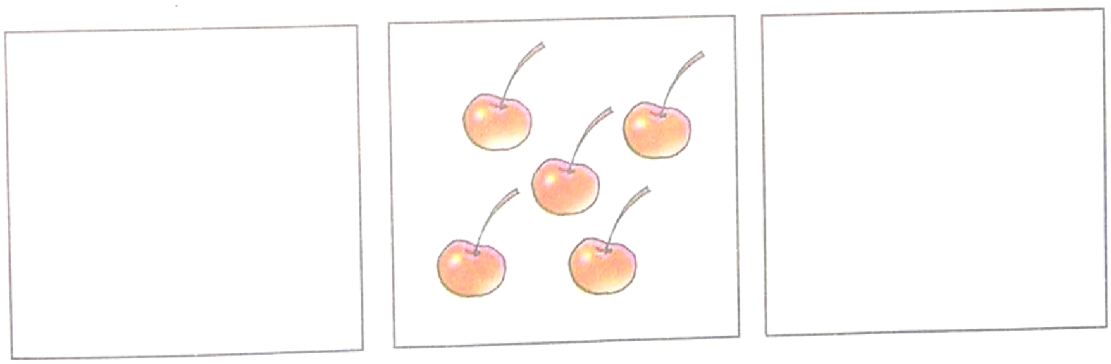

Our Tanya is crying because she dropped her ball into the lake.
The colors washed off the ball. Color the ball.

Draw the cherries so that on the left there is one less cherry than the cherries in the middle and so that there was one more on the right.

Problem 3

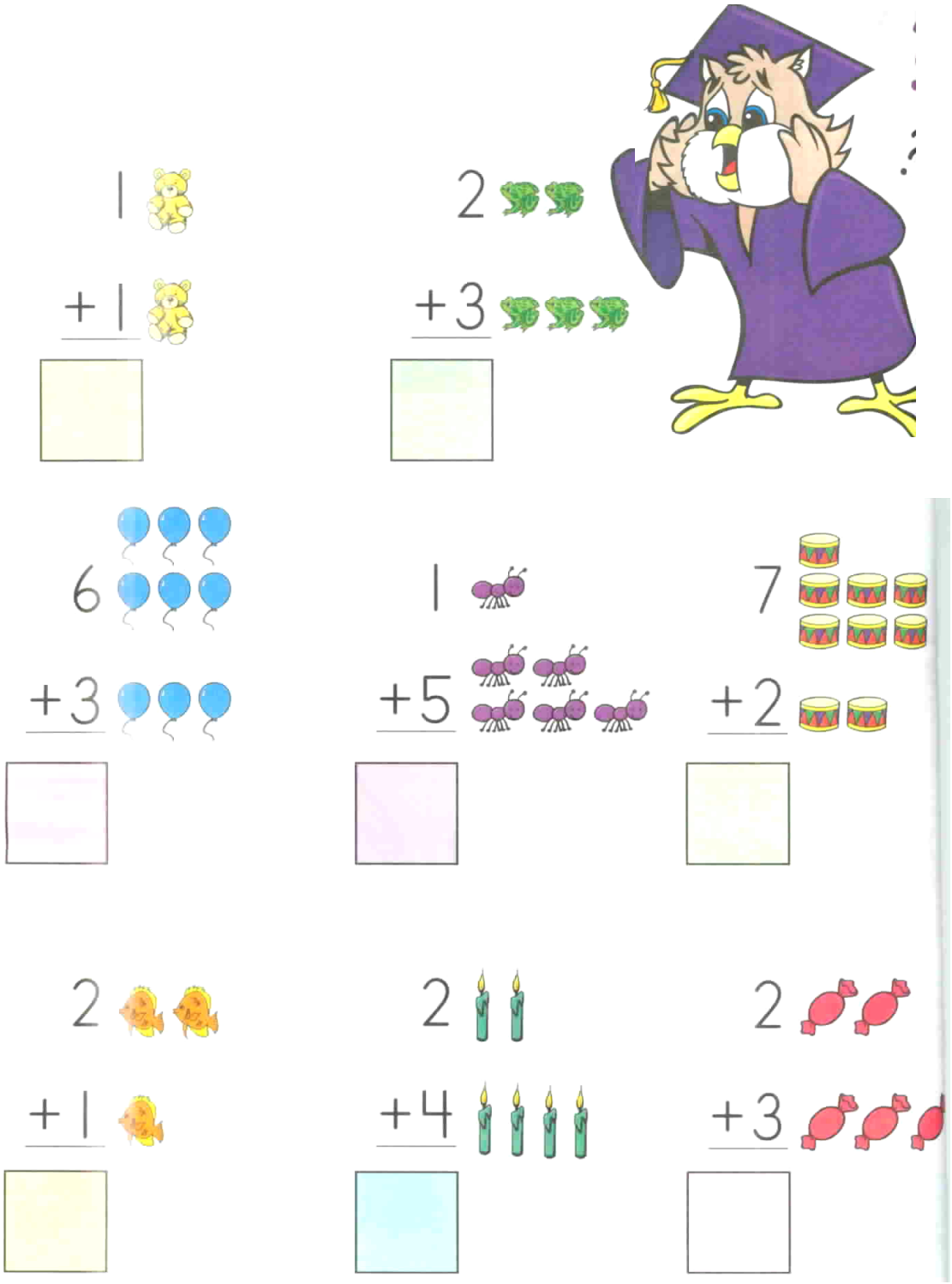

Solve the problems. Add and record your answers.

Problem 4

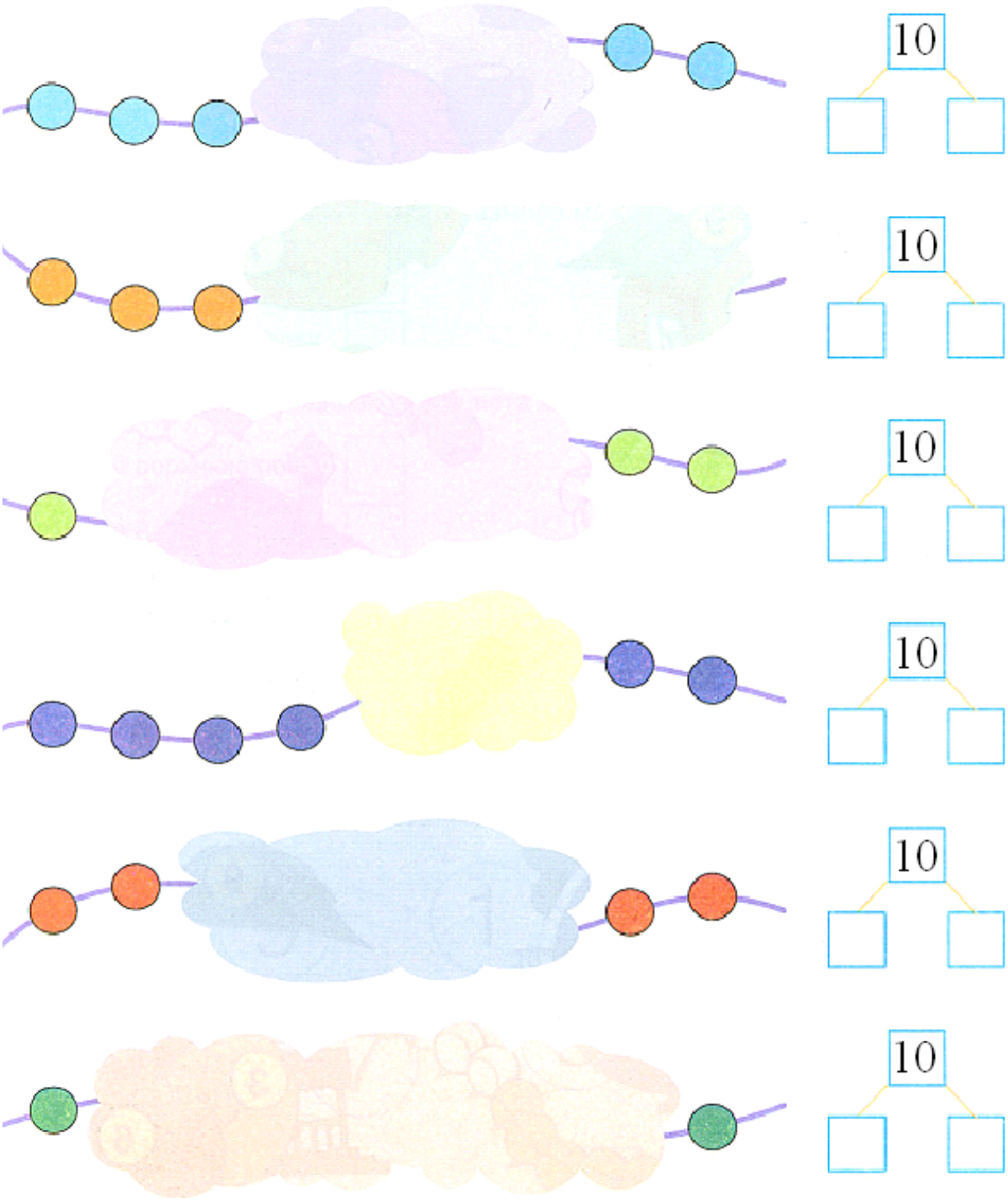

On each string there are **10** beads. Using numbers write how many beads you see and how many are covered.

Problem 5

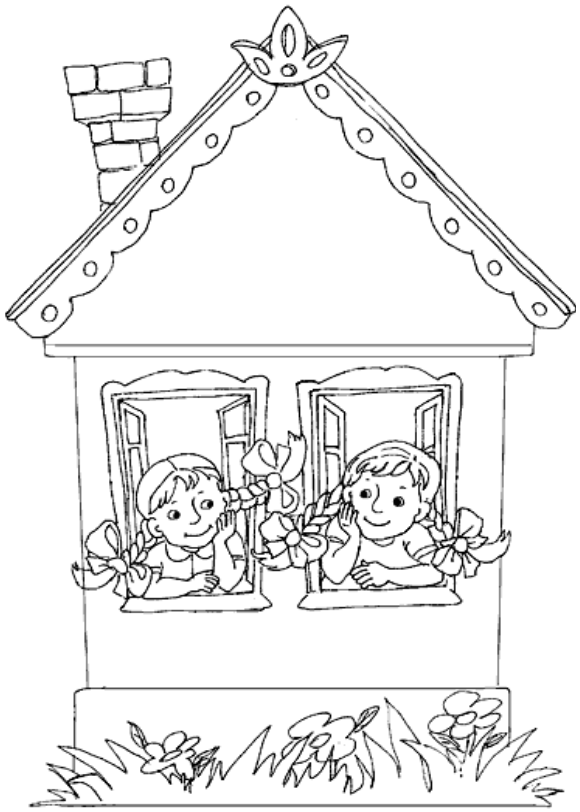

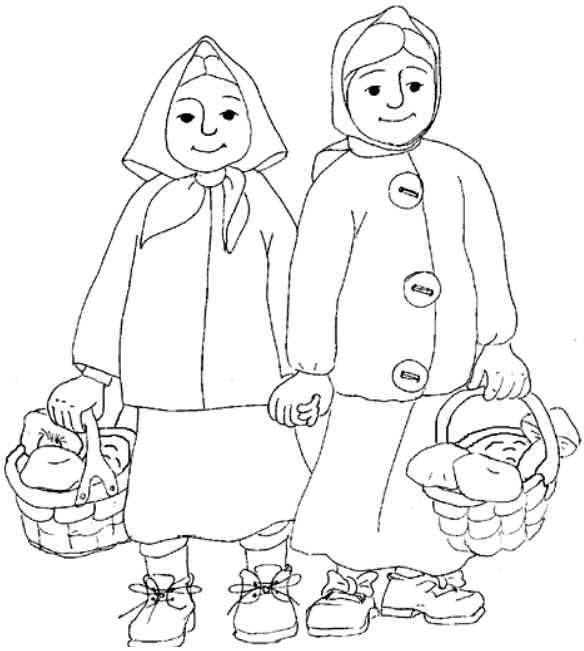

In the brick house, there live two sisters with a good mood. In the morning they braid each other's hair.

Each sister has two braids with a bow in each. How many ribbons will they need to take so that they could tie the bows in their hair?

Once the sisters went to the forest to pick mushrooms. They wore high boots and covered their heads with scarves to protect themselves from the ticks.
How many boots do they wear together?

And how many scarves?

How many baskets did they take with them?

Problem 6

Count the objects in each picture and put the signs **>,<,=.**

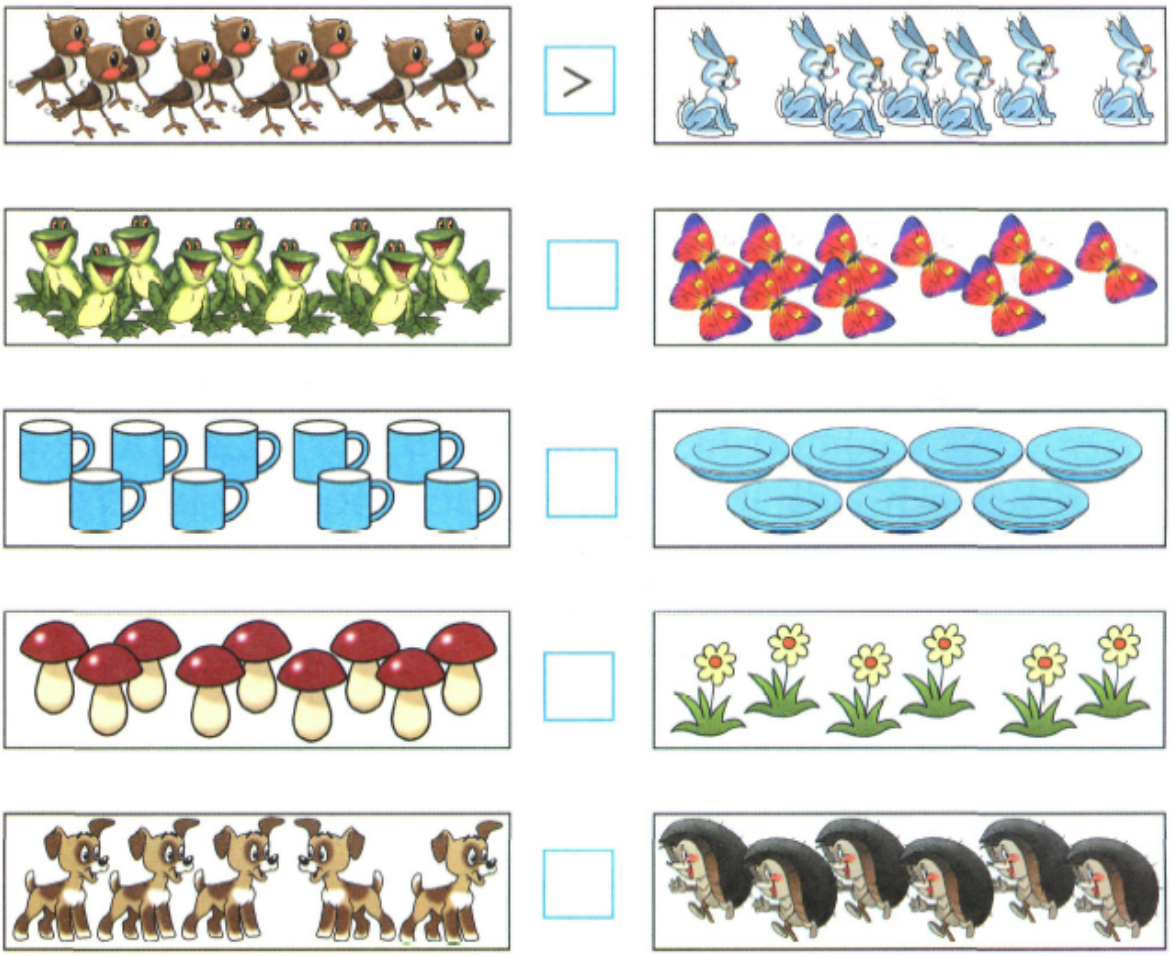

Practice writing the numbers. Continue the pattern.

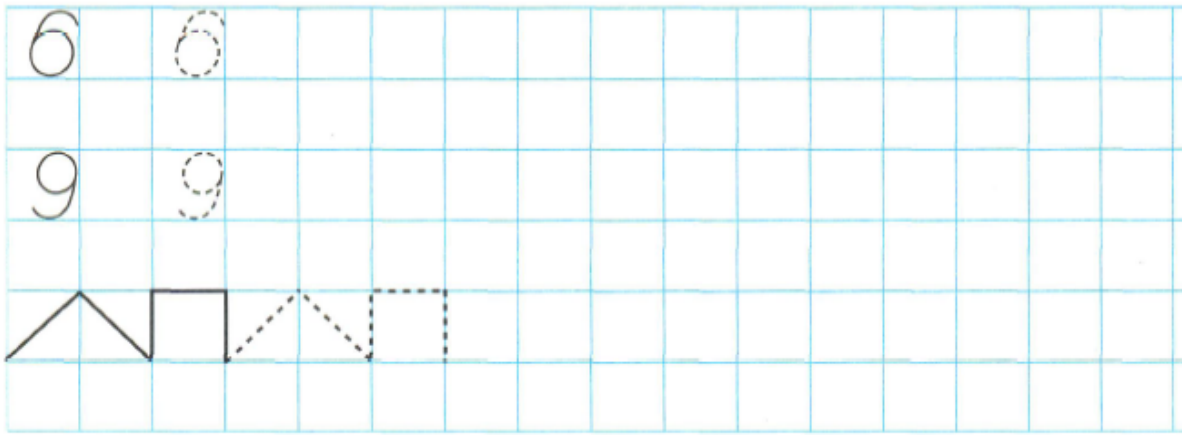