# Math Enrichment 4-5

## Homework 6

**Problem 1.**

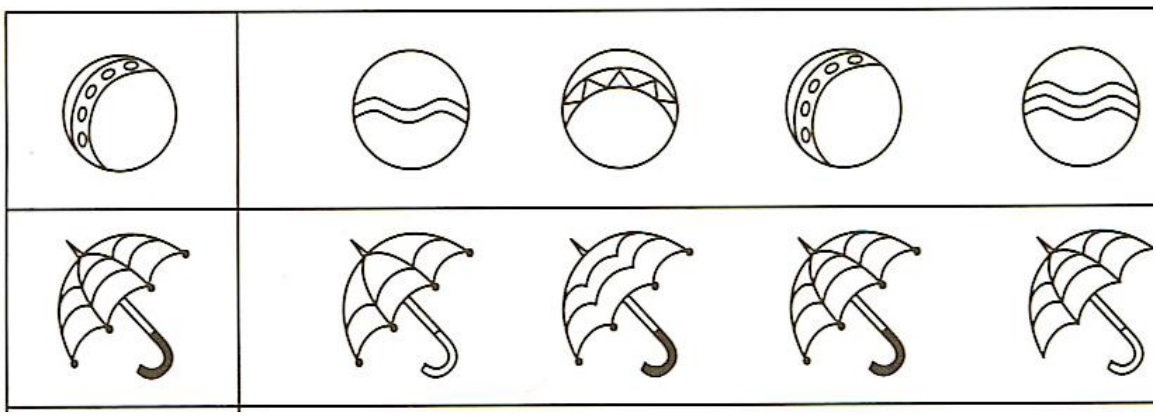

Matching game.
Find the object that matches the first one in each row and circle it.

**Problem 2.**

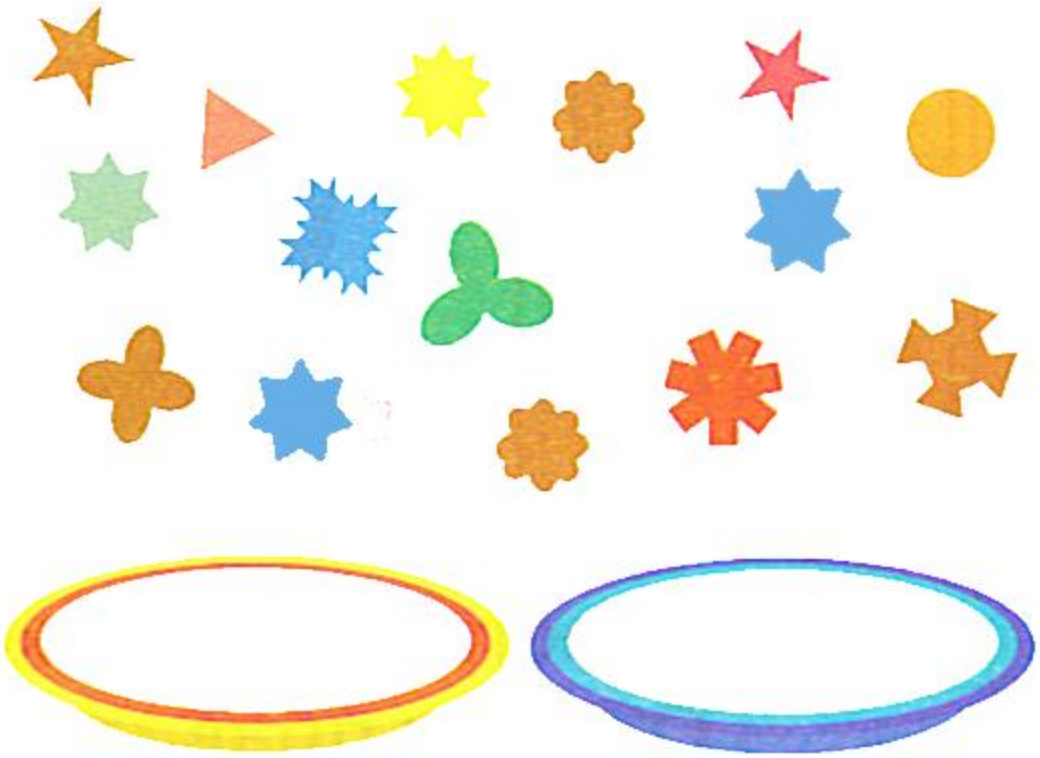

Put all the brown, red, and orange ornaments on the yellow plate. Put the rest on the blue plate. Do it by connecting them with lines.

**Problem 3.**
Count the objects. Color in only the number that matches the number of objects in each picture.

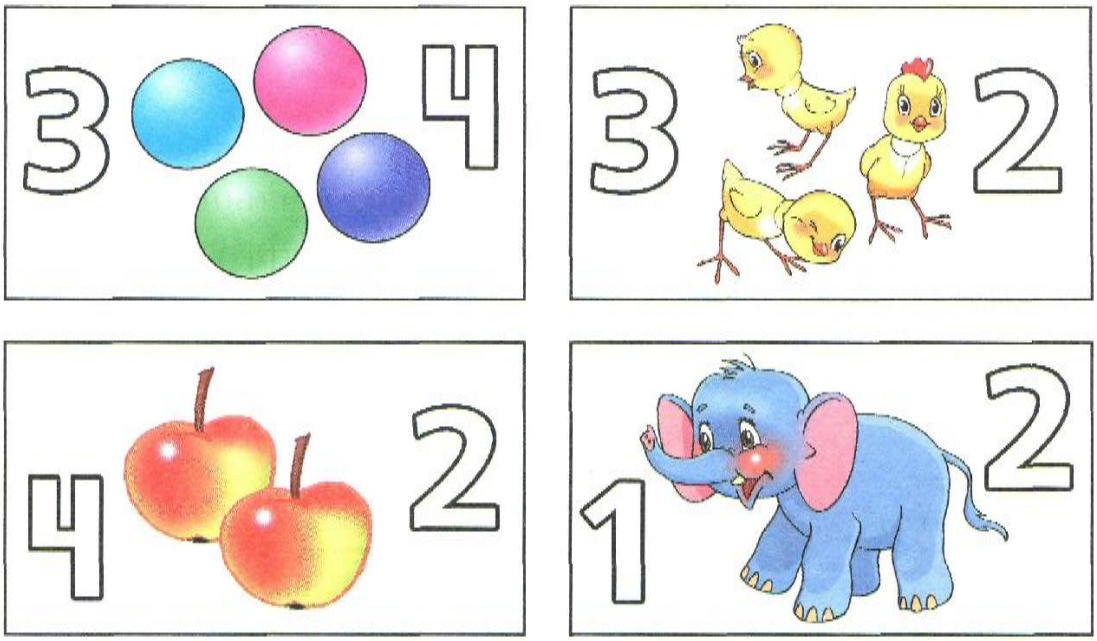


Trace 4 and finish the patterns.

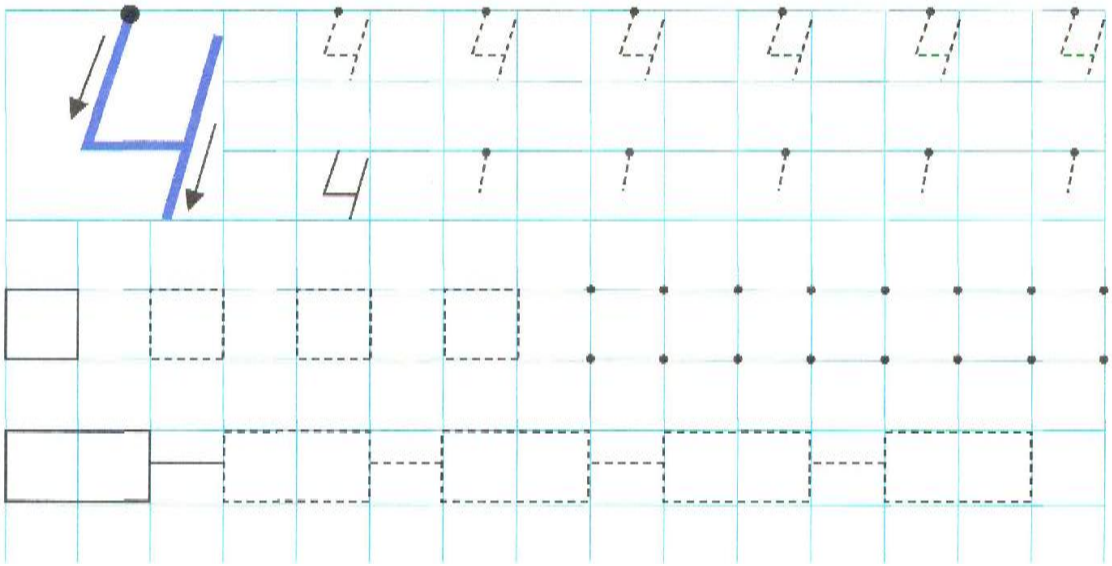

**Problem 4.**

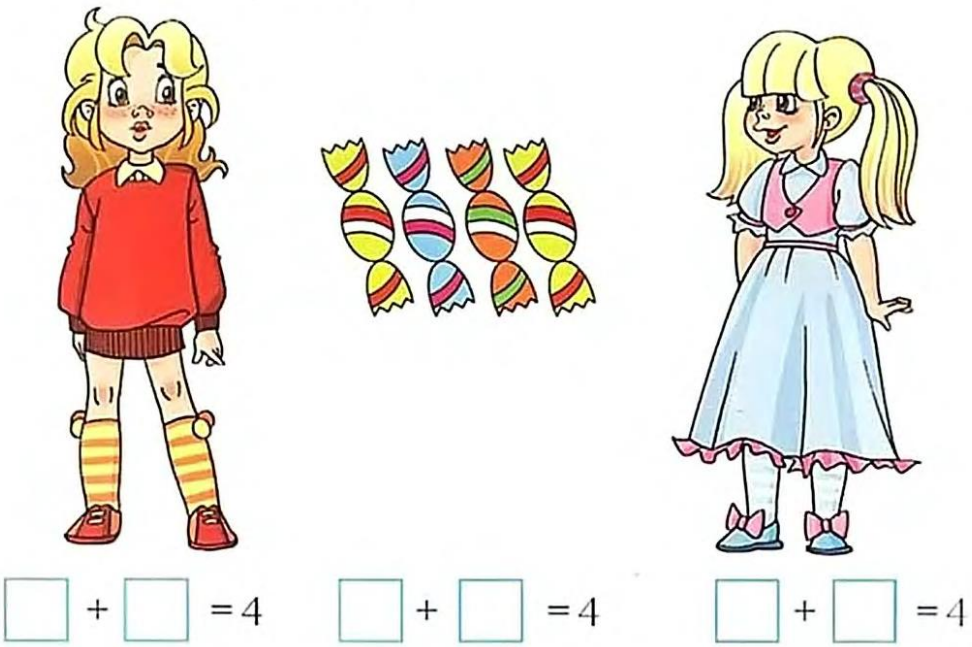

Split 4 candies between the 2 girls. Write all possible different ways you can split the candies in the boxes below. (You can try this with real candies.)

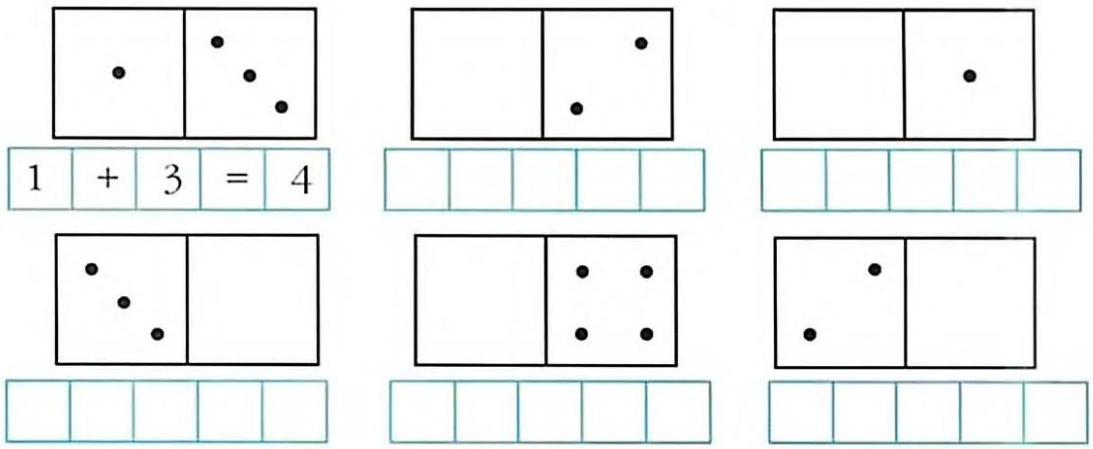

Look at the dominos.
Draw in dots on each domino to get 4 in total. Then, count and write each expression in the blue boxes, as shown below.

**Problem 5.**

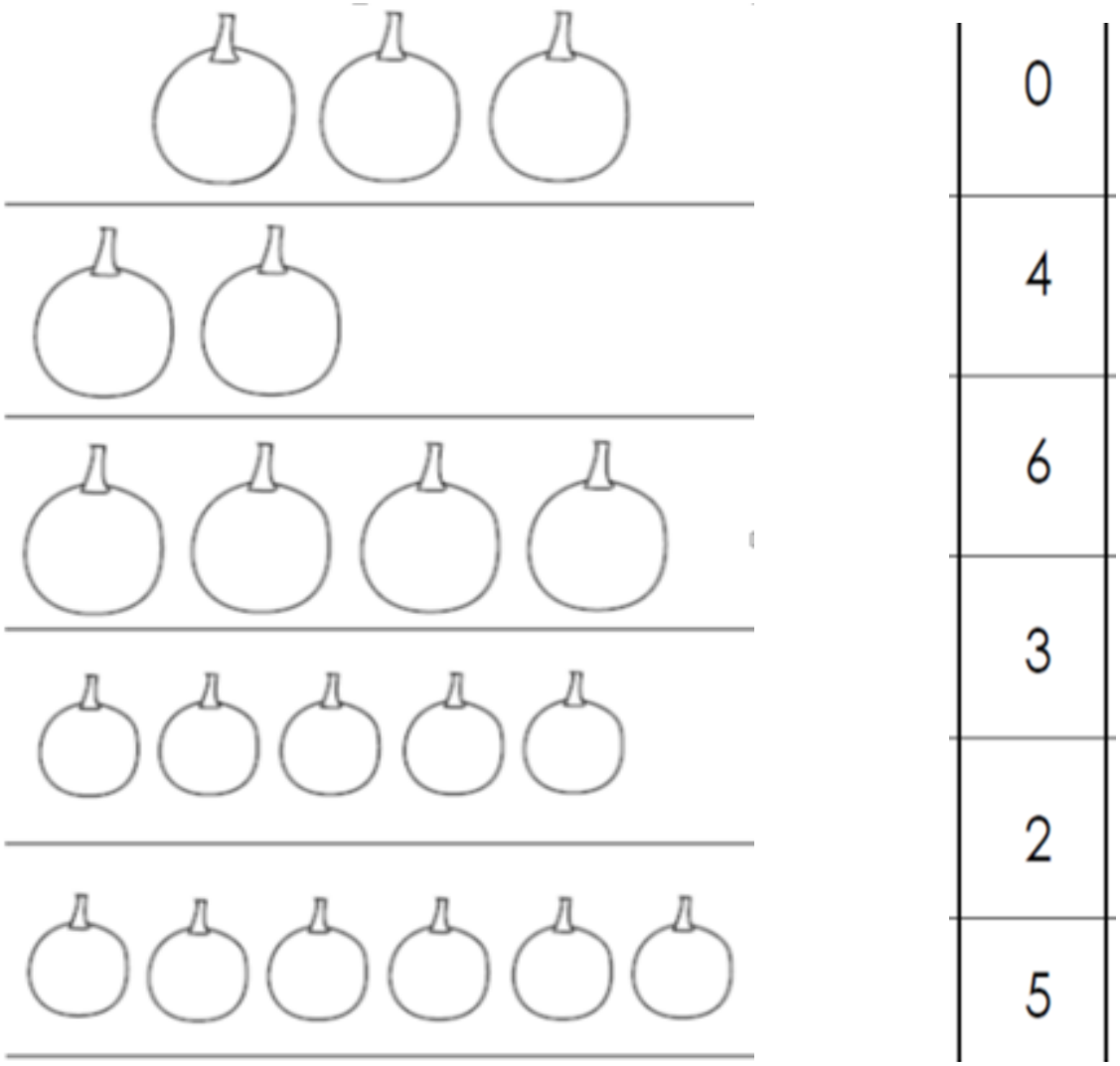

Match the row of pumpkins to each given number (draw a line). In the empty space next to each number, try to write the same number.

**Problem 6***

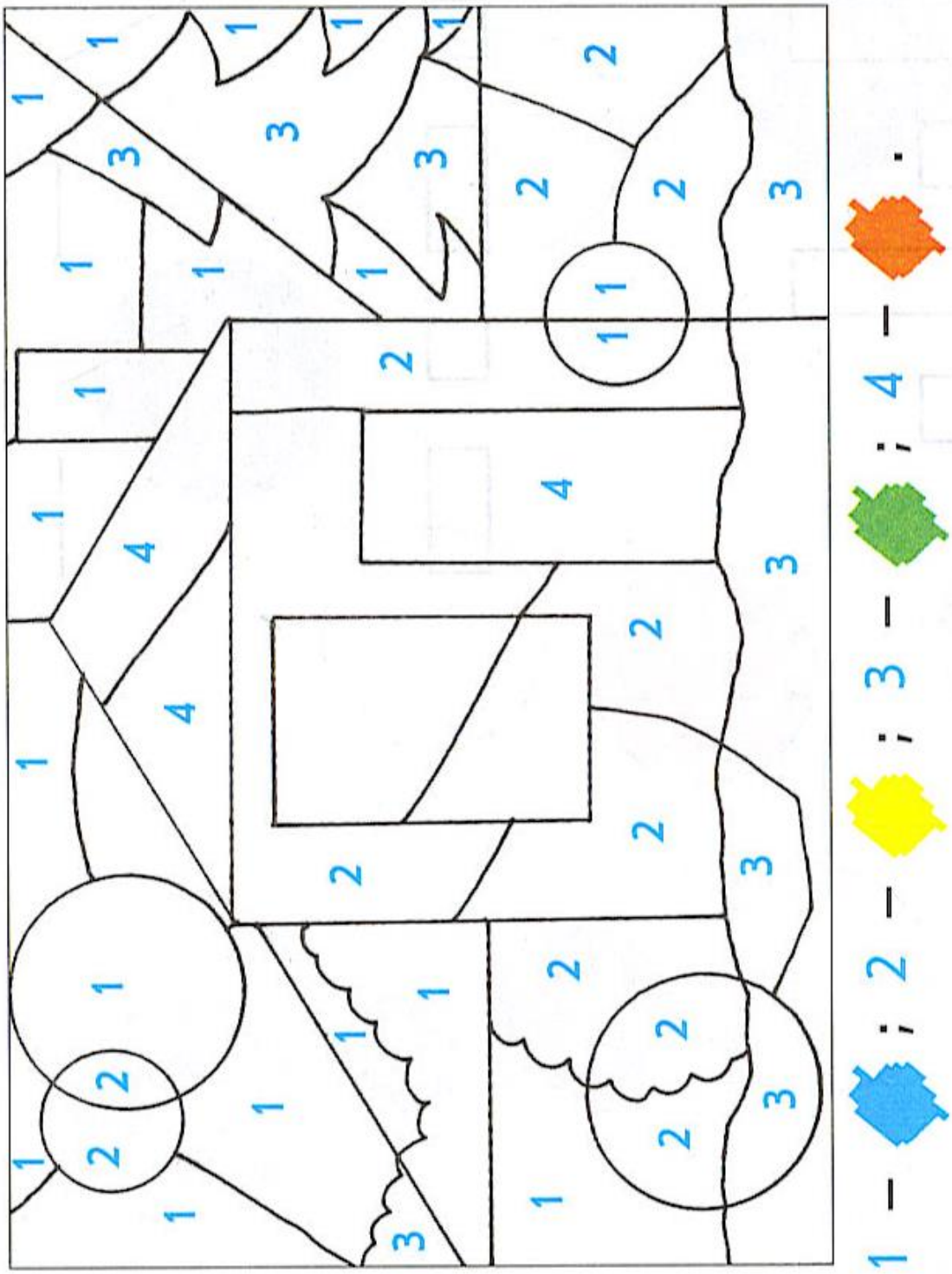

(optional).
Color in the picture according to the key.