Lesson 17

Connection between multiplication and division. Coordinates.

1 **Check** the result of the equations that Foxy Tail solved.

462 – **x** = 75	**y** - 118 = 856	**z** – 145 = 238
x = 383	y = 974	z = 383

Check:

2 Open up the parentheses:

95 + (3 + 11) =	52 – (45 + 6) =
95 + (*a* + 4) =	56 – (*h* + 15) =
58 + (65 - 47) =	24 – (11 - 6) =
79 + (14 + *b*) =	*d* – (16 - *f*) =

3

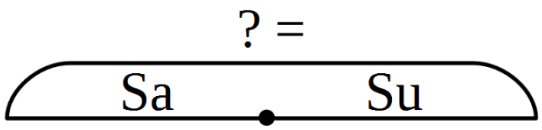

A. Mr. Frog has caught ***m*** mosquitoes on Sat
mosquitoes on Sunday. How many mosquitc
weekend?

_____

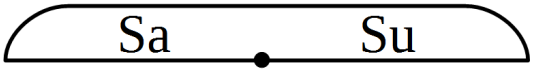

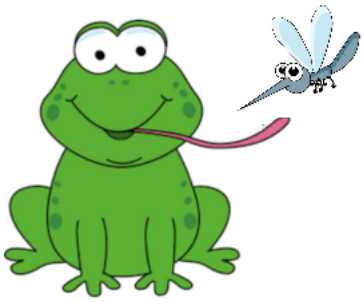

B. Mr. Frog has caught ***m*** mosquitoes on Saturday. On Sunday he has caught ***n*** more mosquitoes than on Saturday. How many mosquitoes did he catch over the weekend?

_____

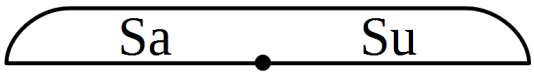

C. Mr. Frog has caught ***m*** mosquitoes on Saturday. This is ***n*** more mosquitoes than he has caught on Sunday. How many mosquitoes did he catch over the weekend?

_____

The connection between multiplication and division.

Multiplication and division are very closely related. They are reverse operations and both have to do with groups of equal size. You could say division is "backwards" multiplication. We get both a **multiplication**

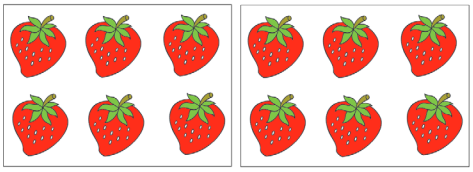

Two ***groups of 6*** makes 12. 2 × 6 = 12

12 divided into ***groups of 6*** is two groups. 12 ÷ 6 = 2

fact and a **division fact** from the same picture:

4

d.

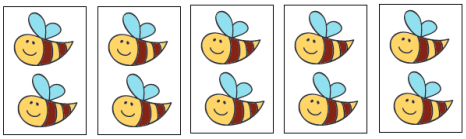

Five ***groups of 2*** is _____.

_____ × 2 = _____

___ divided into ***groups of 2*** is ___ groups.

_____ ÷ 2 = _____

b.

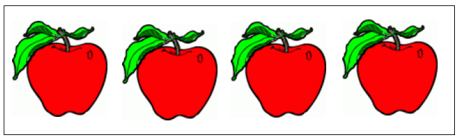

One ***group of 4*** is 4.

_____ × 4 = _____

___ divided into ***groups of 4*** is ___ groups.

_____ ÷ 4 = _____

c.

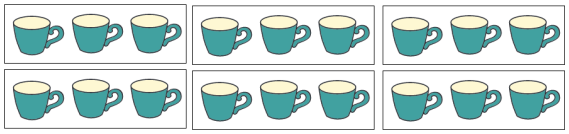

_____ ***groups of 3*** is _____.

_____ × _____ = _____

___ divided into ***groups of 3*** is ___ groups.

_____ ÷_____ = _____

d.

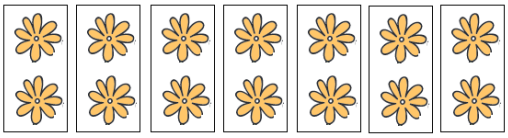

_____ ***groups of*** _____ is _____.

_____ × _____ = _____

___ divided into ***groups of 2*** is ___ groups.

_____ ÷_____ = _____

5 Make groups. Then write the division and multiplication facts that the pictures illustrate.

a.

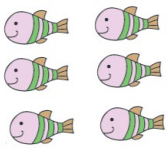

Make groups of four.

____ × 4 = 8

8 ÷ 4 = ____

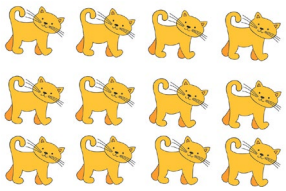

ake groups of two.

_ × 2 = _____

_____ ÷ 2 = _____

c.

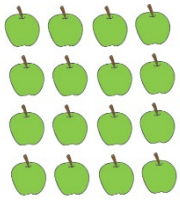

Make groups of four.

_____ × 4 = _____

_____ ÷ 4 = _____

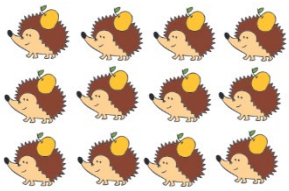

. Make groups of six.

____ × 6 = _____

_____ ÷ 6 = ____

6 Fill missing numbers in multiplication-division table.

	1	2	3	4	5	6	7	8	9	10
1	1	2	3	4	5	6	7	8	9	10
2	2		6	8		12	14		18	20
3	3	6	9	12	15	18	21	24	27	30
4	4	8		16	20	24	28	32	36	
5	5	10	15	20	25	30		40	45	50
6	6		18	24		36	42	48	54	60
7	7	14	21	28	35	42	49	56	63	
8		16	24	32	40	48	56	64	72	80
9	9		27	36	45	54	63	72	81	90
10		20	30	40	50	60	70	80		100

Use multiplication-division table to calculate:

5 × 9 = ___ 27 ÷9 = ___ 7 × 2 = ___ 63 ÷ 7 = ___

56 ÷ 8 = ___ 18 ÷3 = ___ 6 × 4 = ___ 3 × 3 = ___

3 × 5 = ___ 32 ÷ 4 = ___ 9 × 6 = ___ 49 ÷ 7 = ___

7

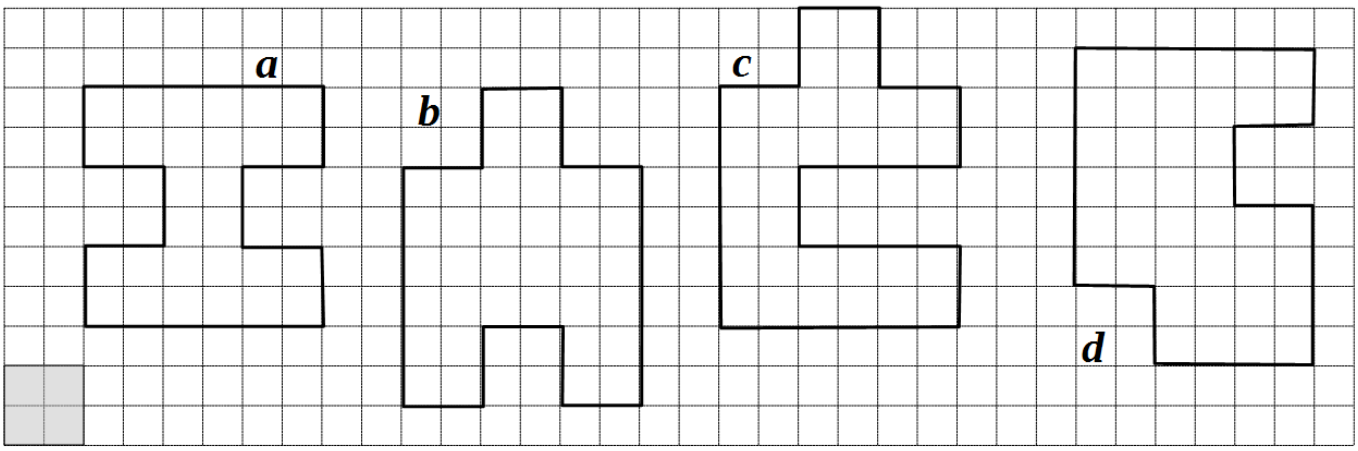

What would be the best strategy to count cells in each of the shapes below?

How did you use division for cell counting? _____

How did you use multiplication in this strategy? _____

Coordinates.

On maps and graphs, it is common to have a pair of numbers to show where a point is: the first number shows the distance along the horizontal direction from the zero point and the second number shows the distance along the vertical direction from the same zero point.

8

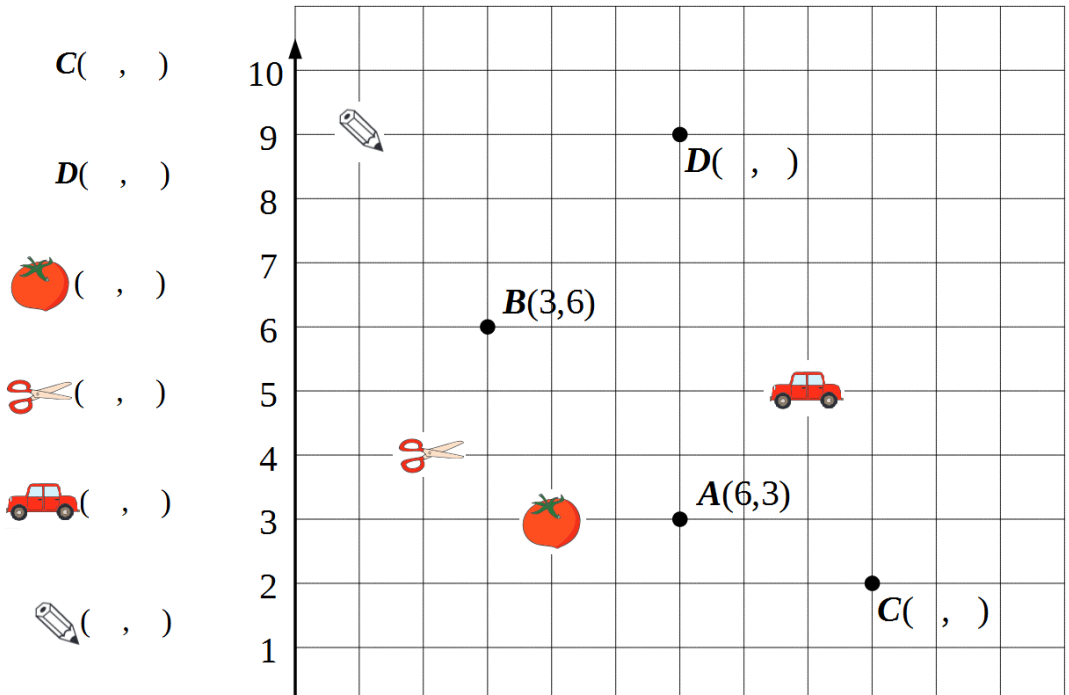

Compare the coordinates of points ***A*** and **B**. Find coordinates of the other objects.

8

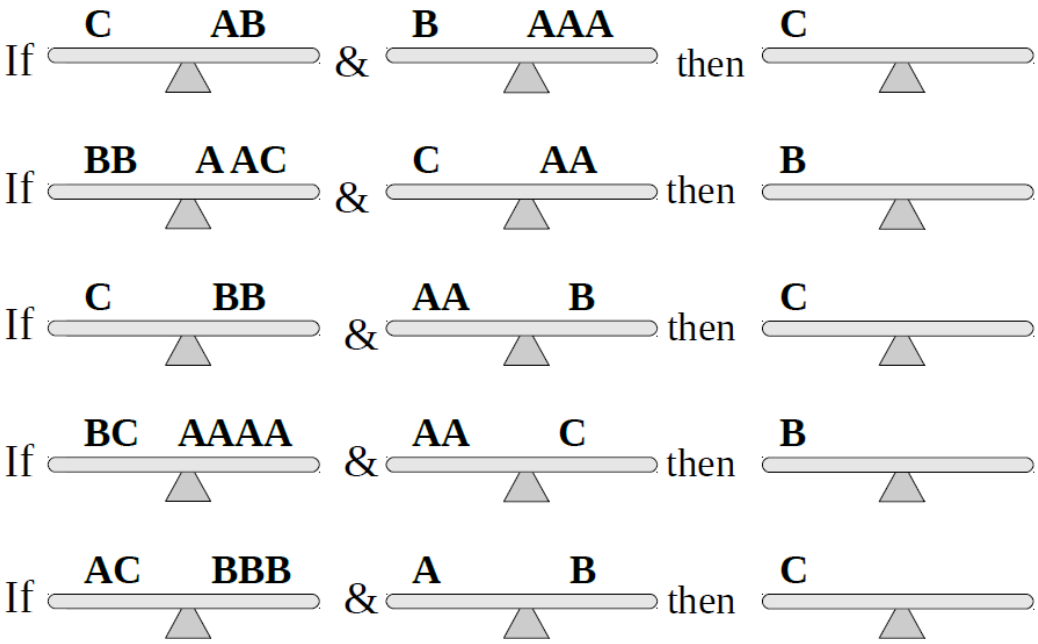

Write only A's to balance each scale.