Homework#23

Exercise 1.

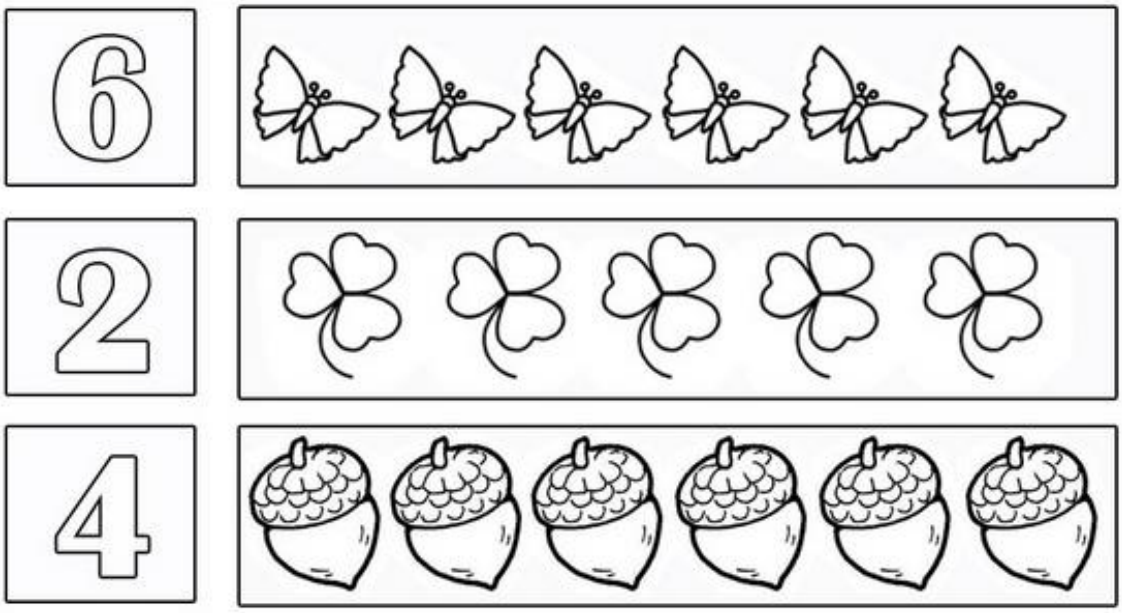

Color only the number of objects that match the number on the left.

Exercise 2.

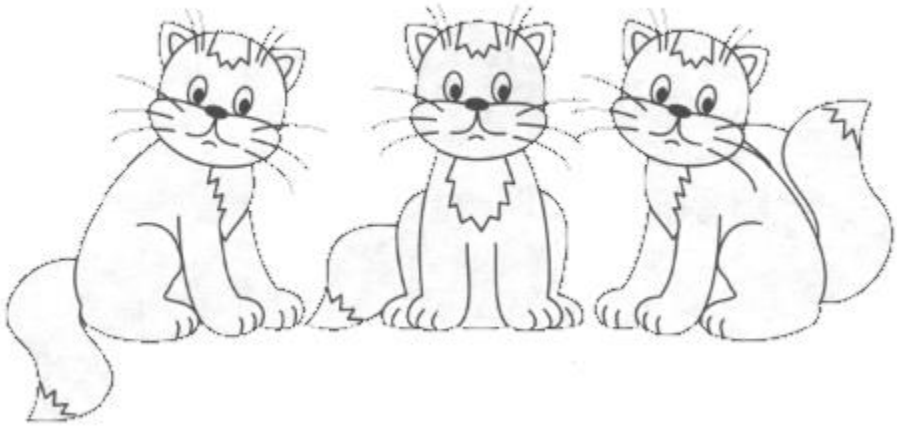

LEFT and RIGHT.

Color red the kitten on the left. Color in black the kitten to the Right.

Exercise 3.

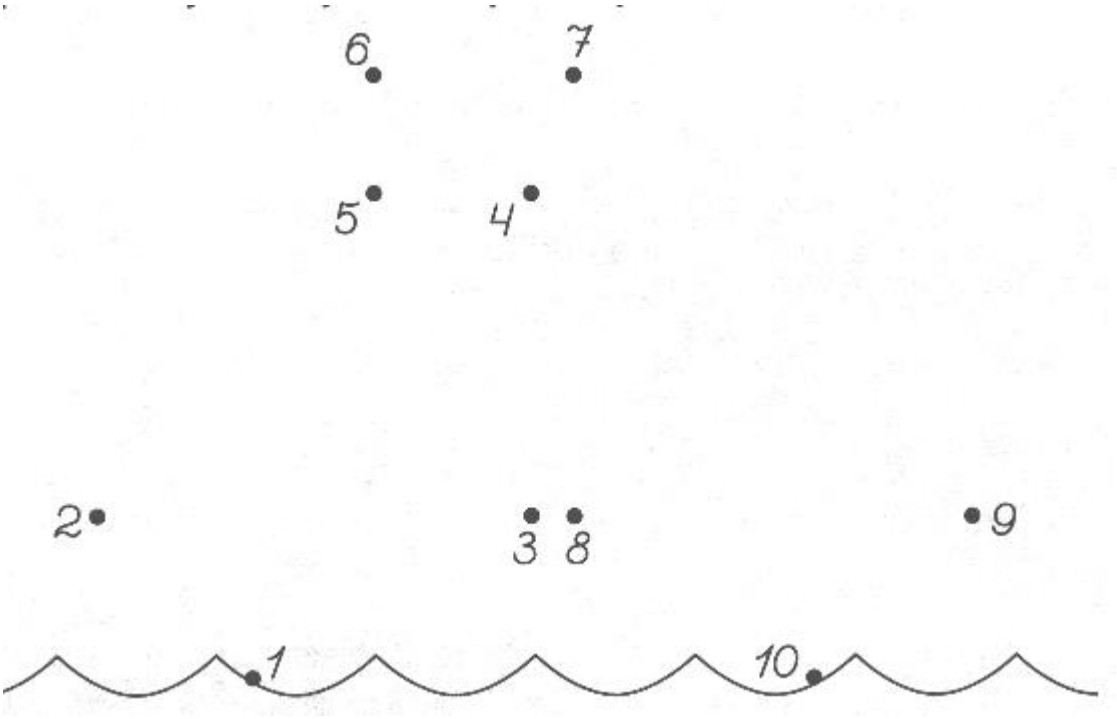

Connect by a number

Exercise 4.

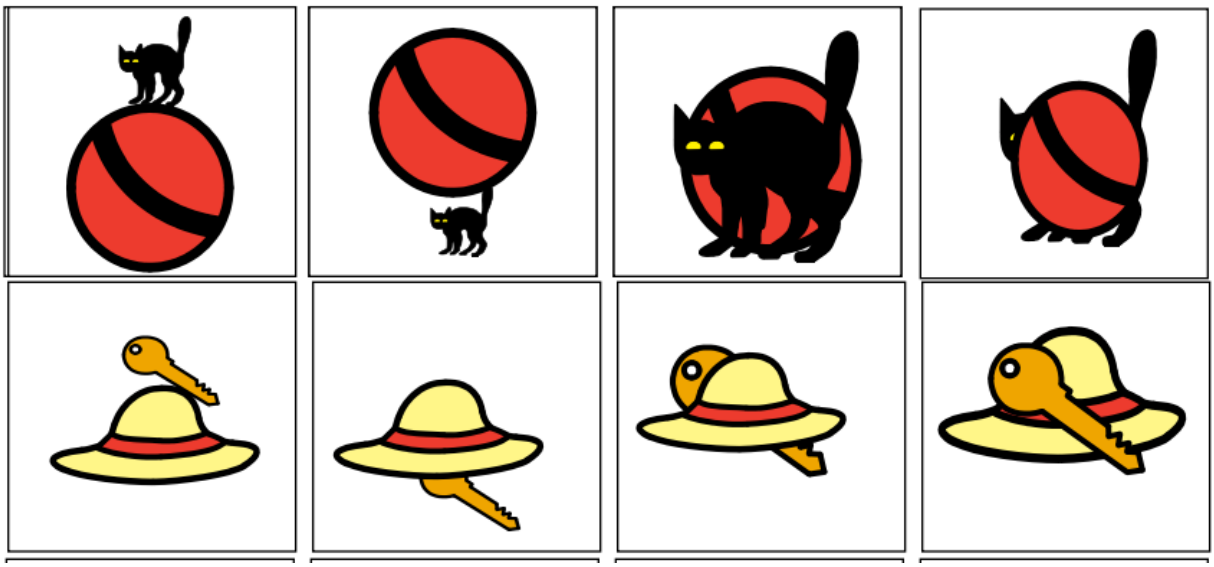

Identify correct prepositions (above, under, in front of, behind, top, bottom)

Exercise 5.

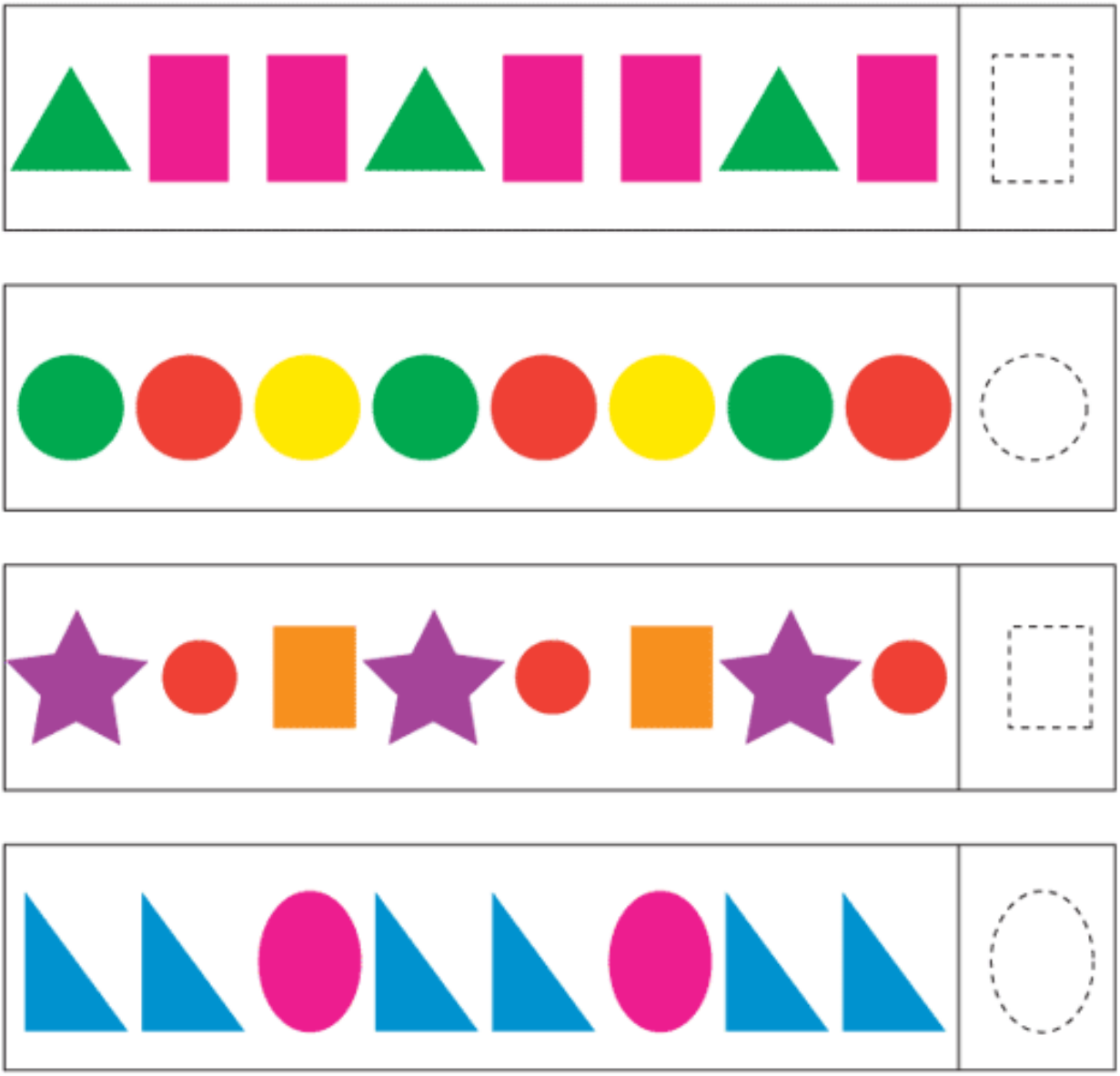

Patterns :trace and color

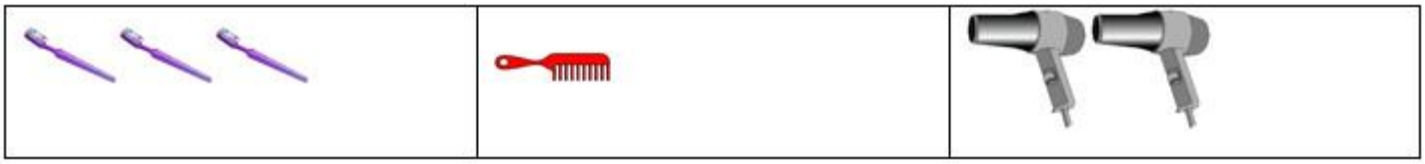

Which Block has MOST number of objects?

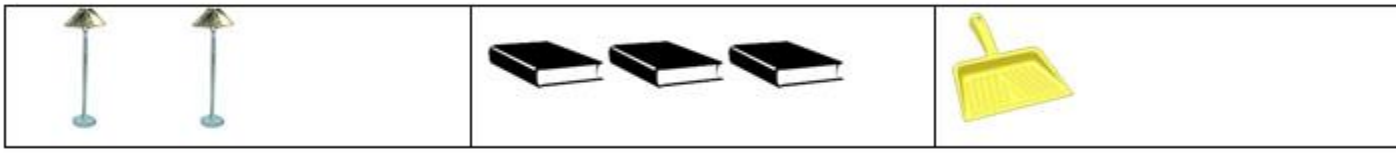

Which Block has the LEAST amount of objects?

Exercise 7.

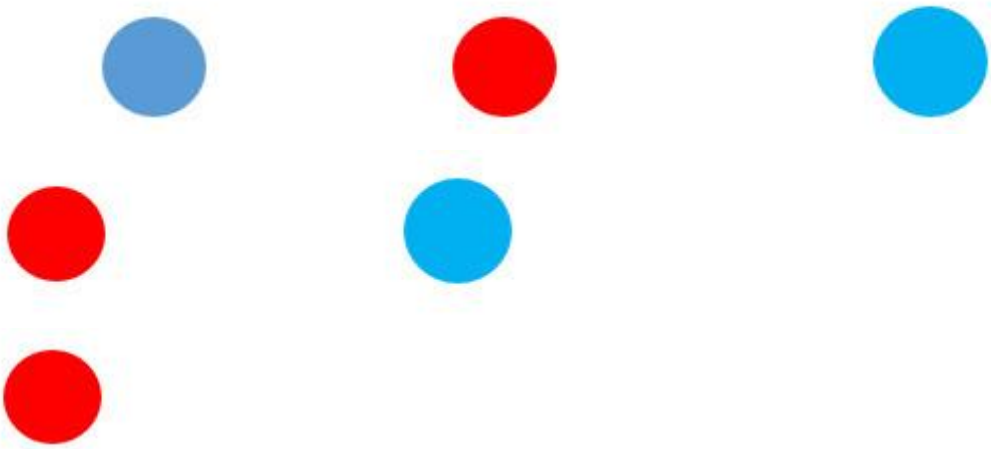

How many circles are in the 1st row? How many circles are in the 2nd row? How many circles are in the 3rd row?

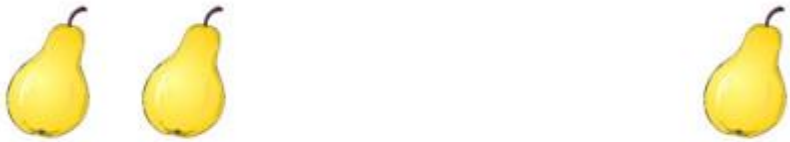

Are MORE pears on the LEFT or on the RIGHT side?

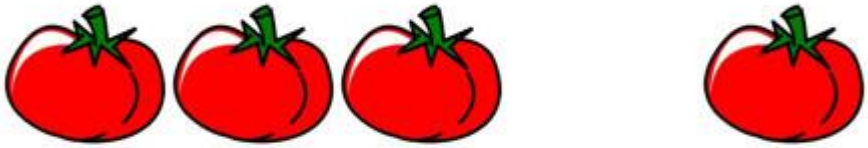

Are there LESS tomatoes on the LEFT side or on the RIGHT side?

Exercise 8. Find patch

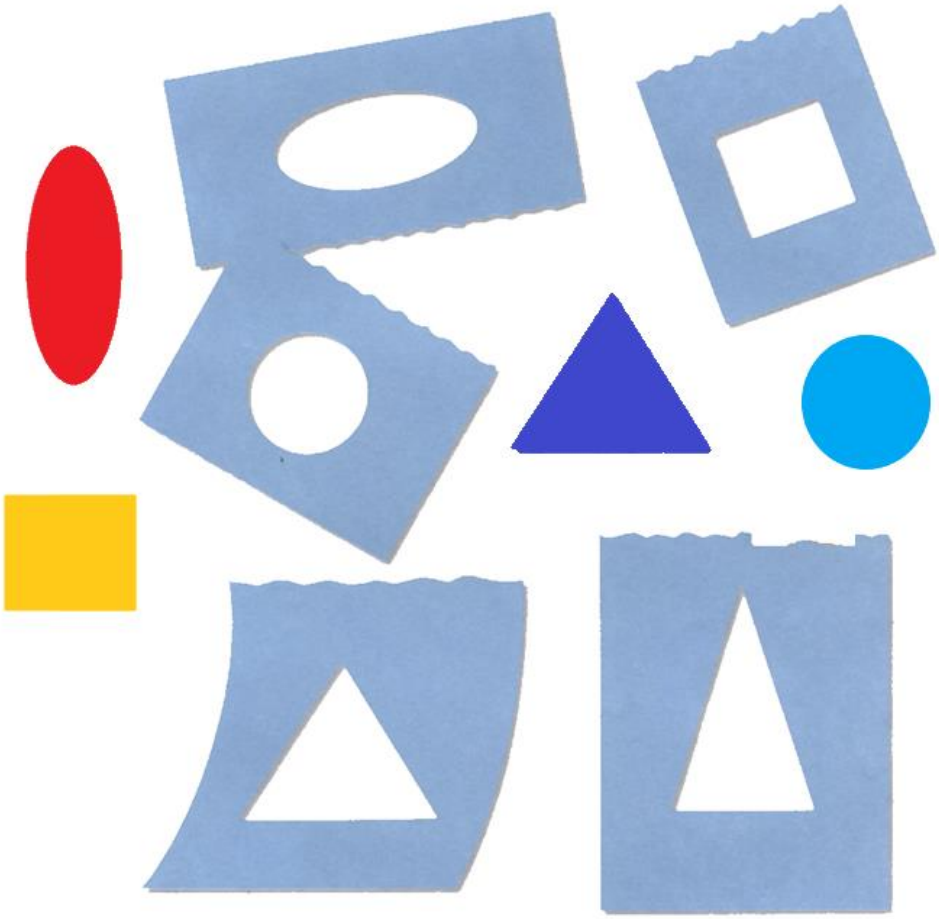

Draw balloons to make 6. Use yellow and any other color.

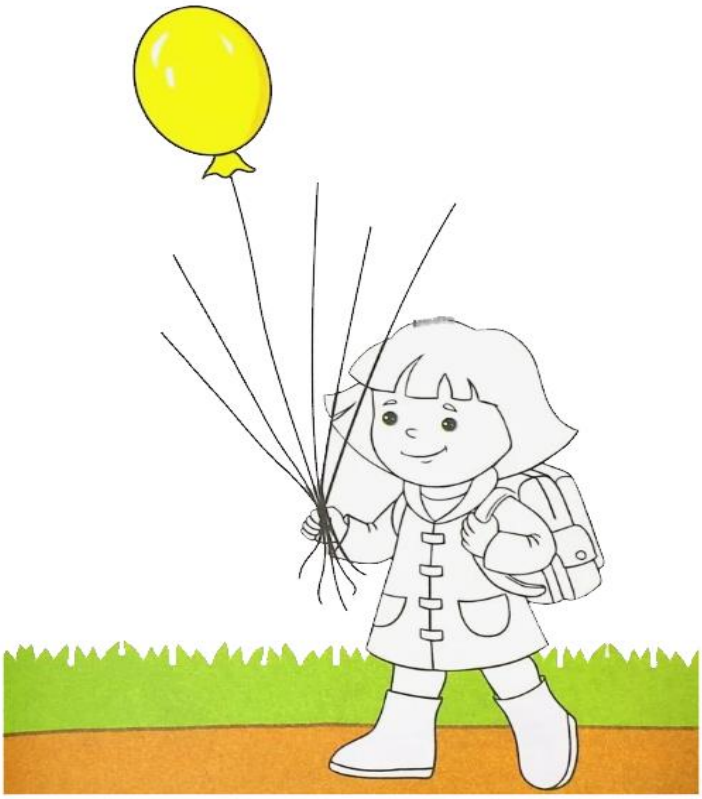

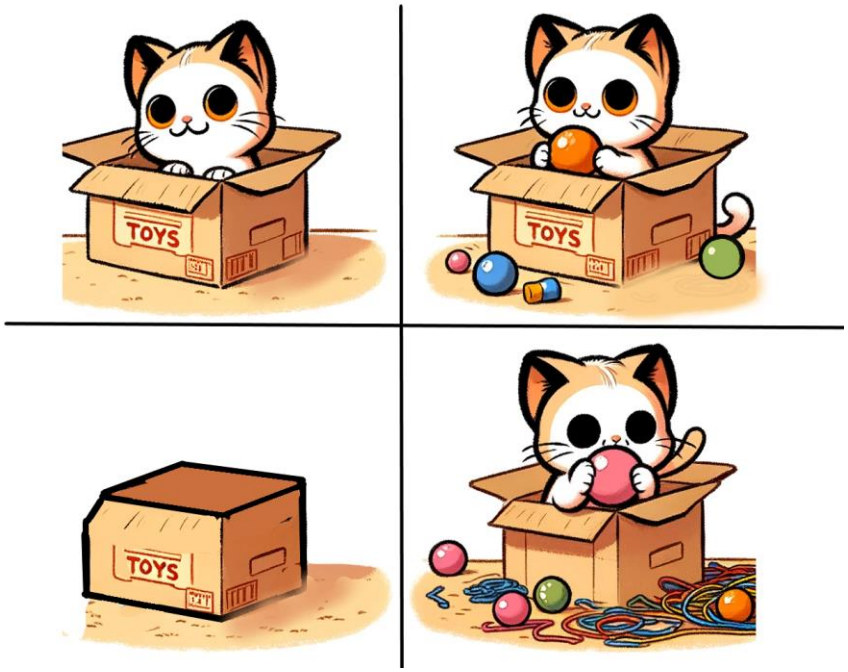

Tell the story what happened in order : 1st, 2nd, 3rd and last. Write the numbers next to pictures