Homework 21.

Problem 1.

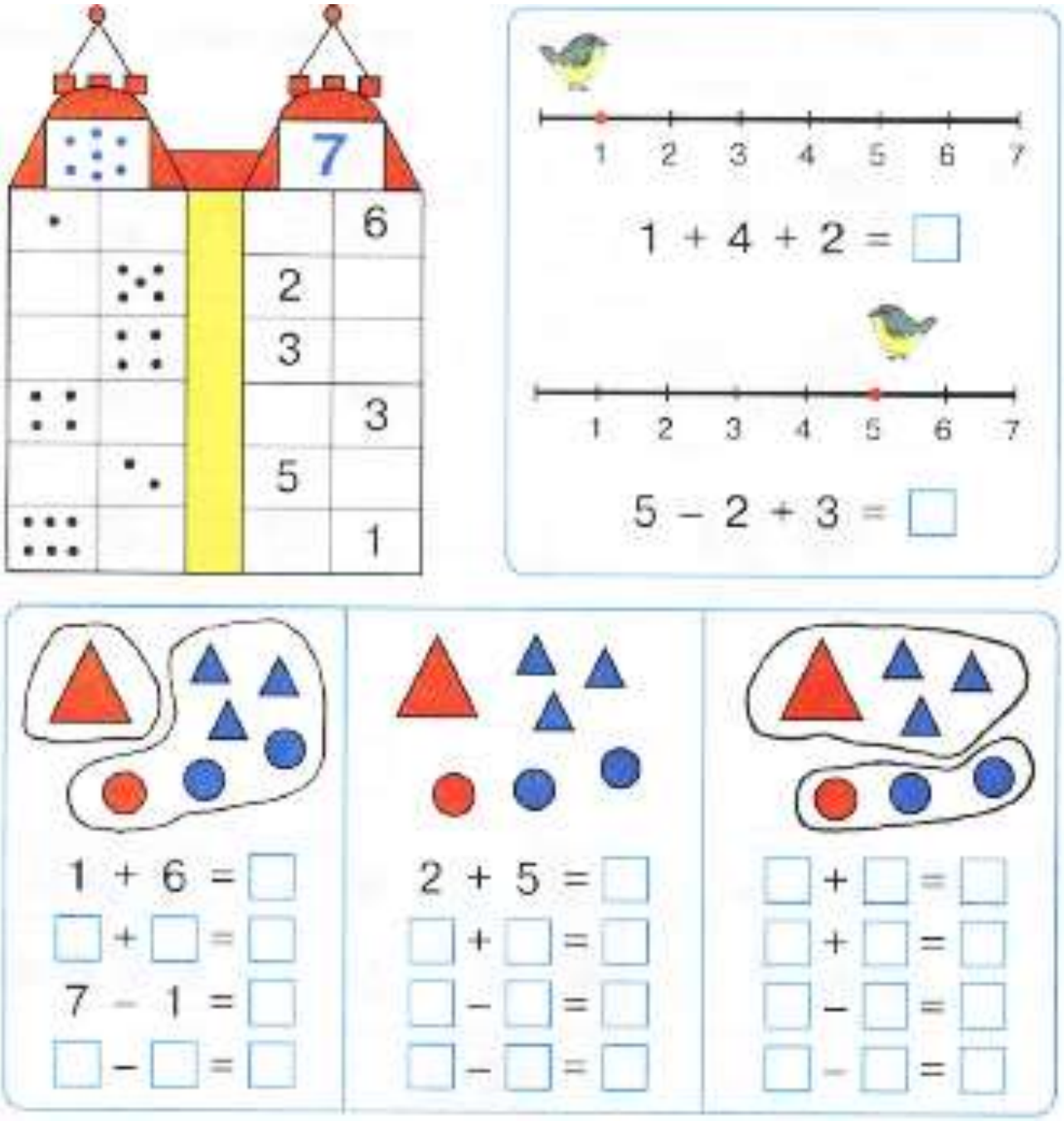

Folow the examples to complete each task.

How were the shapes grouped?

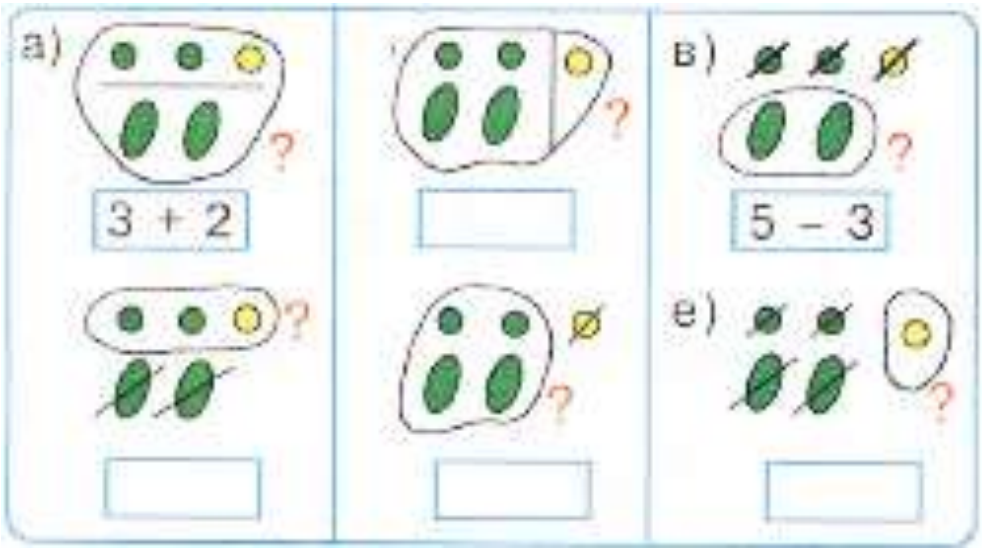

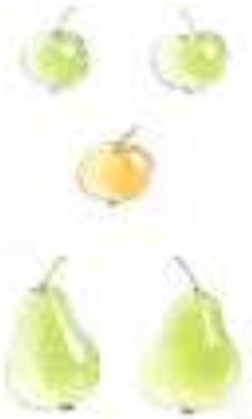

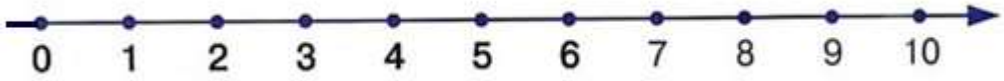

Create a number expression under each picture, record.

Solve. What do you notice?

1 + 6 = ☐	7 – 1 = ☐	7 – 6 = ☐
2 + 5 = ☐	7 – 2 = ☐	7 – 5 = ☐
3 + 4 = ☐	7 – 3 = ☐	7 – 4 = ☐

Problem 2.

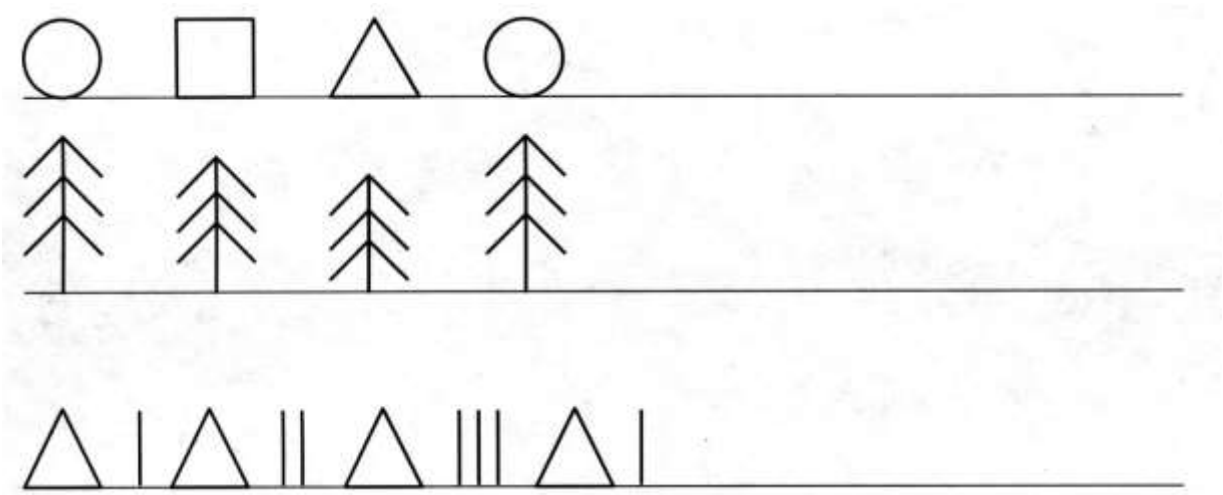

Continue the pattern.

Problem 3.

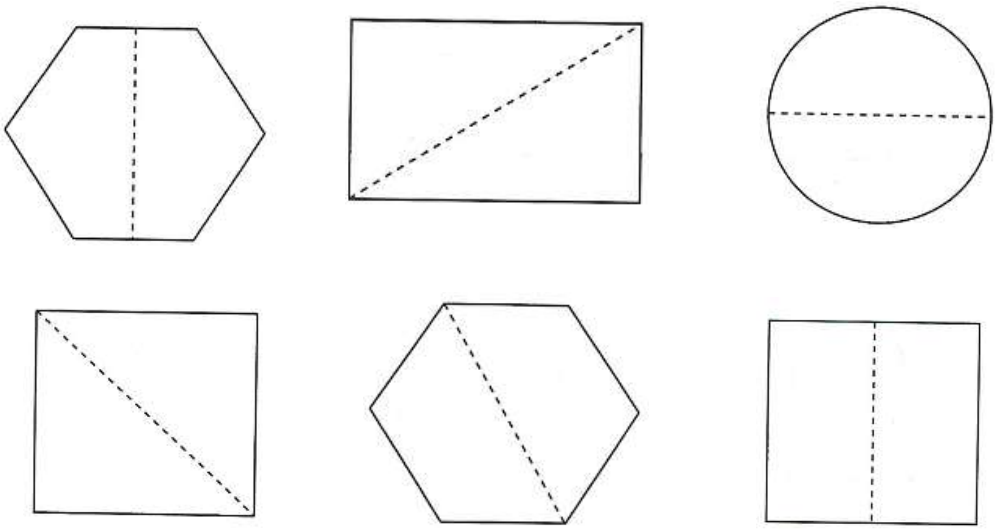

Color one half of each shape. When is the dotted line not a symmetry line? Circle it.

Problem 4. Draw the missing picture by following the pattern.

A)

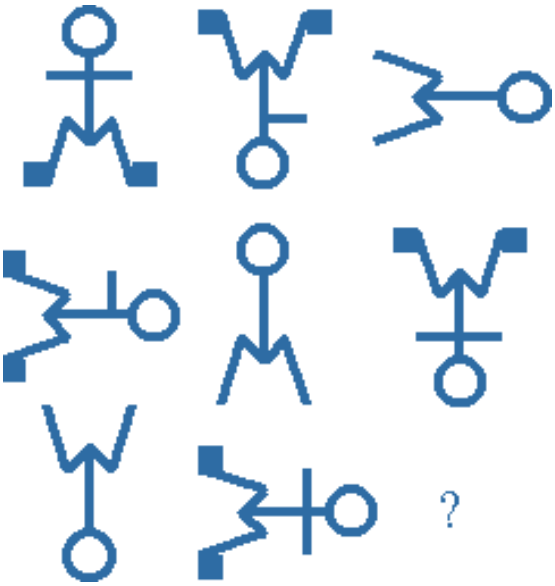

B)

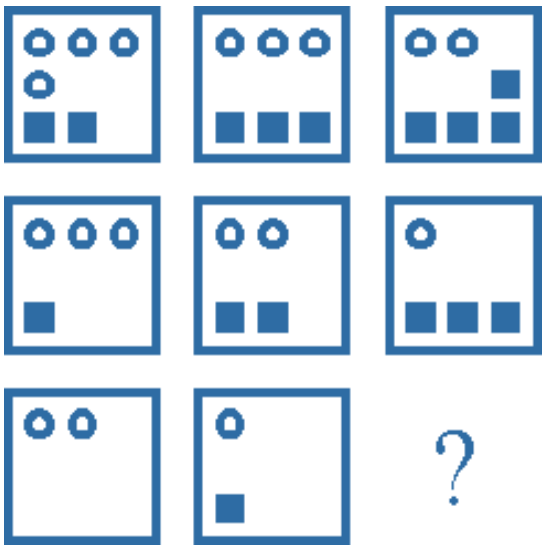

Problem 5.

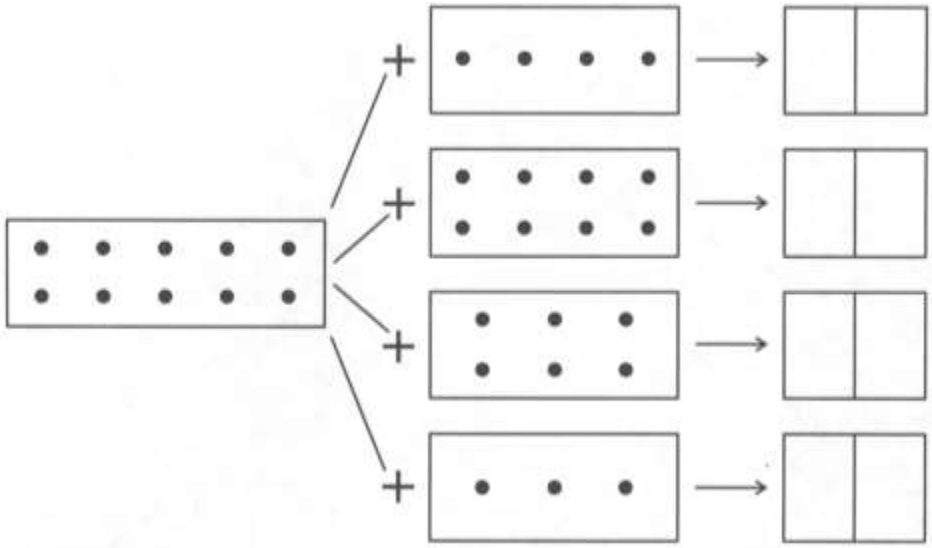

Add**.** Fill out the blanks.

10 + 1 ⟶ ☐☐ 10 + 6 ⟶ ☐☐

10 + 2 ⟶ ☐☐ 10 + 7 ⟶ ☐☐

10 + 3 ⟶ ☐☐ 10 + 8 ⟶ ☐☐

10 + 4 ⟶ ☐☐ 10 + 9 ⟶ ☐☐

10 + 5 ⟶ ☐☐ 10 + 10 ⟶ ☐☐

Place "+" or "-" signs instead of a star to make a true sentence.

6 * 1 * 3 = 4 5 * 2 * 1 = 2 4 * 1 * 2 = 7

7 * 2 * 4 = 1 1 * 3 * 3 = 7 7 * 4 * 2 = 5

Problem 6.

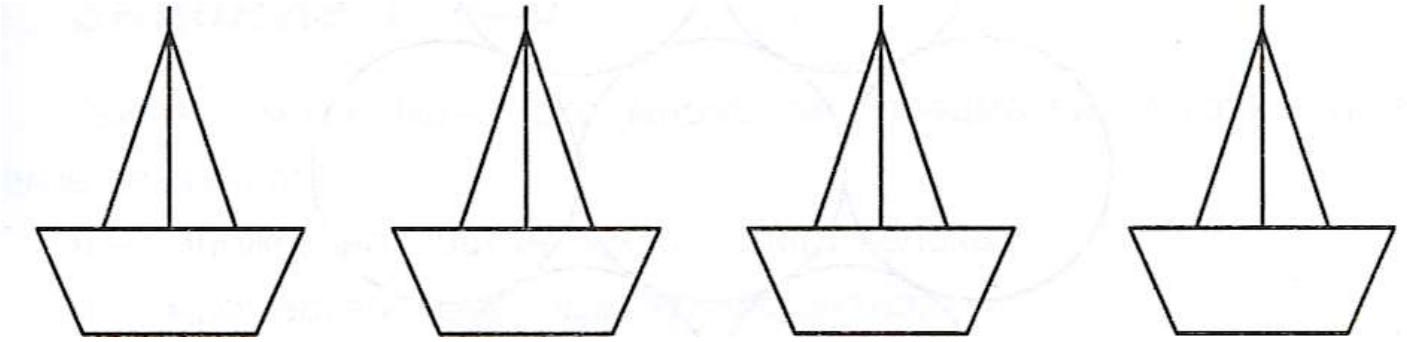

There were 4 sailboats getting ready for a competition. The judge requested to color the sails 2 colors, but in such a way that sailboats are all different. Please help color.

Problem 7.

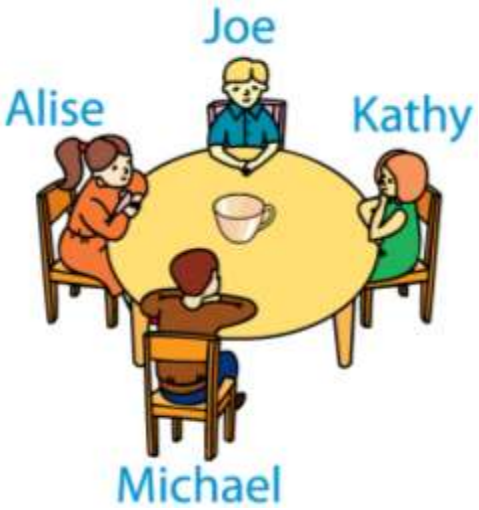

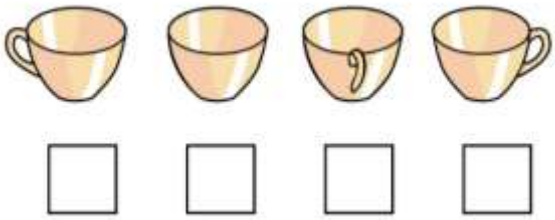

Match each person's perspective to the positon of the cup that's in front of them.

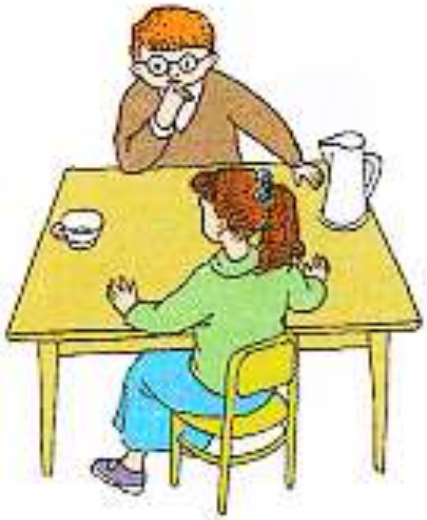

Draw the object that is to the left of:

a) Pete

b). Alice