Homework 26.

1 What will you see if you look at the figure from the left and the front? Complete the drawings.

left side

front

top

left side

front

top

2 Calculate.

+1 6 6 + 7	1 5 + 9	1 7 + 3 5	4 4 + 1 8	7 3 + 1 7	6 6 + 2 5	4 3 + 3 8
-1 7 4 - 7	5 1 - 8	3 2 - 1 7	4 4 - 2 9	6 9 - 4 7	2 8 - 1 5	3 2 - 1 7

0 1 2 3 4 5 6 7 8 9 10 11 12 13 14 15 16 17 18 19 20 21 22 23 24 25

3 Compare.

40 + 20 ☐ 75 -15

85 – 35+10 ☐ 35 + 35 -10

70 + 30 ☐ 70 + 20

70 +20 - 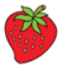 ☐ 30 + 50 - 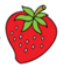

60 - 10 ☐ 30 + 20

10+ 80 + 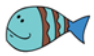 ☐ 20 + 70 - 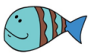

4 Find the pattern and finish it.

a)

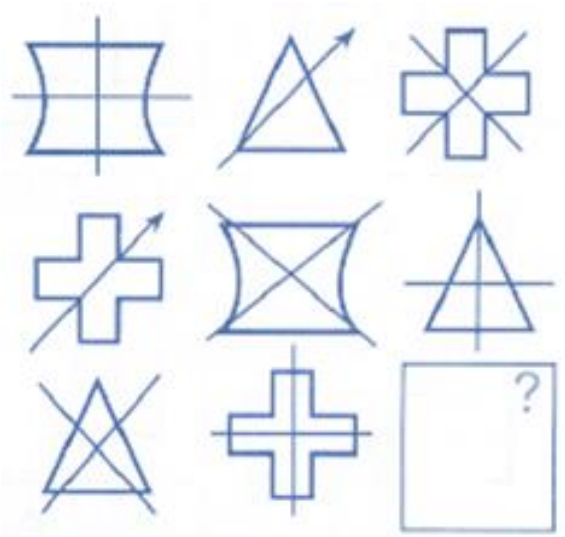

b)

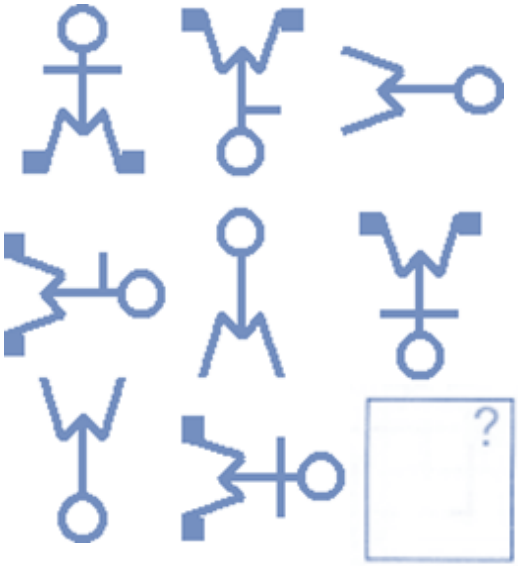

5 Calculate.

67 + 9 = 54 + 7 = 77 - 8 = 71 - 10 = 24 + 60=

43 + 8 = 13 + 9 = 57 - 8 = 94 - 19 = 87+ 7 =

78 – 24 + 21 = 25 + 35 + 5 = 67 – 47 + 14 =

6

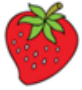

During recess, Emily put 4 strawberries onto her plate and Nina put 5 strawberries more. How many strawberries do Emily and Nina have in total?

_____

_____

Throughout this week, Peter read 12 stories. This is 4 stories more than he read last week. How many stories did he read last week?

_____

Luke solved 4 puzzles in 18 minutes. This is 4 minutes faster than it took for Alex to solve the puzzles. How long did it take for Alex?

_____

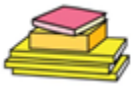

Daniel read 15 stories about traveling. He also read 16 stories about animals, which is 7 stories more than he read about sports. How many stories did Daniel read in total?

_____

_____

Michael was counting the number of steps in a staircase on the way to a class and he counted 14 steps. How many steps will Peter count if he goes back the same way?

_____

7

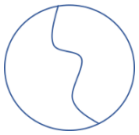

Solve.

X + 9 = 86

X =

X =

Check:

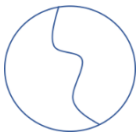

18 + X = 95

X =

X =

Check:

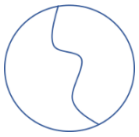

34 - X = 19

X =

X =

Check:

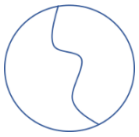

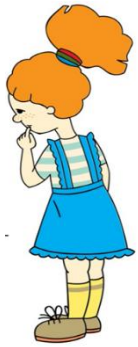

X - 16 = 7

X=

X=

Check:

8

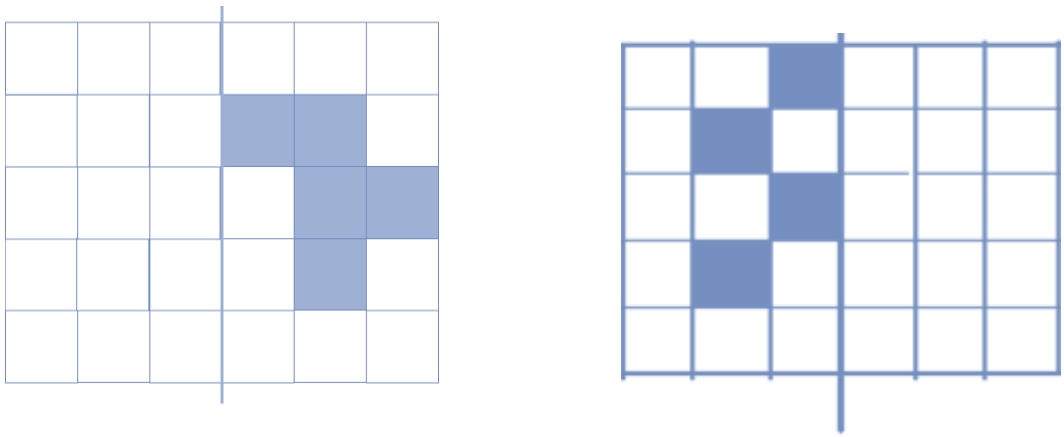

Add the mirror image of each figure.

9

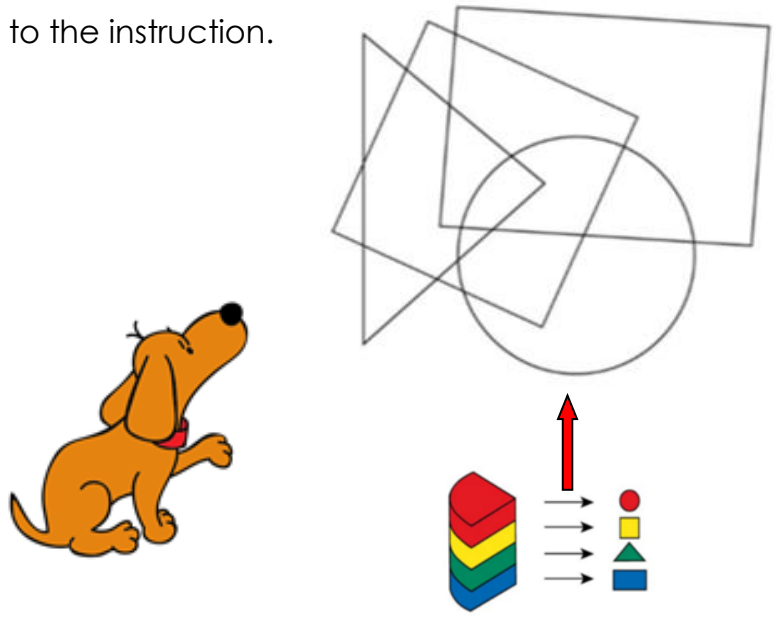

Color the shapes according to the instruction.

10

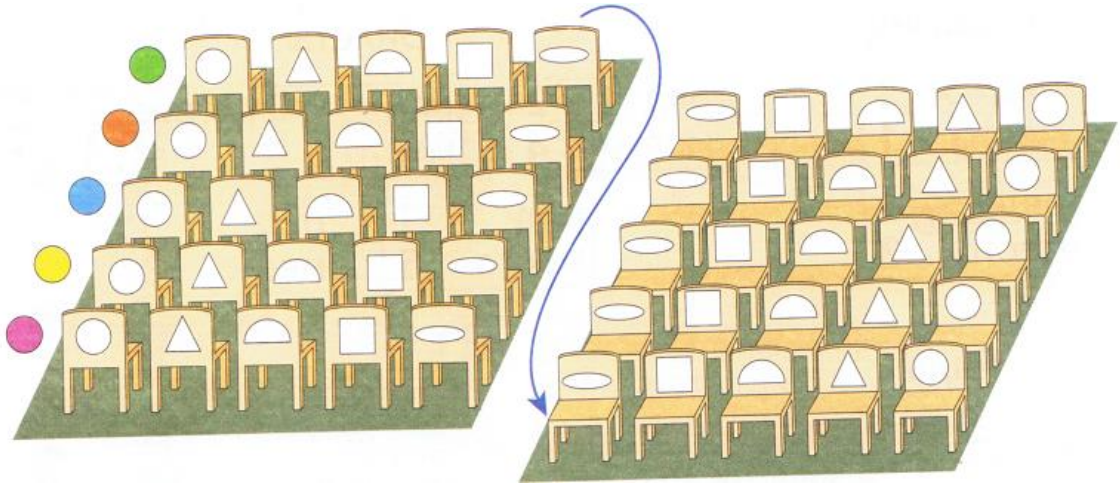

Find and **color only 5 seats** in the theatre according to the tickets below. Do the same on the second picture, where the theatre is turned around.

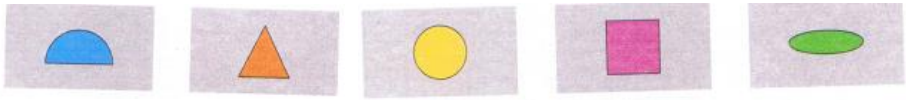

Tickets:

Complete the sitting chart. Mark the place where girls sit with red circles and those where boys sit with blue circles (see the example).

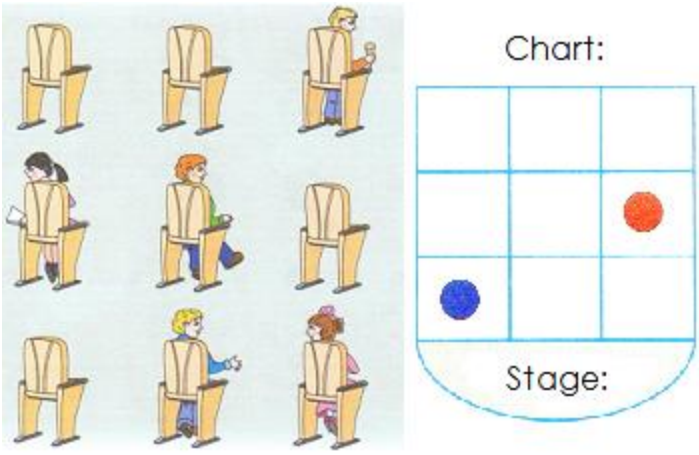

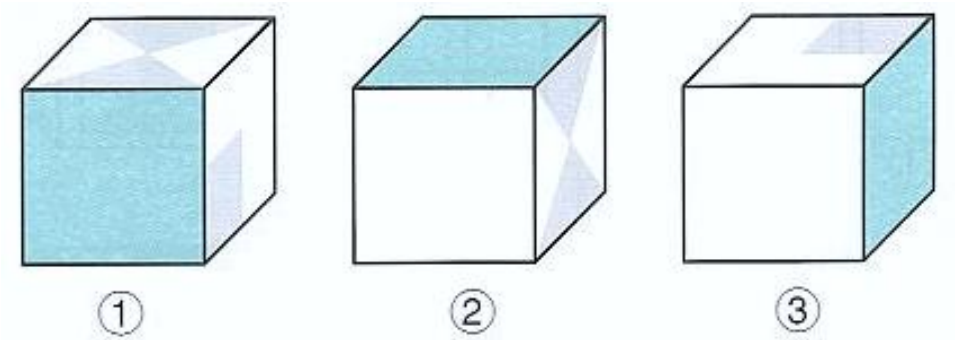

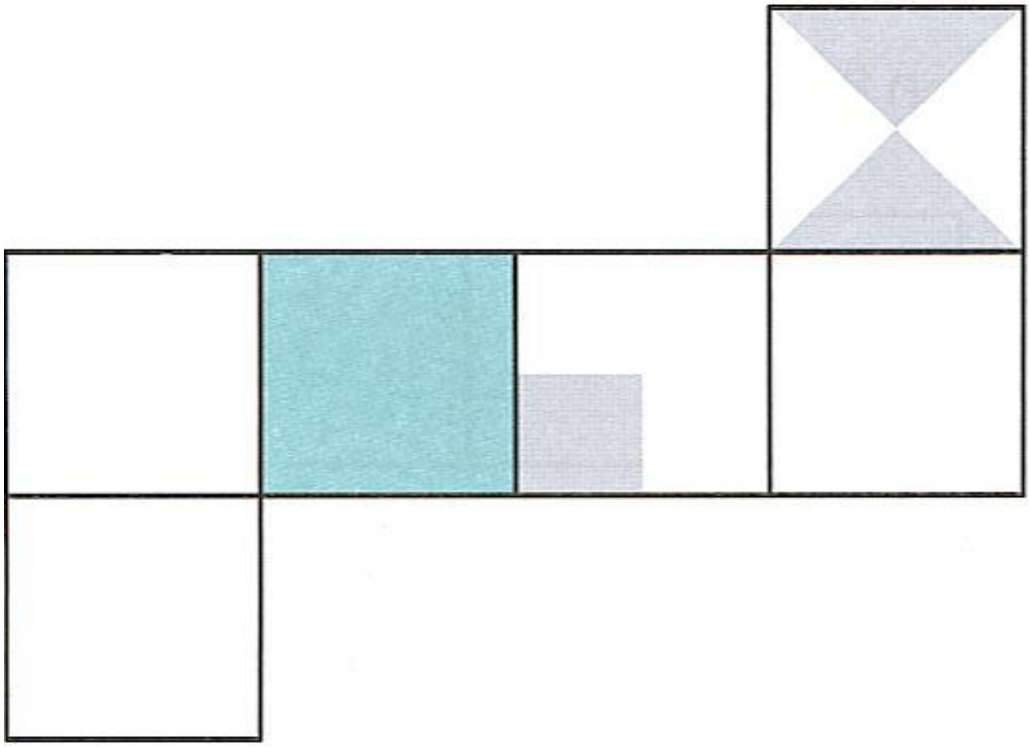

11

You can see 3 faces of the cube on picture 1. Finish the drawings 2 and 3 assuming that it is the same cube. If you have problem turning it in your head, cut out templates from this page, glue the cubes and try again ☺