Lesson 11. Homework

1 Color according to the instruction.

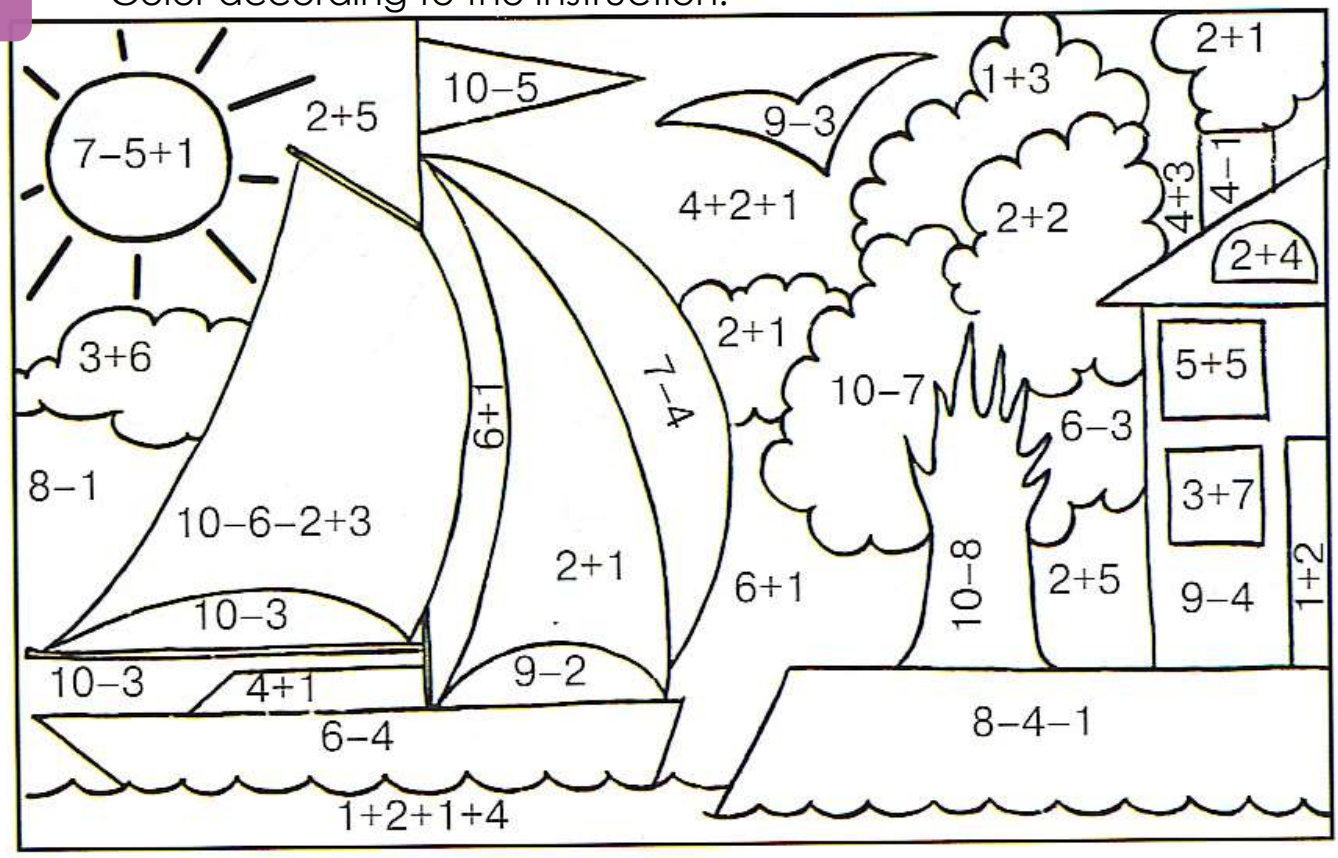

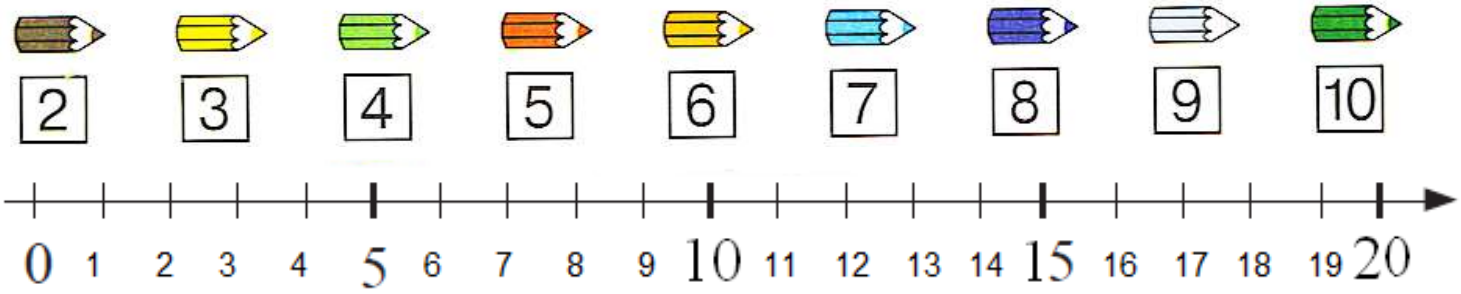

2 Add the mirror image of each figure.

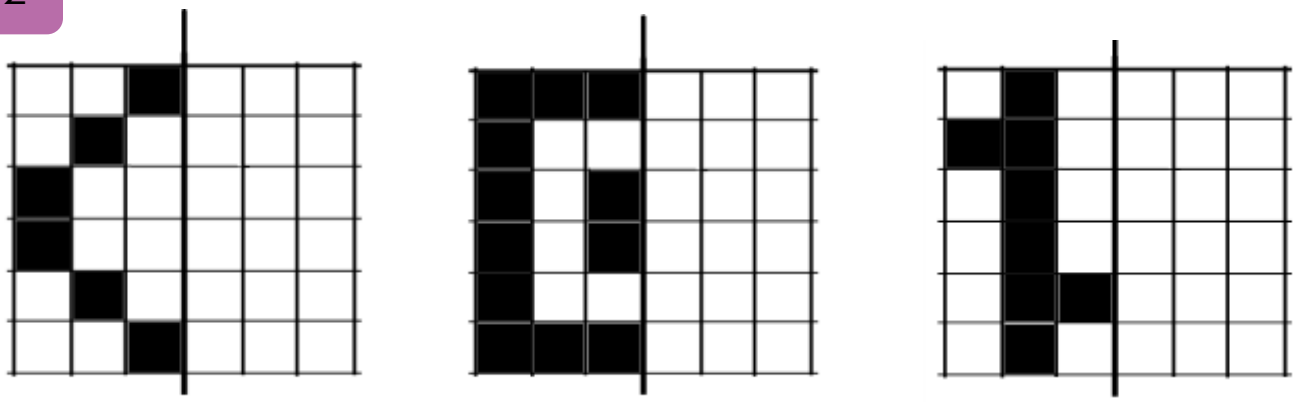

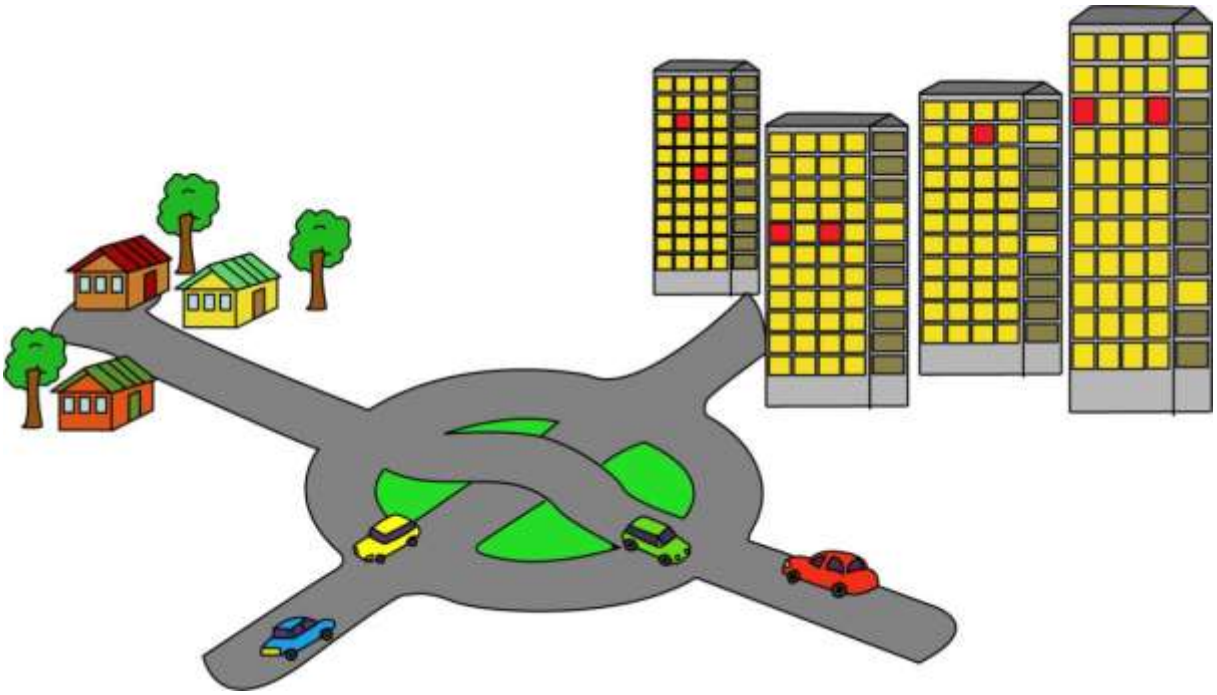

3 The red car has to go to the city. The blue car has to go to the village. The cars cannot intersect the other cars. Draw a line to show the path of the red and blue cars.

4 Solve the problems.

a) There are 6 pancakes on a plate. How many plates do we need to place 2 pancakes on each plate?

_____

b) An old woman was walking to the market. She met three men. Each man had 2 sons with him. How many people were walking to the market?

_____

c) Andrew is the same heigh as Steve, and Steve is taller than Peter. Who is shorter Andrew or Peter? (Draw the graph as we did in class).

_____

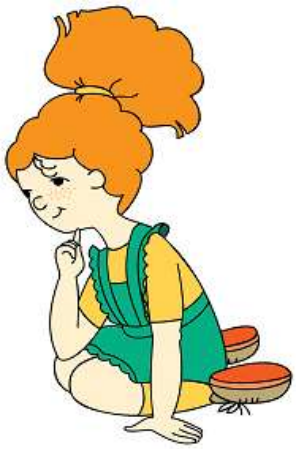

5 Draw the diagram and solve the equations for **x**.

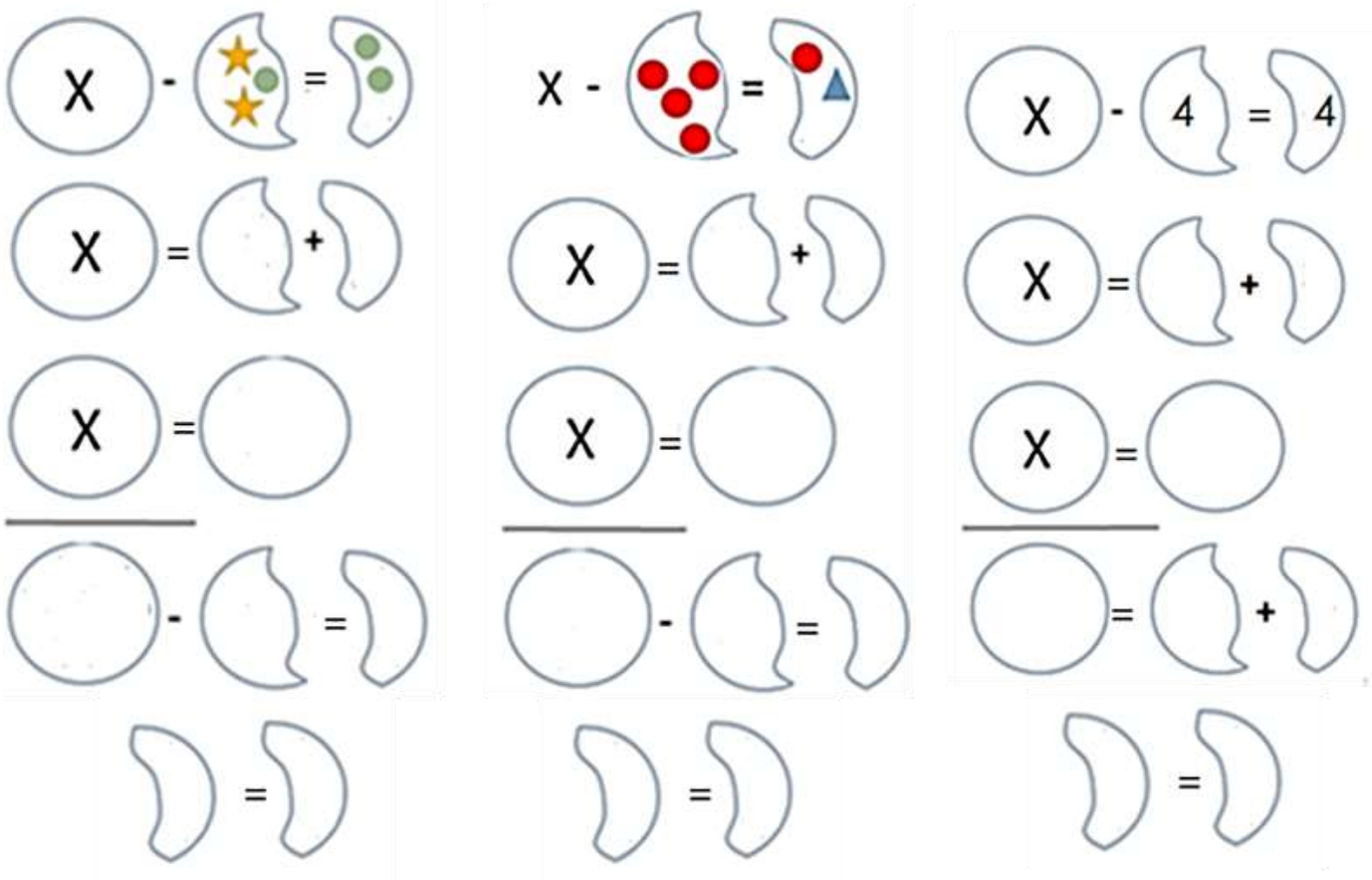

6 Find the addition pairs for numbers 11, 16, and 13.

11	16	13
5 + □	7 + □	5 + □
6 + □	8 + □	8 + □
□ + 7	6 + □	□ + 9
□ + 9	□ + 11	11 + □
□ + 8	□ + 9	□ + 7

7

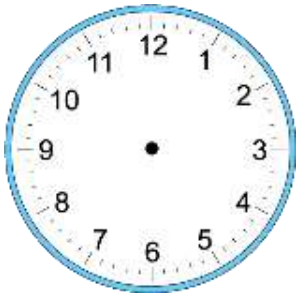

Draw the hands of the clocks below so they show the correct time.

3:00

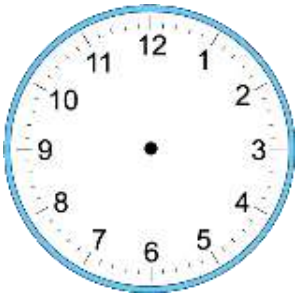

10:40

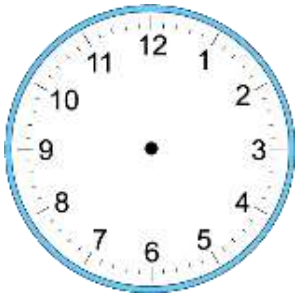

7:20

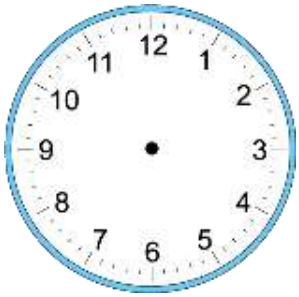

1:15

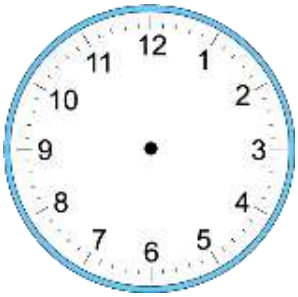

5:35

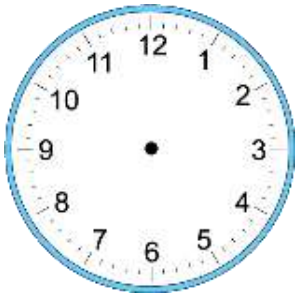

8:30

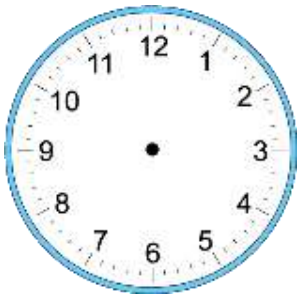

3:10

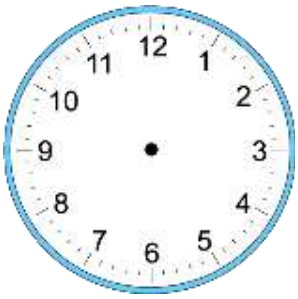

7: 45

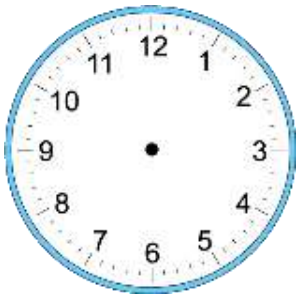

12:00

8

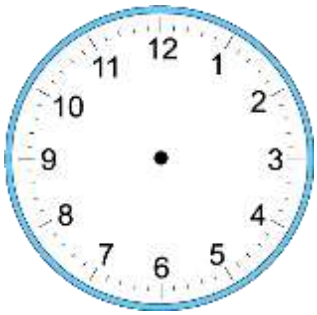

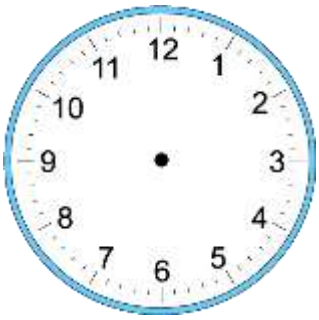

A math class starts at 10:00 am. If the class is 1 hour and 15 minutes, what time a clock will show at the end?

Class starts: _____ **Class end:** _____

9

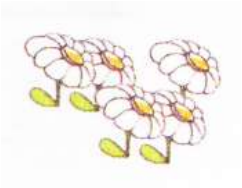

Mary drew a picture. There were 5 red flowers in her picture. Then she drew another picture. The second picture had 2 flowers <u>less than</u> the first picture. How many flowers did Mary draw in all?

1) _____

2) _____

Jeffrey and James had 9 fish in two aquariums. They moved 3 fish from one aquarium to another. How many fish in two aquariums now?

1) _____

2) _____

Tim, Victor, and Neal have 7 tangerines altogether. Tim has 2 tangerines; Victor has 1 tangerine more than Tim. How many tangerines does Neal have?

1) _____

2) _____

3) _____

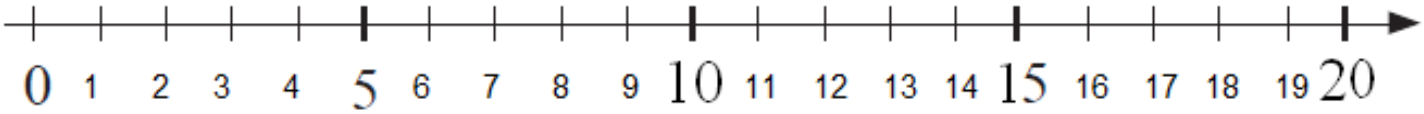

10

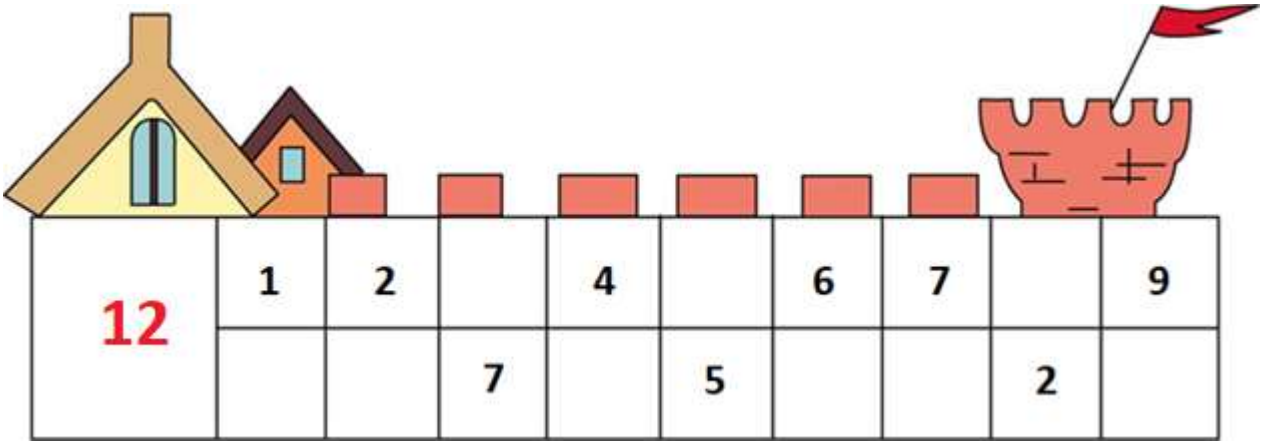

Write the pairs of numbers that sum up to 12.

11

Color in the circles so that

a) The red circle is under the yellow one;
b) The green circle is under the blue one;
c) He yellow circle is under the red one;
d) The blue circle is under the green one.

a)

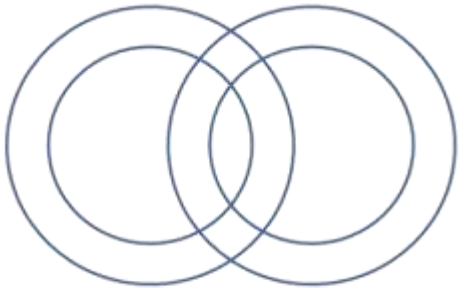

b)

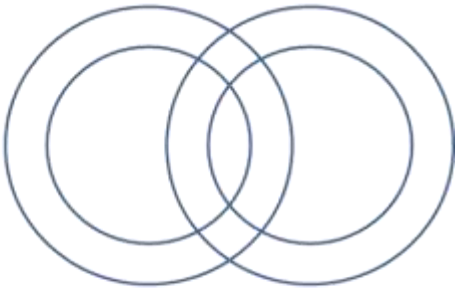

c)

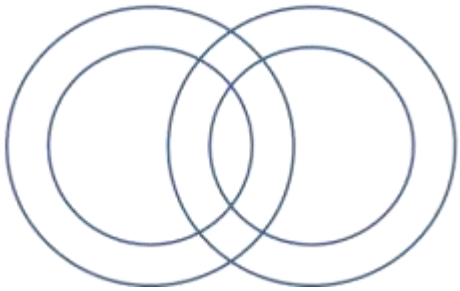

d)

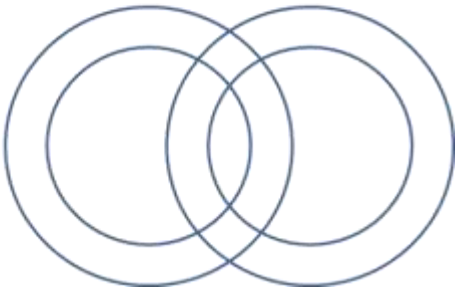

12

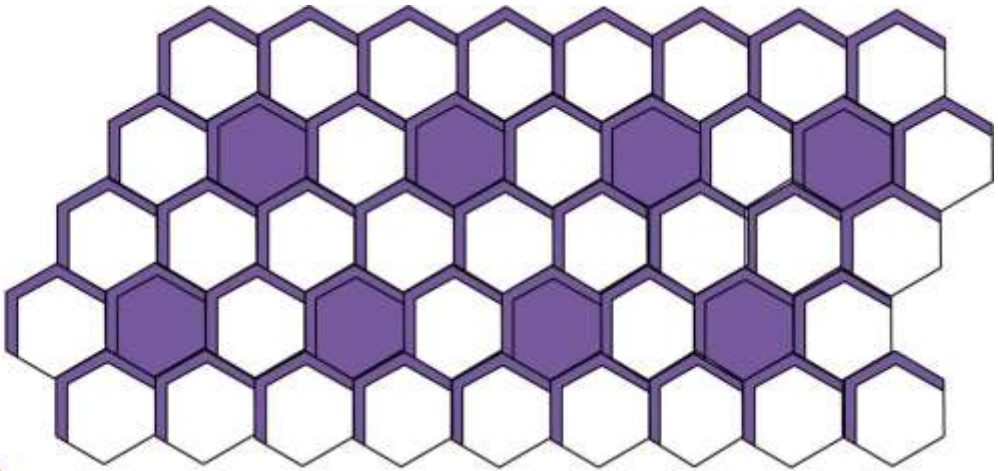

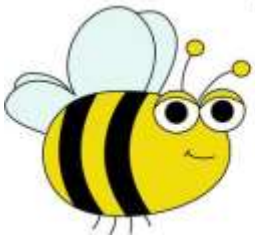

Fill out with numbers from 1 to 6 surround every yellow cell. Attention: the adjacent numbers cannot be the same.