Homework 25

1. Solve equations according to example:

$x \div 3 = 3$	*$x = 3 \times 3$*	*$x = 9$*	*Check: $9 \div 3 = 3$*
$3x = 12$	$x =$	$x =$	Check:
$6 \div x = 6$	$x =$	$x =$	Check:
$25 + x = 75$	$x =$	$x =$	Check:
$x - 36 = 36$	$x =$	$x =$	Check:
$7x = 63$	$x =$	$x =$	Check:

2. Solve each expression using the correct order of operations

$15 \div 3 + 2 \times 10 \div 5 \div 2 + 13 =$ _____

$28 - 28 \div 7 \div 2 \times 10 - 8 =$ _____

$9 \times 2 \div 3 - 9 \div 3 \times 2 =$ _____

3. Remove the parentheses and collect like terms (simplify) in each of the following:

a) $4(8 + 5) - 20 = 4 \times 8 + 4 \times 5 - 20 = 32 + 20 - 20 = 32$
b) $4(a + b) - a =$ _____
c) $4(a - b) - 2(a + b) =$ _____
d) $(c + d - e) + (c - d + e) =$ _____

4. The sum of the age of brother and sister is 20. The brother is 2 years older than his sister.

How old is the brother? _____

How old is the sister? _____

5. Compare using >, <, or =.

14×2 ☐ $14 + 14 + 14$	$a \times 2$ ☐ $a \div 2$	$12 \div c$ ☐ $18 \div c$
56×3 ☐ 56×8	$m \times n$ ☐ $n \times m$	$d \div 4$ ☐ $d \div 5$
25×4 ☐ 4×20	$b + b \times 7$ ☐ $b \times 8$	$y \div 1$ ☐ $y \times 1$
17×8 ☐ 7×17	$x \times 7 - x$ ☐ $x \times 6$	$z + 1$ ☐ $z \times 1$

6. Using a ruler, draw two intersecting rays [***DE)*** and [***AM)***. Then, draw a ray that intersects ray [***DE)*** but does not intersect ray [***AM)***.

7. On a square grip paper draw a rectangle 2 cm by 6 cm and find its perimeter - P. Then, draw a square with the same perimeter. Calculate the area for rectangle and for the square. What did you notice?

8.

a) How many cars can you build if you have 84 wheels?

b) How many hours are there in 660 minutes?

c) How many meters are there in 550 centimeters?

9.

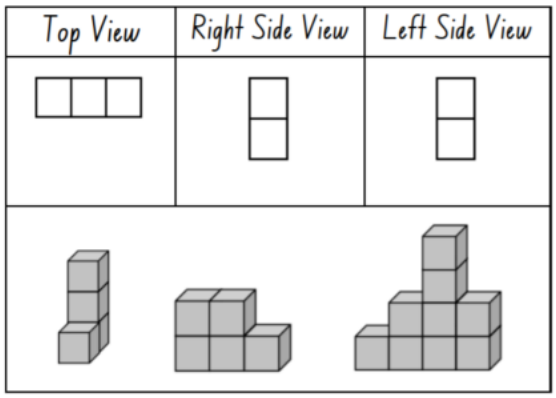

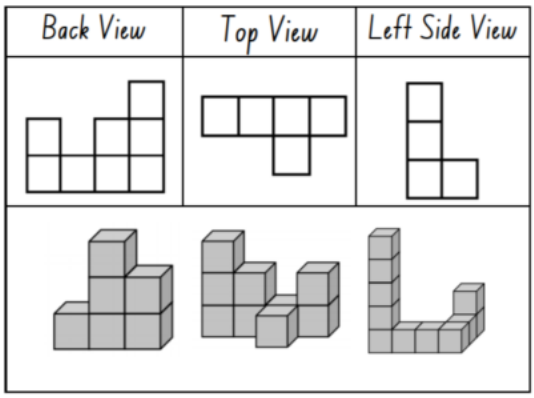

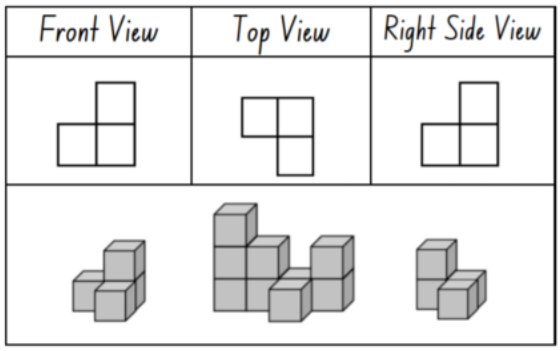

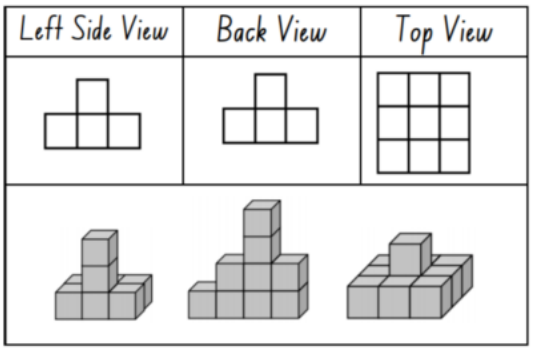

a) Look at the front, right side, left side, top and back view drawings. Match each one with a 3D object. Circle the matching 3D object.

b)

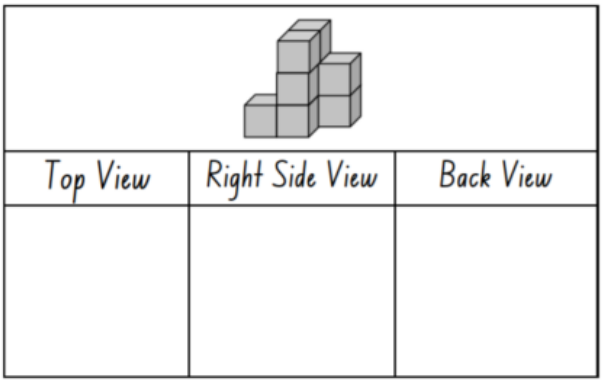

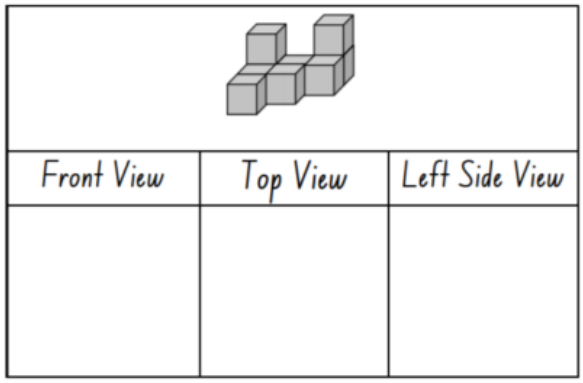

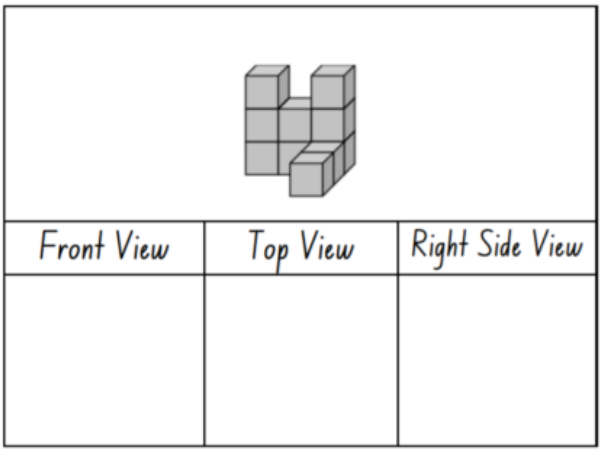

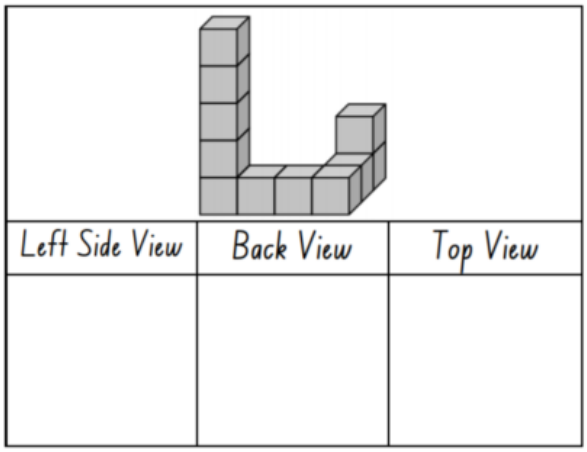

Look at these 3D objects. Draw some of the 2D viewpoints (from the front, right side, left side, top and back).

10.

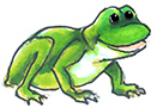

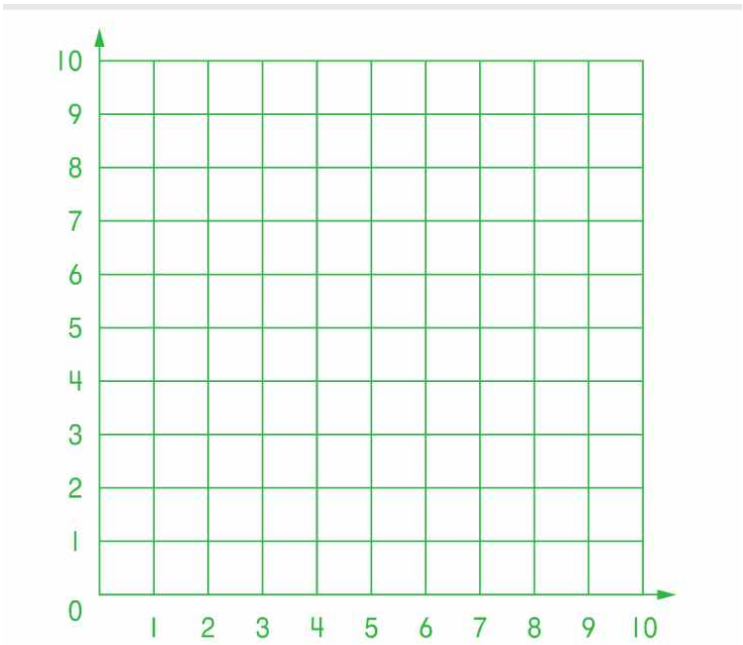

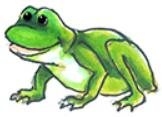

Dina is jumping from one blue dot to the next one (mark her stops with BLUE)

Ben is jumping from one red dot to the next one (mark her stops with RED)

DINA's path: (2,3) → (5,6) → (7,8) → (5,10)

BEN's path: (0,10) →(3, 8) → (7,7) → (5, 2)

Can you figure out the longest jump ?
Who made it?_____
From what point to what point?_____