Math Enrichment 4-5

Home Work 17

Problem 1

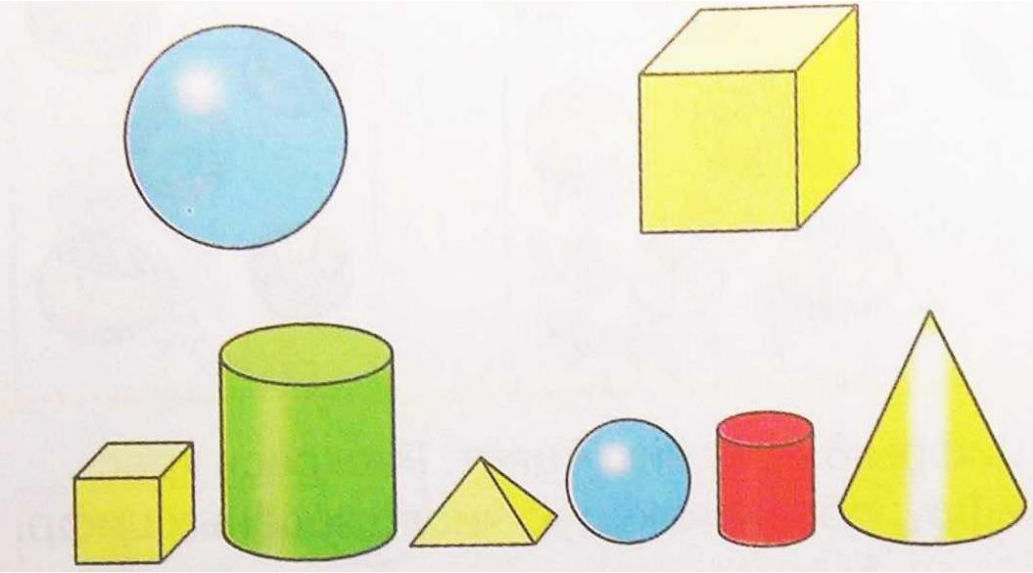

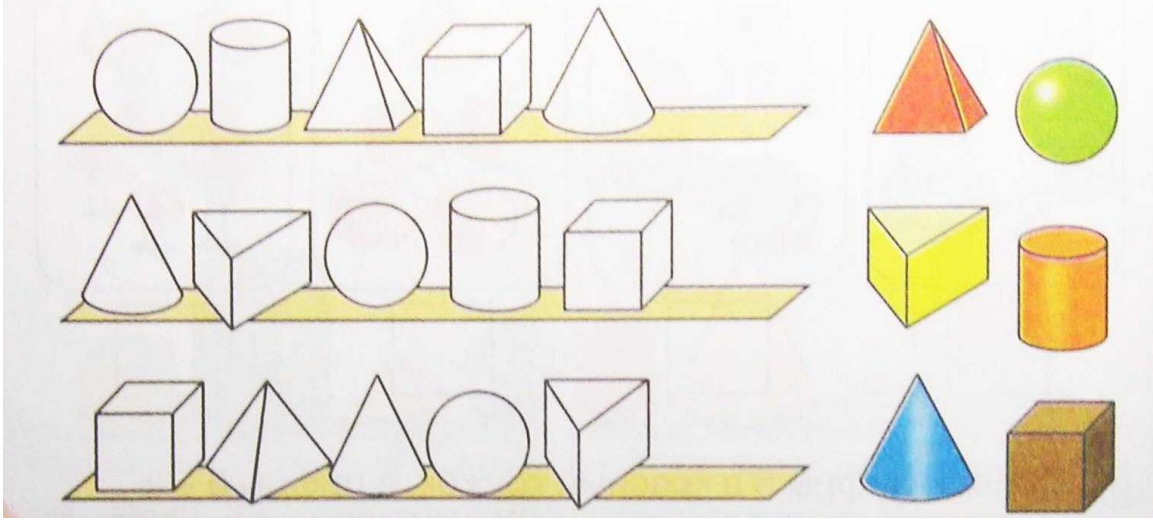

Choose one shape from the shapes in the bottom row that is different by color, shape and size compared to the sphere and cube and put it in between them.

6 different shapes are supposed to be on each shelf. Connect each shelf with the missing shape on the right. Color in all the shapes so they matched the shapes on the right.

Problem 2

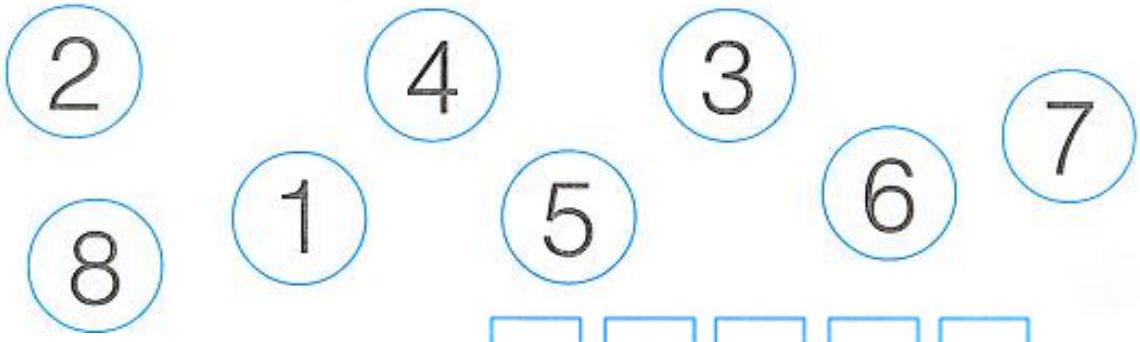

Color in yellow the circle with the number **7**

Write **7** in the boxes.

Count the objects in the picture and write the correct number in the boxes below each picture. Circle the picture with **7** objects.

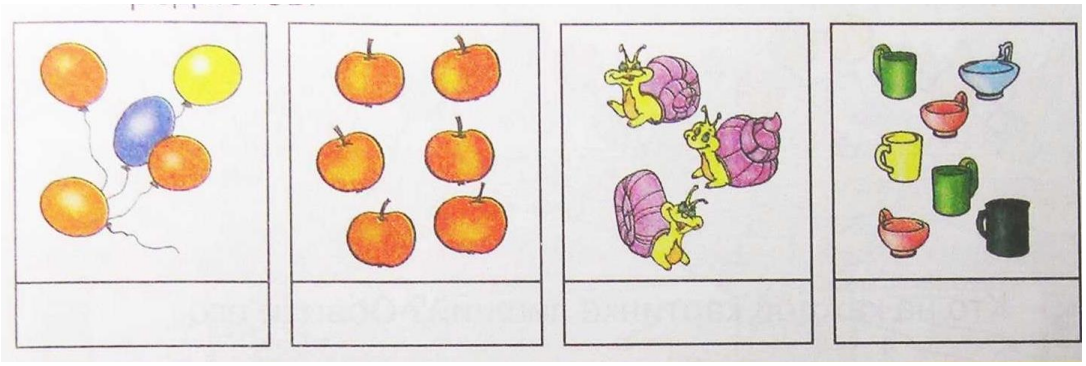

Use arrows to show how the numbers are increasing from 1to 7 and decreasing from 7 to 1.

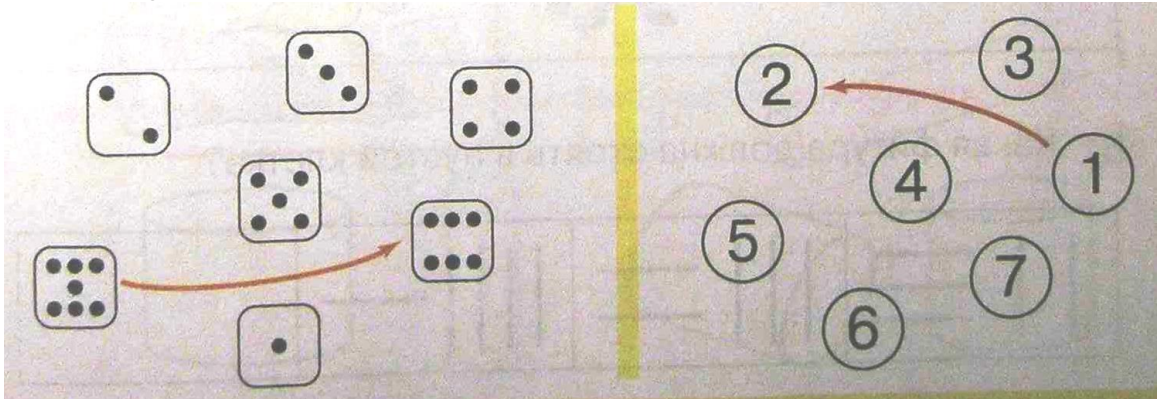

Problem 3 Count the circles from left to the right and color them in:

Four circles	○	○	○	○	○	○	○	○	○	○
Fourth circle	○	○	○	○	○	○	○	○	○	○
Seven circles	○	○	○	○	○	○	○	○	○	○
Seventh circle	○	○	○	○	○	○	○	○	○	○

Problem 4

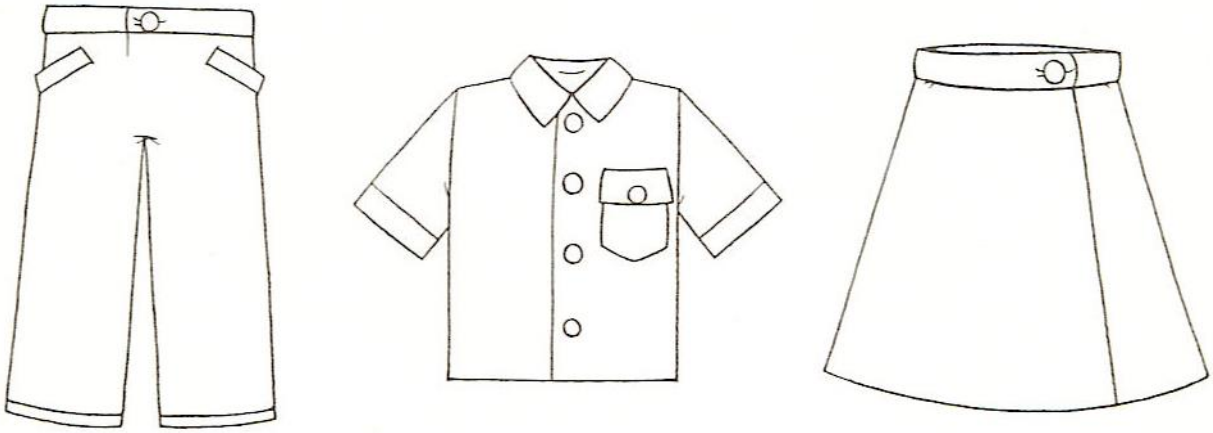

Color in neither the skirt nor the shirt.

Problem 5

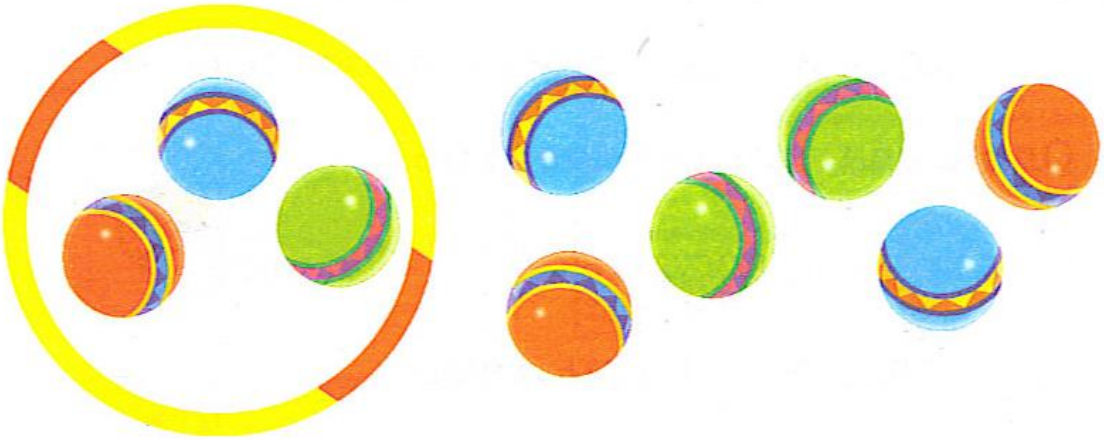

One hoop can only hold 3 balls. How many hoops do you need to put all the balls inside of them? Draw the hoops.

Problem 6

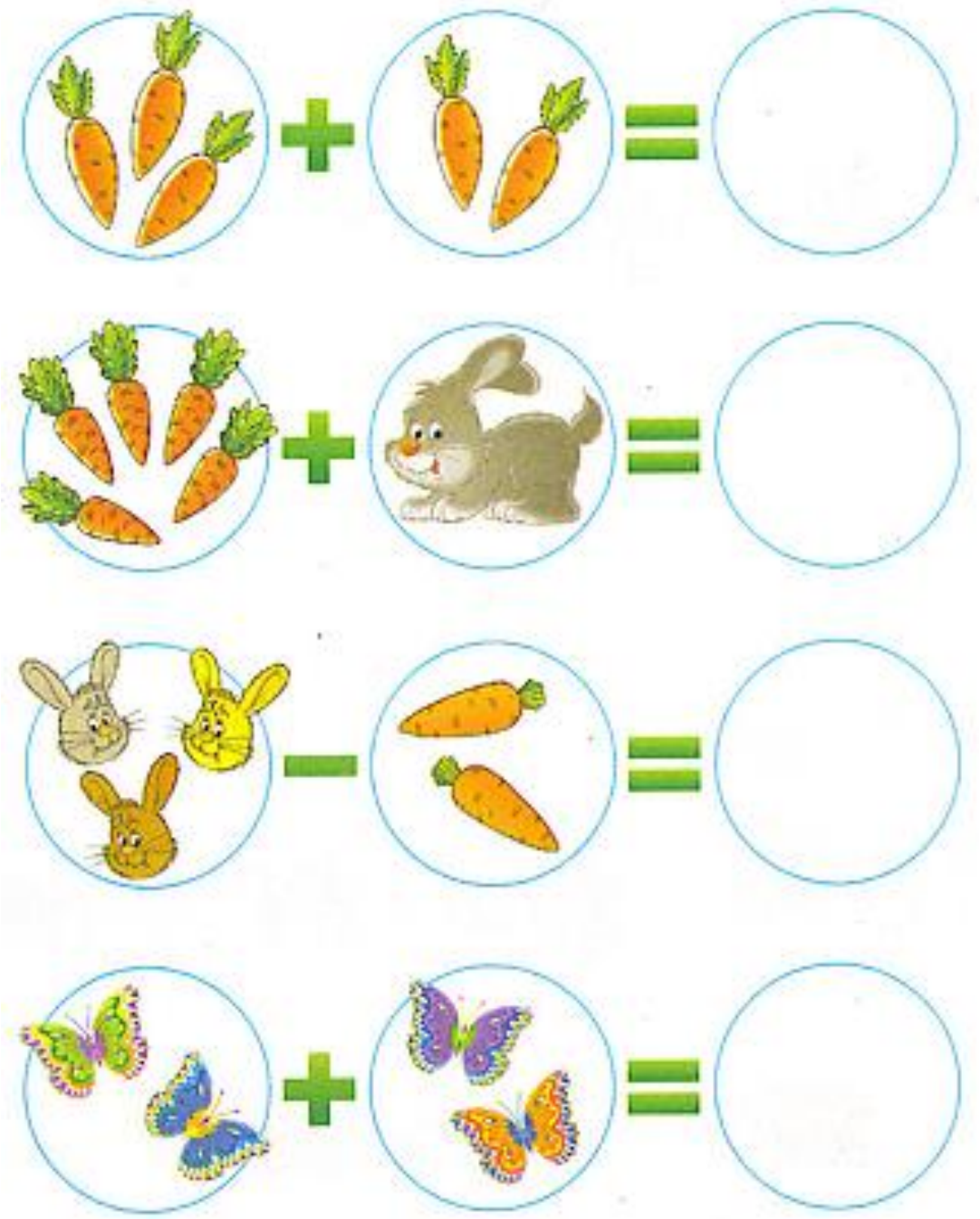

Draw the answer only for the problems that have a logical solution. Why can't some of these problems be solved?

Problem 7

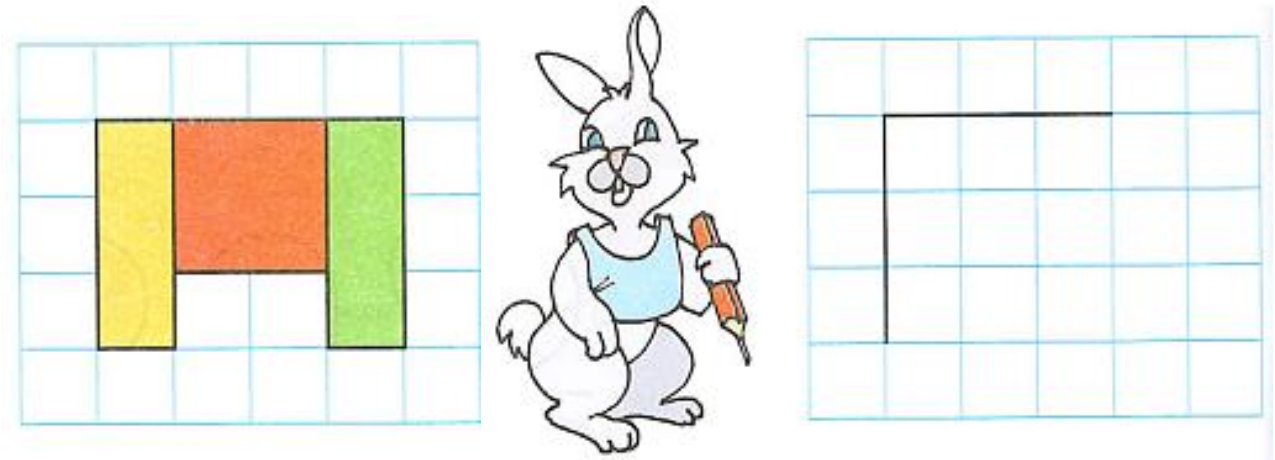

Make the two drawings look exactly the same.

Problem 8

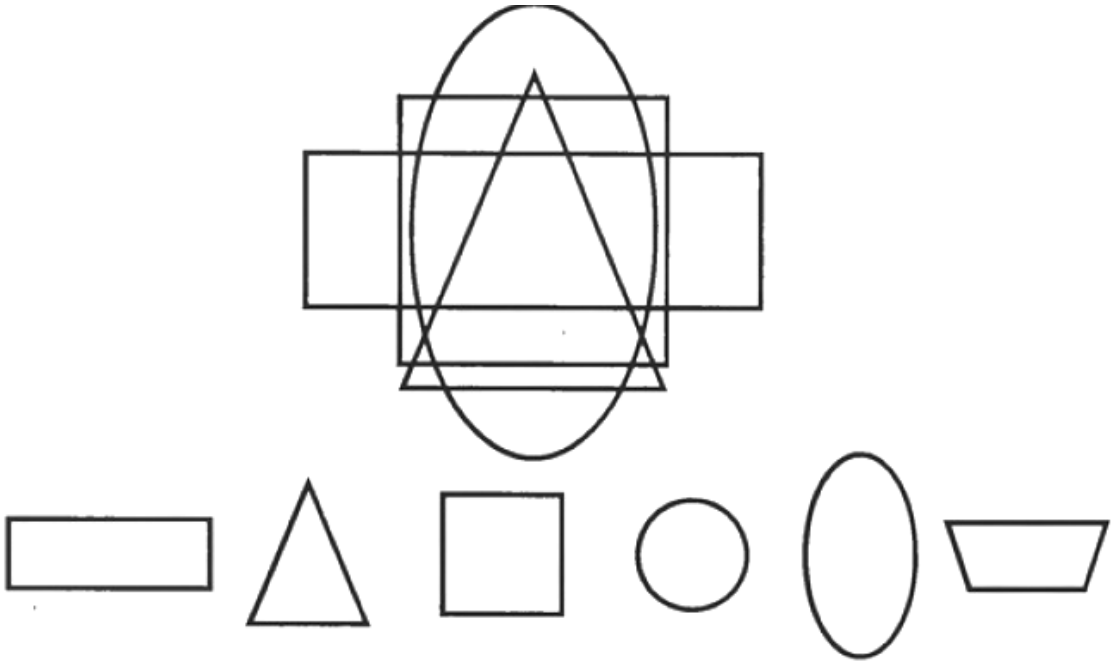

In the row below, only color in the shapes that you can find in the puzzle.