Math Enrichment 4-5

Home Work 15

Problem 1 Circle the objects that have a cone shape.

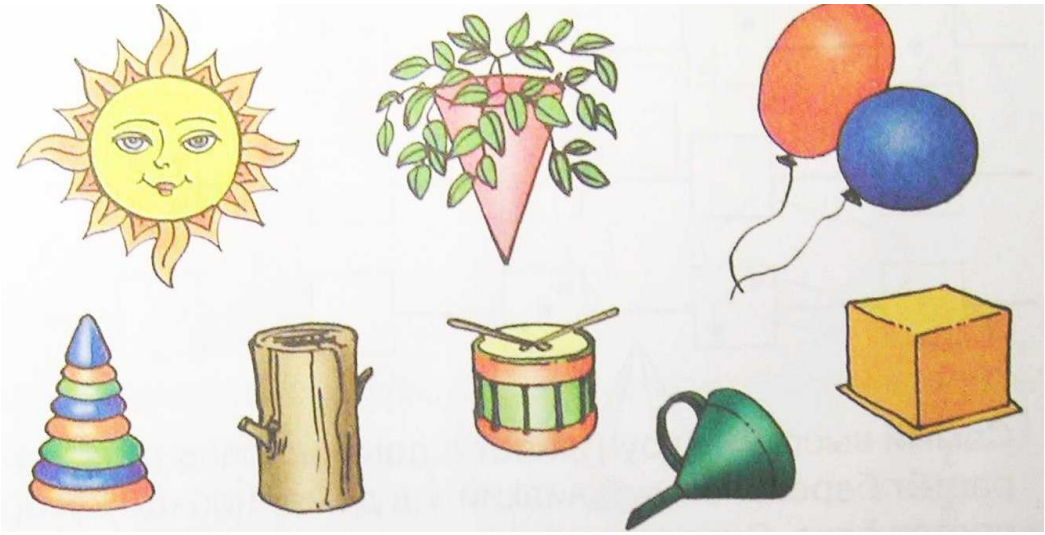

Find the missing face.

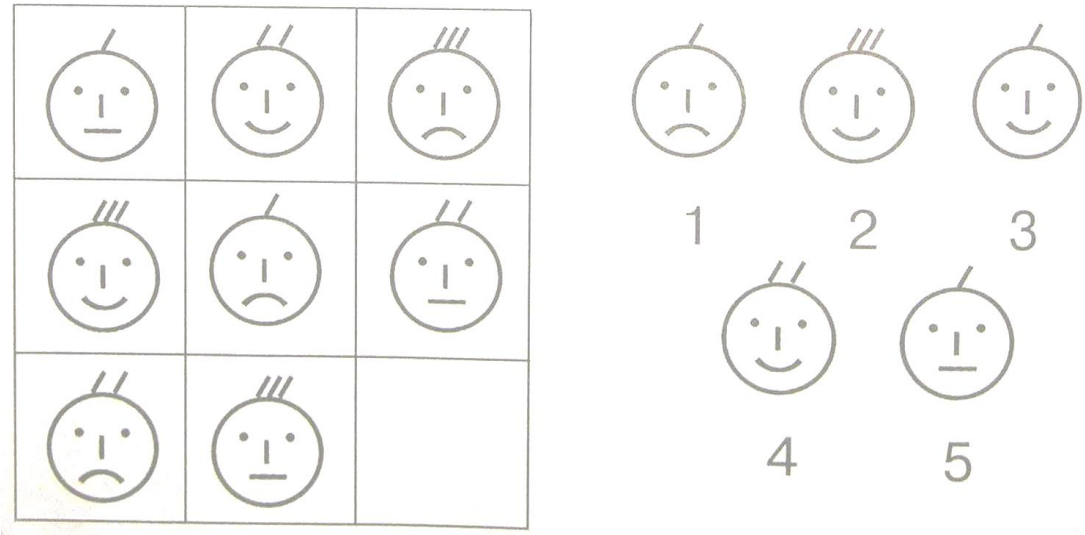

Color in the beads according to the pattern.

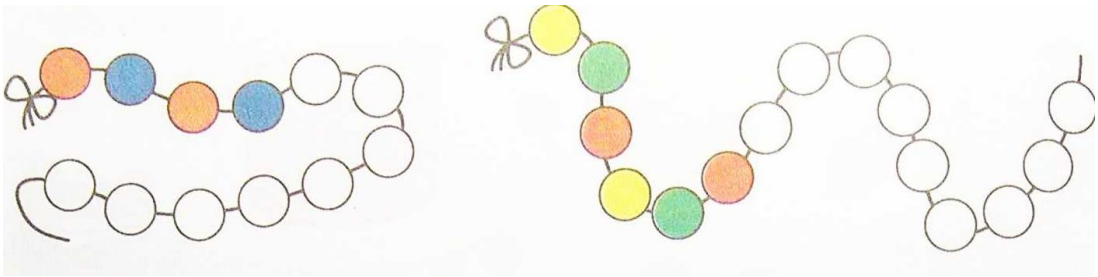

Problem 2

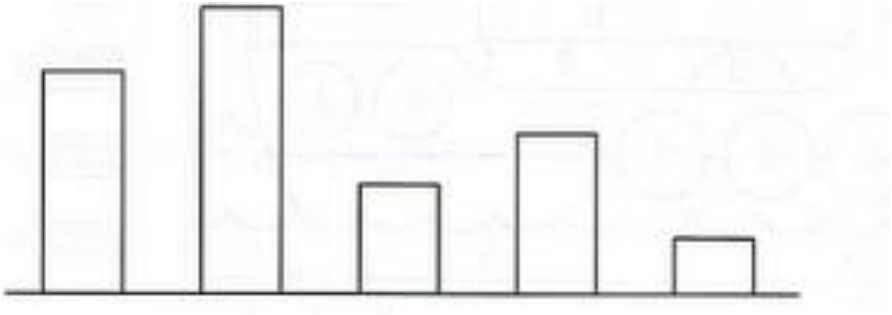

Color the tallest tower red. Color in the next tallest tower, yellow. After the tallest and the next height - in green. Color in the shortest tower orange. Color in blue the tower is between green and red.

Problem 3

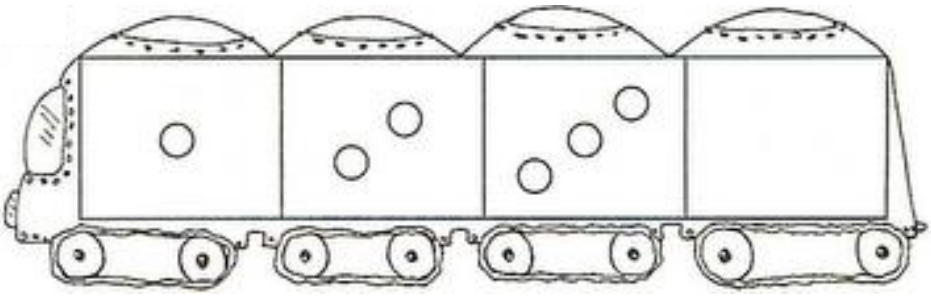

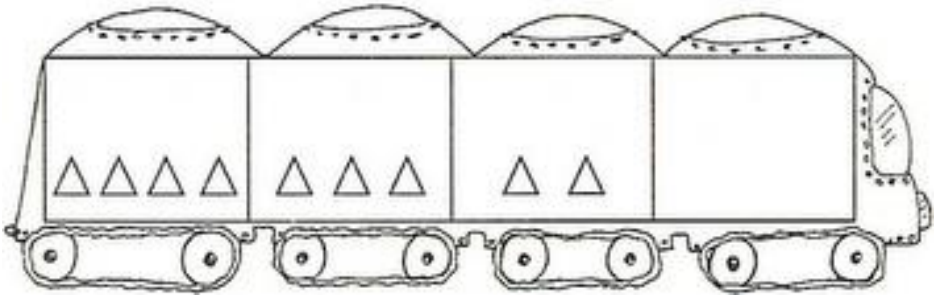

Look at the pattern. Draw the shapes that are missing in the train-car.

Problem 4

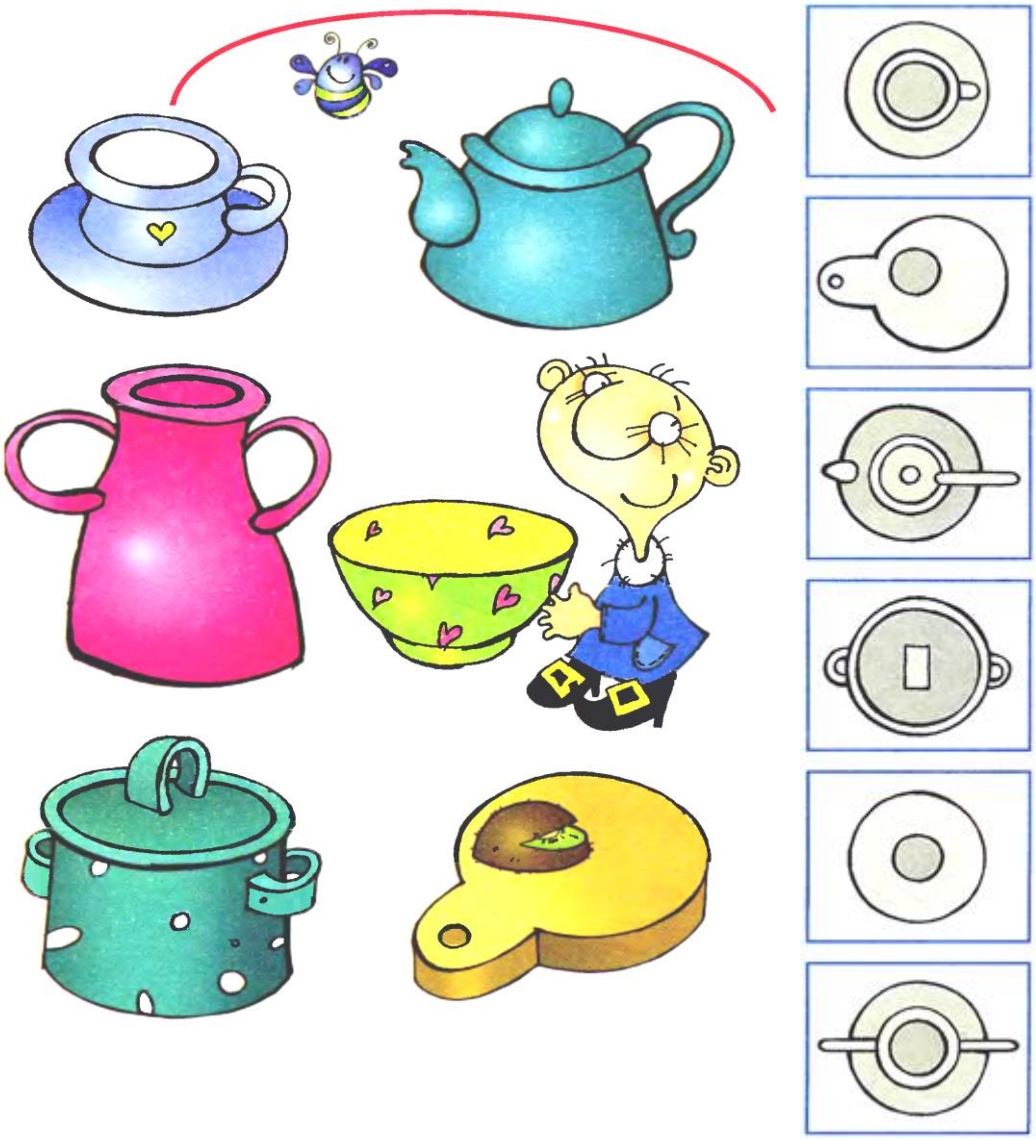

How do these objects look like from the top? What are their photos?

Problem 5

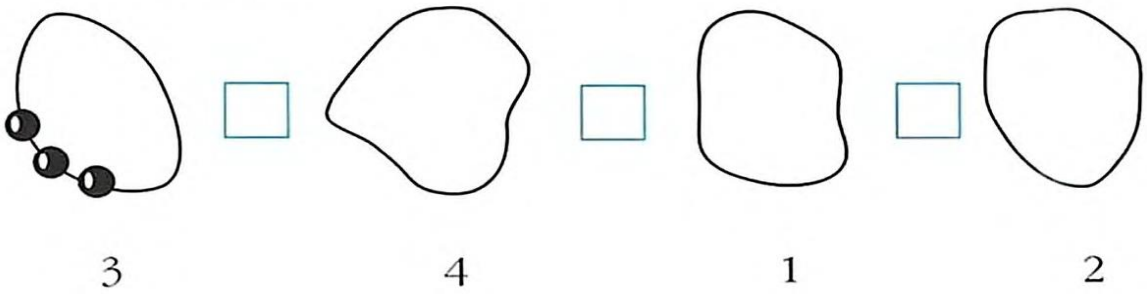

Draw the same amount of beads as the number under each string. Compare the beads and put in the correct signs **> or <**

Problem 6

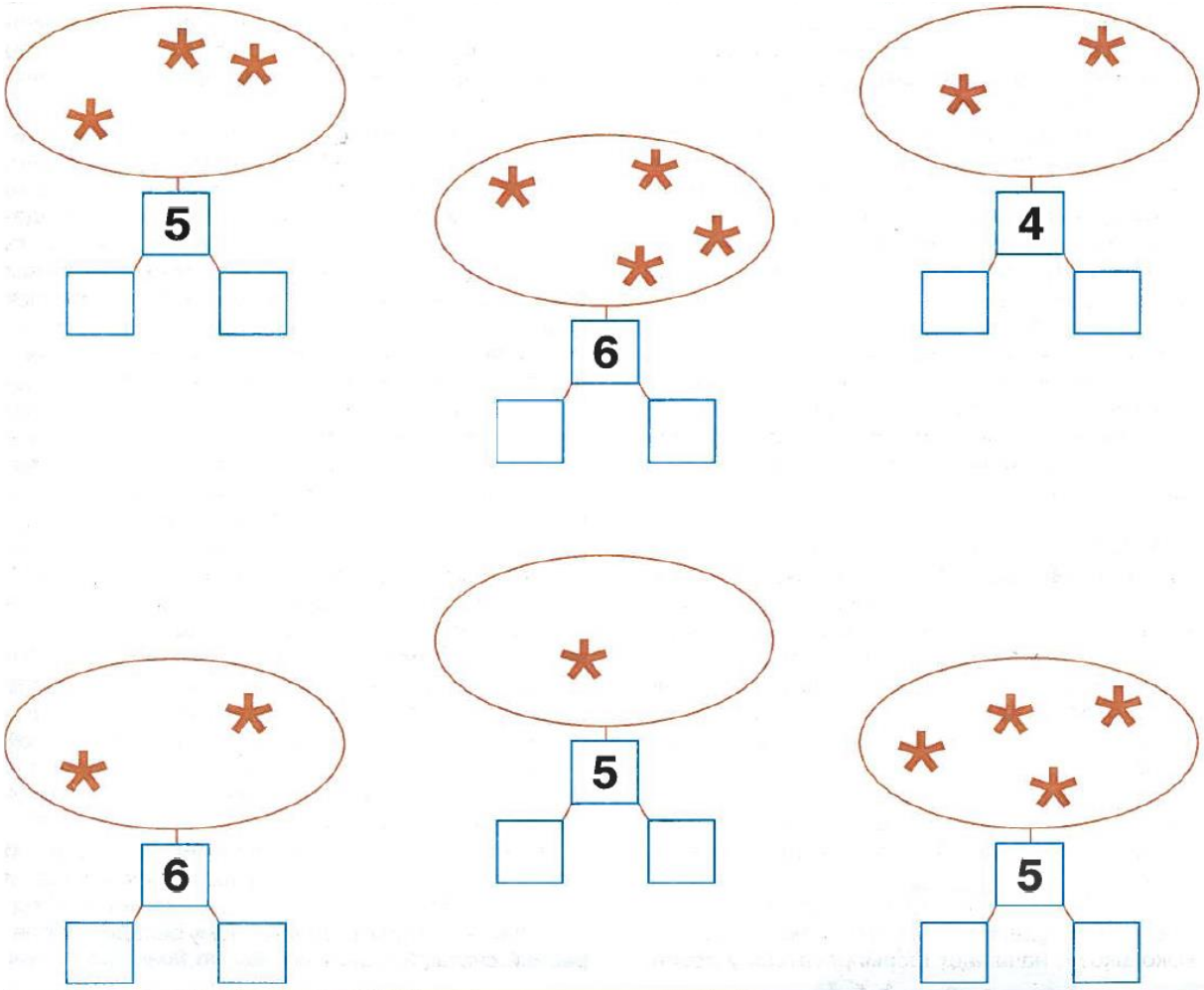

Fill out the empty boxes.

5 — IS 3 + ☐	5 — IS 2 + ☐	5 — IS 1 + ☐
6 — IS 2 + ☐	6 — IS 1 + ☐	3 — IS ☐ + ☐
4 — IS ☐ + ☐	6 — IS 3 + ☐	6 — IS 4 + ☐
4 — IS ☐ + ☐	6 — IS ☐ + 2	6 — IS 5 + ☐

Add (draw) more blue stars into the windows to get the number in the boxes.
Write the number of red and blue stars in the empty boxes.

Problem 6

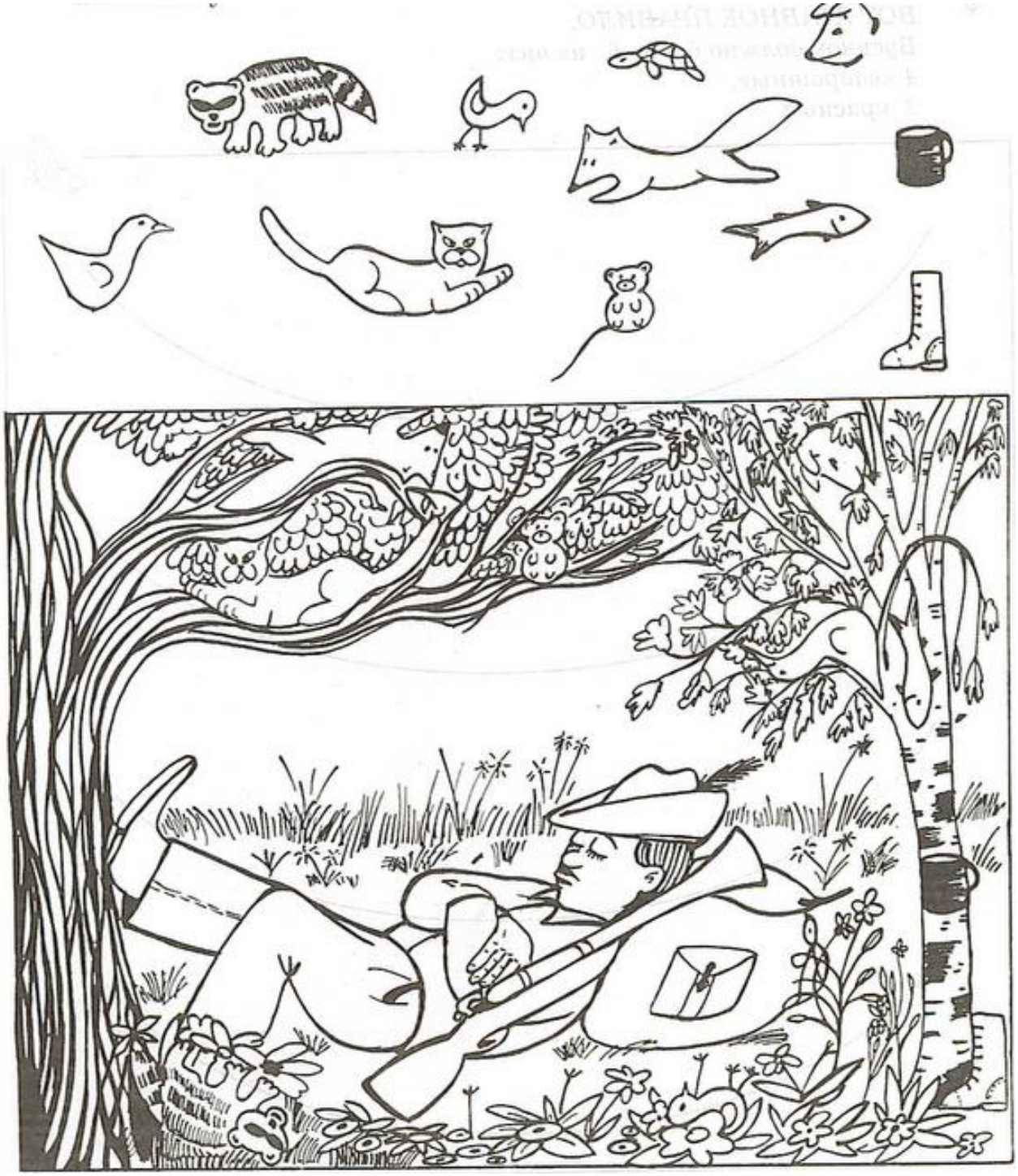

Spot all these objects in the picture.