Math Enrichment 4-5

Home Work 6

Problem 1

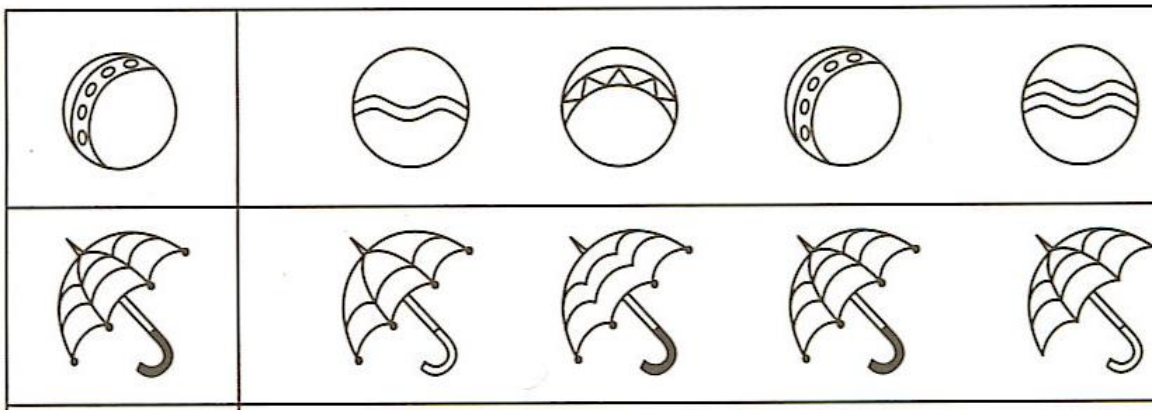

Matching game.
Find the same object as the first one in each row and circle it.

Problem 2

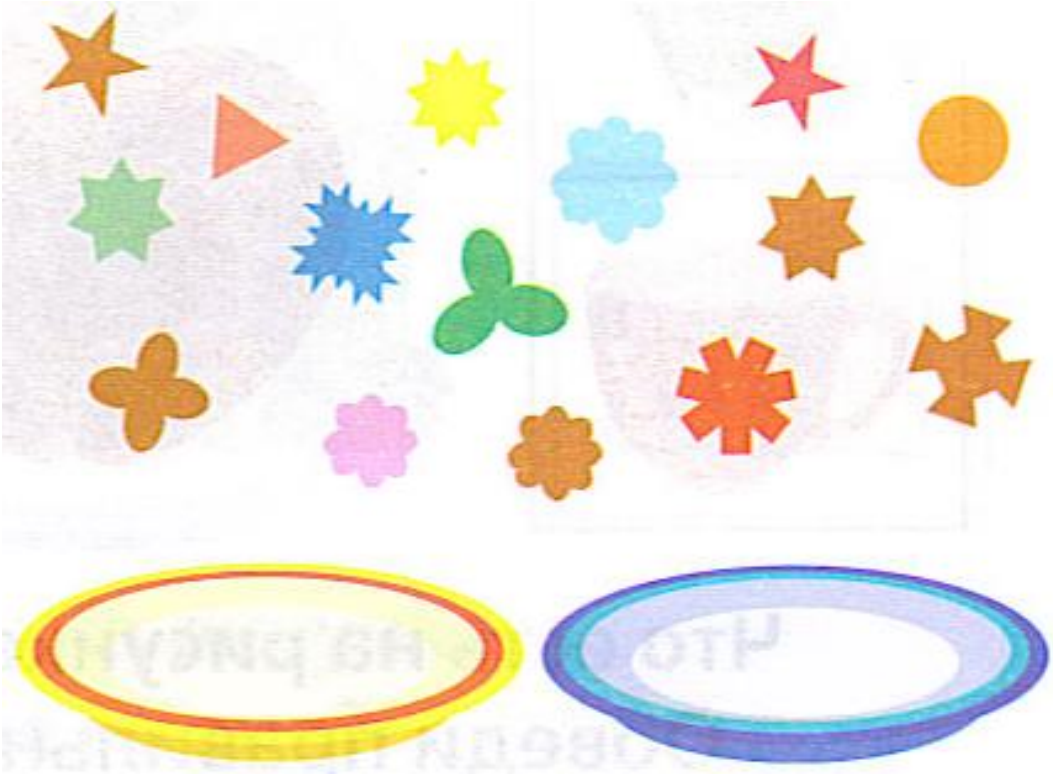

Put all the brown ornaments on the yellow plate. Put the rest of them on the blue plate. Do it by connecting them with lines.

Problem 3

Count the objects. Color in only the number that matches the number of objects on each picture.

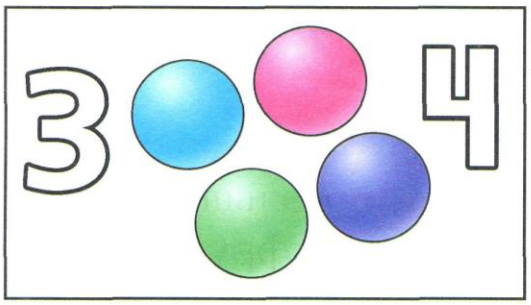

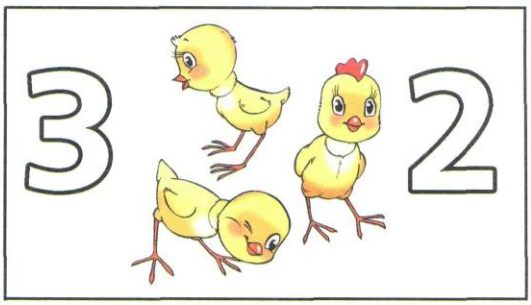

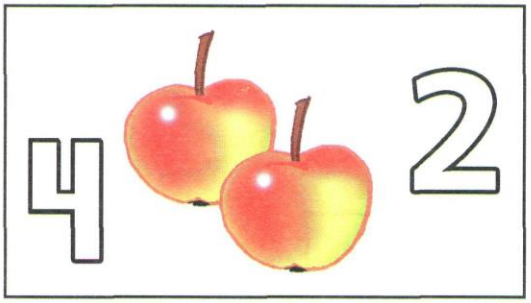

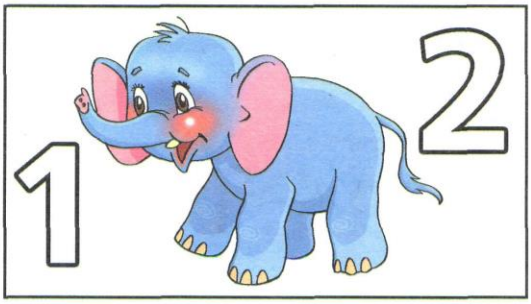

Trace **4** and finish the pattern.

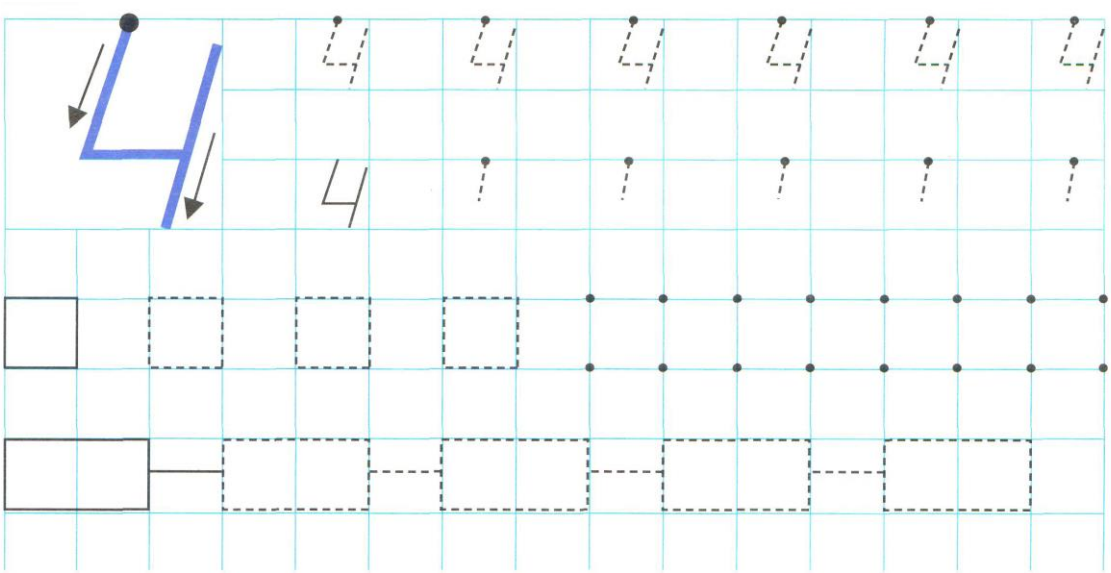

Problem 4

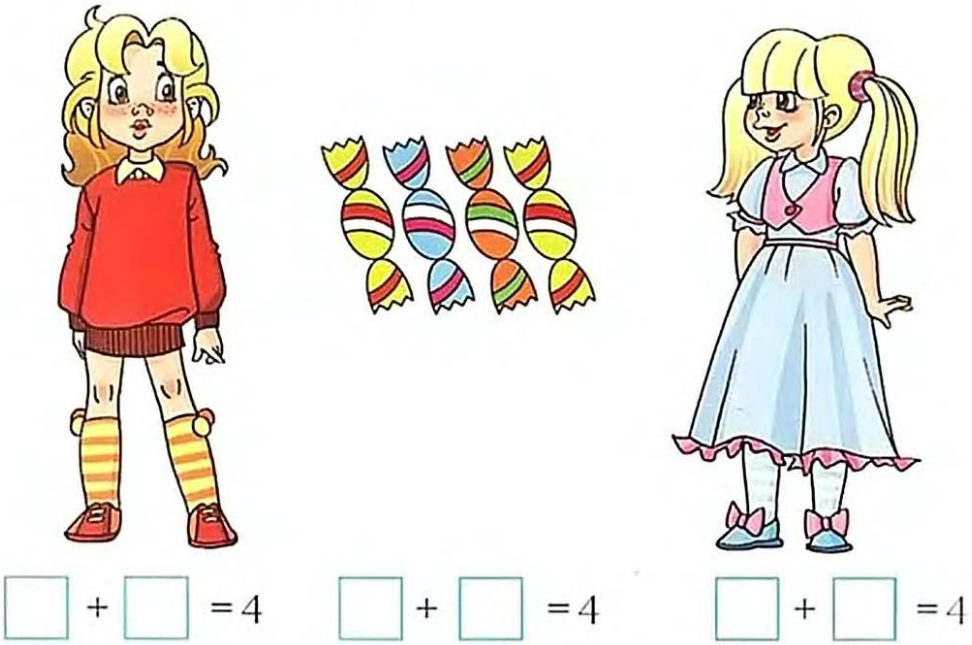

Split 4 candies amongst the 2 girls. Write all possible ways you can split the candies in the boxes below. (You can try this with real candies.)

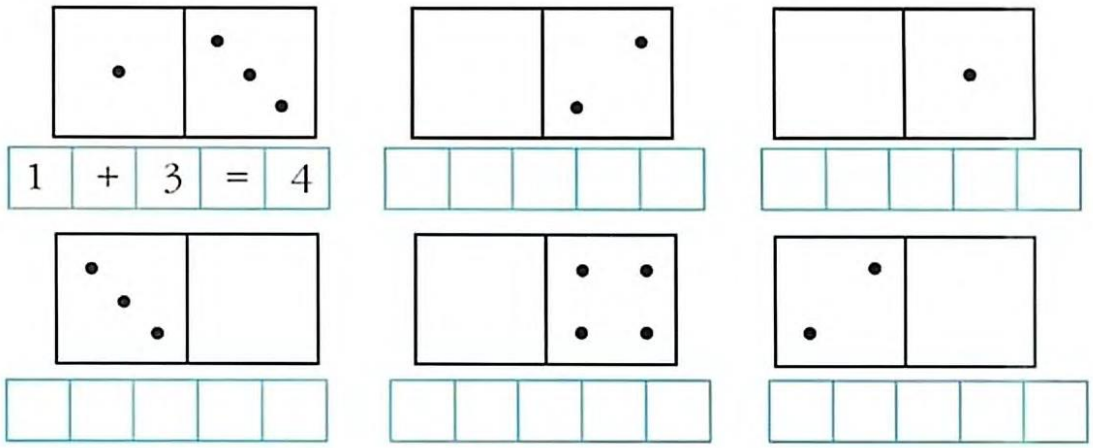

Look at the dominos.

Add (draw) dots on each domino to get 4. Count and write each expression in each one of the blue boxes.

Problem 5

Match the row of pumpkins to each given number (draw a line). In the empty space next to each number, try to write the same number.

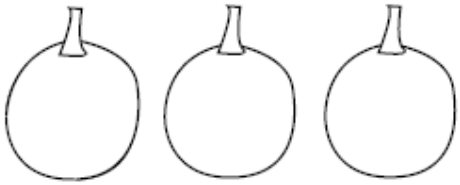	0	
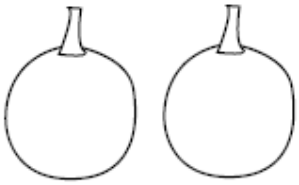	4	
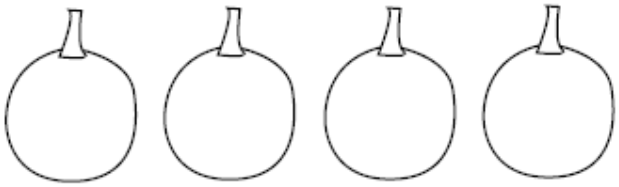	6	
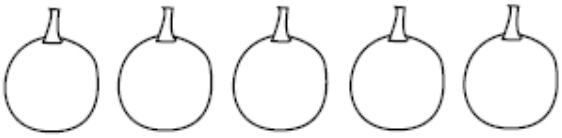	3	
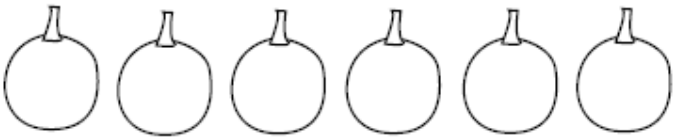	2	
	5	

Problem 8*

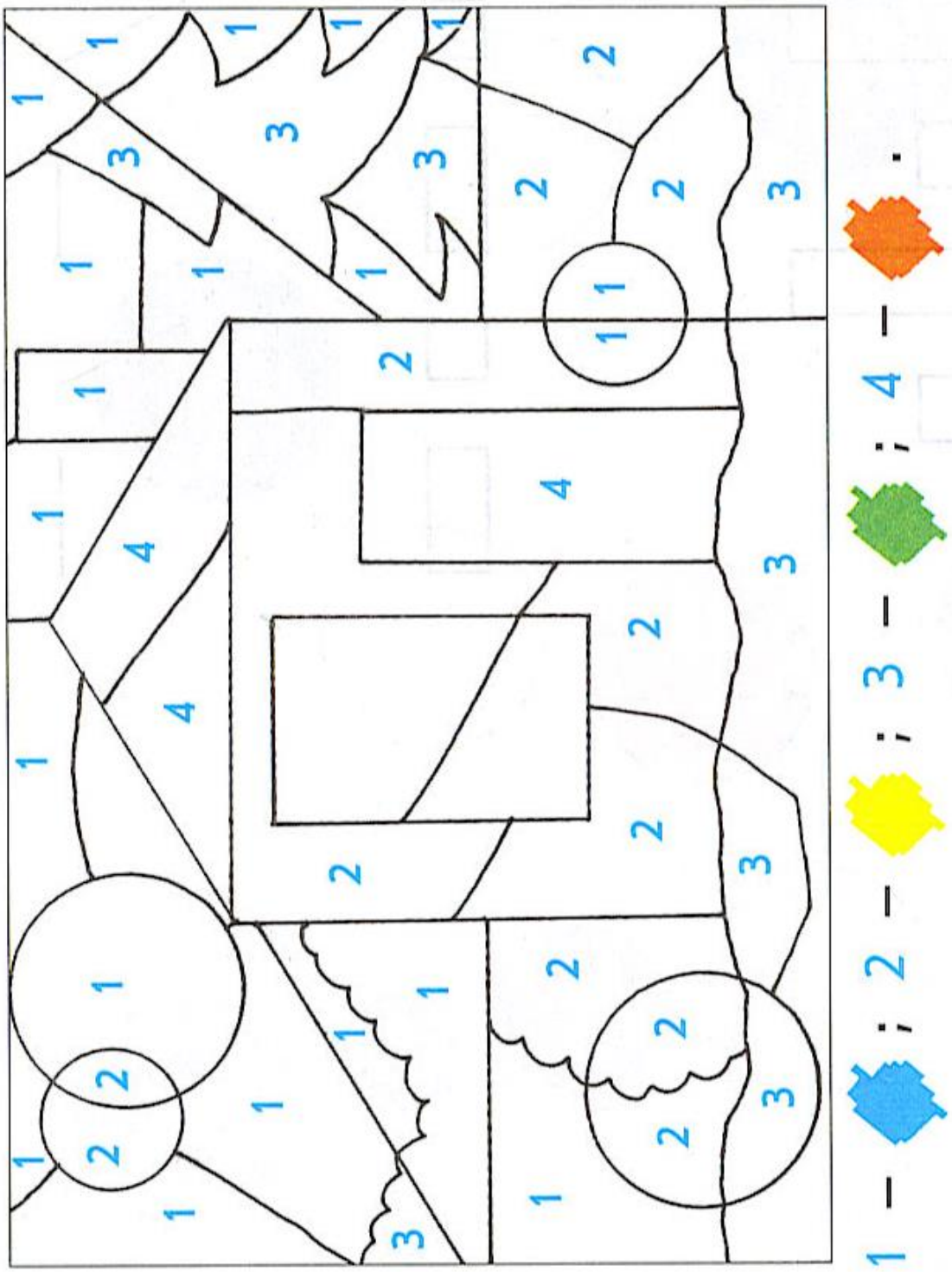

(optional)

Color in the picture according to the color scheme.