# Homework

## 1

Calculate and use the numbers to decipher the characters from the R. Kipling's Junale Book.

| | | | | | |
|---|---|---|---|---|---|
| S | 29+1 | E | 5+45 | Y | 37+3 |
| K | 8+52 | O | 71+9 | R | 12+6 |
| M | 86+4 | T | 36-4 | N | 7+63 |

| | | | | | | |
|---|---|---|---|---|---|---|
| 90 | 80 | 70 | 60 | 50 | 40 | 30 |
| | | | | | | |

Decipher the name of a famous folklore traveler.

| | | | | | |
|---|---|---|---|---|---|
| A | 20-3 | S | 60-8 | D | 30-9 |
| I | 70-2 | B | 40-7 | L | 10+4 |
| N | 90-5 | O | 50-1 | R | 80-6 |

| | | | | | |
|---|---|---|---|---|---|
| 52 | 68 | 85 | 33 | 17 | 21 |
| | | | | | |

the

| | | | | | |
|---|---|---|---|---|---|
| 52 | 17 | 68 | 14 | 49 | 74 |
| | | | | | |

## 2

Fill in the diagram for the equations, solve them, and check your answers.

| | | | | | | | |
|---|---|---|---|---|---|---|---|
| x | - | 2 | 2 | = | 5 | | |

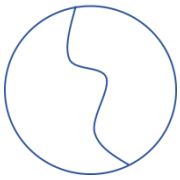

| | | | | | | | |
|---|---|---|---|---|---|---|---|
| 2 | 8 | - | x | = | 1 | 2 | |

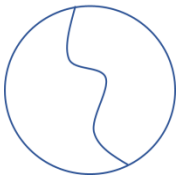

## 3

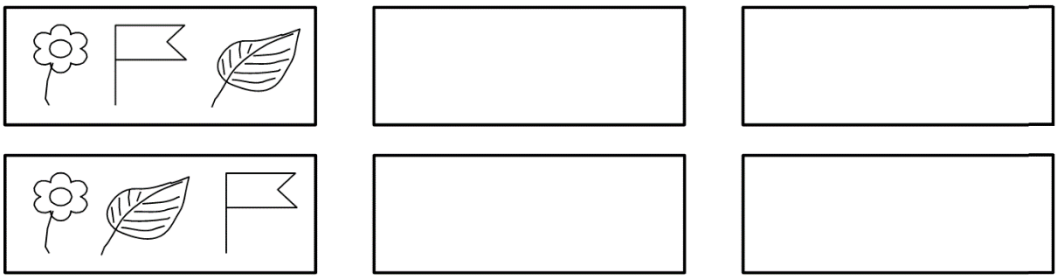

Arrange the items on the shelves in different ways.

## 4 Find the result without calculations:

67 + 29 – 29 = ____

67 + 29 – 29 – 54 + 54 = ____

54 – 47 + 47 = ____

54 – 47 + 47 + 81 – 81 – 49 + 49 = ____

28 + 69 – 69 = ____

28 + 69 – 69 – 17 + 17 + 53 – 53 = ____

## 5 Find the inverse operations when possible, cross out the operations that can't be inverse:

**Operation:** to put on shoes **Inverse:** _____

**Operation:** to break a toy house **Inverse:** _____

**Operation:** to cut a water melon **Inverse:** _____

**Operation:** to turn on the TV **Inverse:** _____

**Operation:** to fry an egg **Inverse:** _____

**Operation:** to put a cat in a cage **Inverse:** _____

Give your own example on an operation. Does your operation have an inverse one?

**Operation**:_____ **Inverse:** _____

## 6 Do the operations using the line:

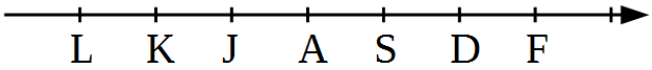


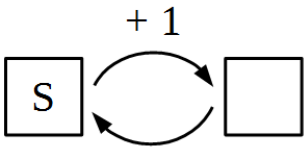


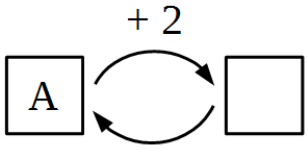


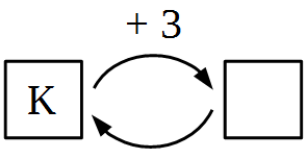


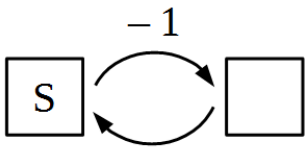


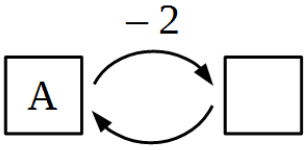


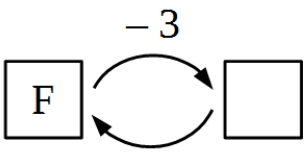

## 7 Present as tens and ones:

69 = ☐ t + ☐ o = 60 + 9 = _____

38 = ☐ t + ☐ u = _____

73 = ☐ t + ☐ o = _____

24 = ☐ t + ☐ u = _____

57 = ☐ t + ☐ o = _____

44 = ☐ t + ☐ u = _____

## 8 Calculate according to the example using column addition method:

| | | | | | | | |
|---|---|---|---|---|---|---|---|
| 1 | | | | | | | |
| 2 | 1 | 2 2 | 2 3 | 2 4 | 2 5 | 2 6 | 2 7 |
| + 9 | | + 9 | + 9 | + 9 | + 9 | + 9 | + 9 |
| 3 | 0 | | | | | | |

## 9 Analyze the operations to solve the word problems:

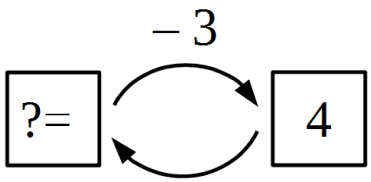

**A.** After Foxy Tail ate 3 apples during lunch, he had 4 of them left. How many apples did he have before lunch?

_____

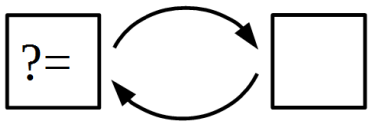

**B.** After little Joe peeled 27 potatoes, he still had 9 more to peel. How many potatoes did he have to peel in all?

_____

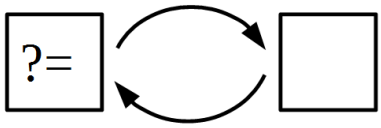

**C.** After receiving a payment of 27 mouse coins, Jake the Mouth had 49 mouse coins in all. How many mice coins did he have prior to the payment?

_____

## 10

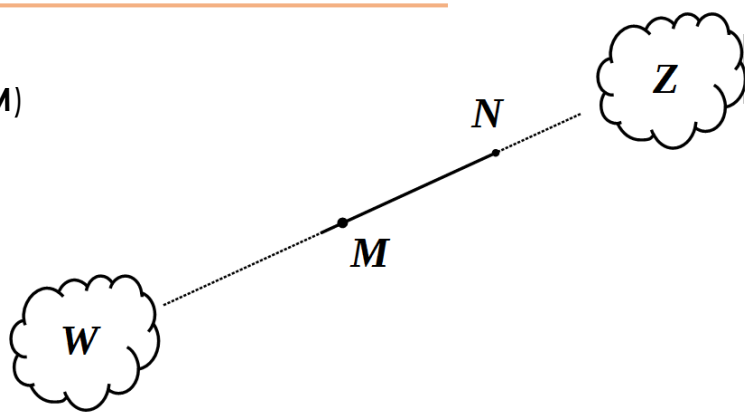

Compare rays [***MN***) and [***NM***)

List the clouds pierced by ray [***MN***):

_____

List the clouds pierced by ray [***NM***):

_____

List the clouds pierced by straight line ***MN***: _____

## 11

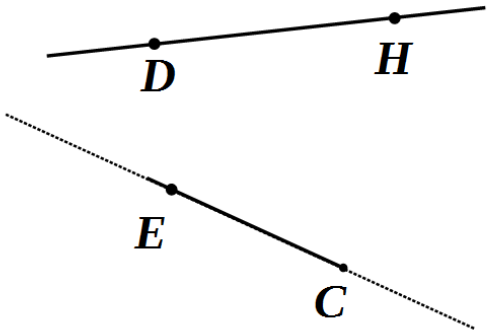

Find the point where ray [***CE***) intersects straight line ***DH***. Label it ***S***.

Does ray [***EC***) intersect straight line ***DH***? ____

Does ray [***CE***) intersect ray [***DH***)? ____

Does ray [***CE***) intersect ray [***HD***)? ____

## 12

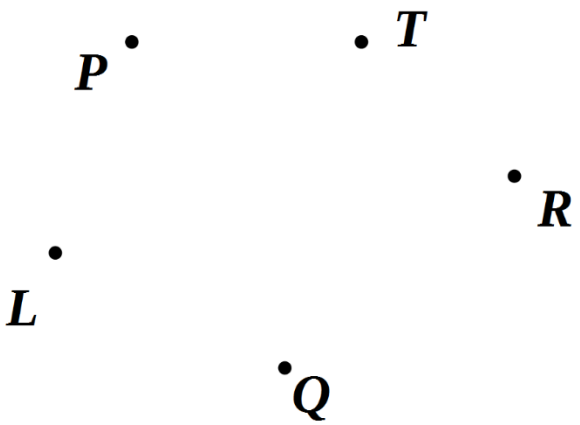

Follow the instructions:

1. Plot the line segment [***PQ***].
2. Plot the straight line (***LR***).
3. Find their intersection point and label it ***W***.
4. Plot the ray [***WT***).

## 13

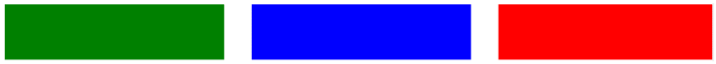

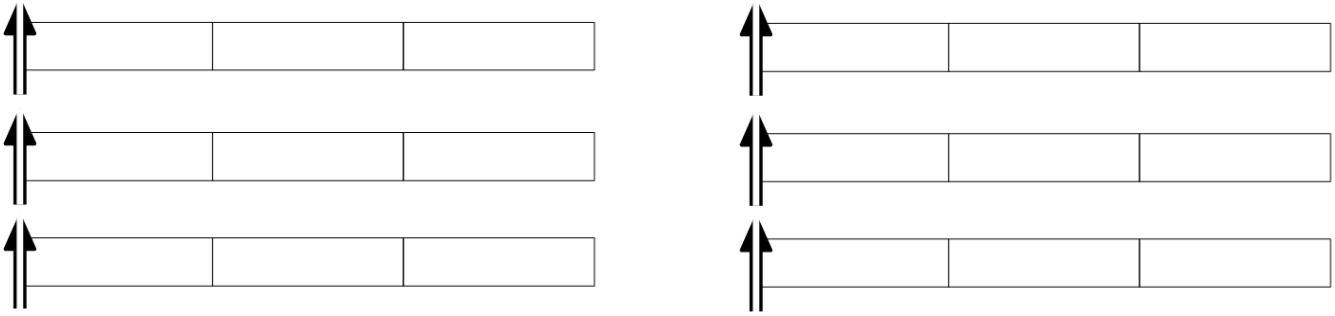

Imagine you have three strips of paper. Color these strips:

If you glue these strips, how many different three color tapes can you make?

Draw them here:

Test yourself using real color paper strips.

Now, how many different flags can you make out of these tricolor strips?

Why are there more tricolor flags than tricolor strips? _____

_____

## 14

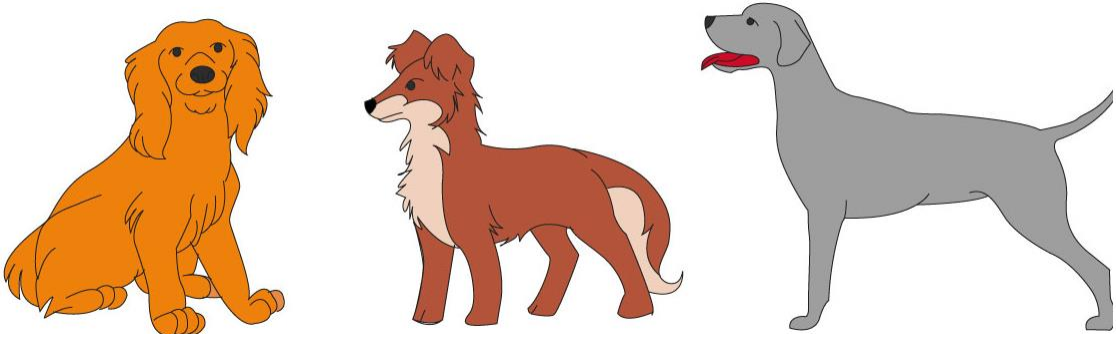

Each of the three boys named Nick, John, and Mike owns one of the three dogs on the picture: a collie (brown) , a hound (gray), and a spaniel (red). Write the name of each owner under the picture of his dog if John does not own the hound, and John and Mike do not own the spaniel.

| | | | | | | | | | | | | | | |
|---|---|---|---|---|---|---|---|---|---|---|---|---|---|---|
| | | | | | | | | | | | | | | |